¿Cuántos hay de cada uno?

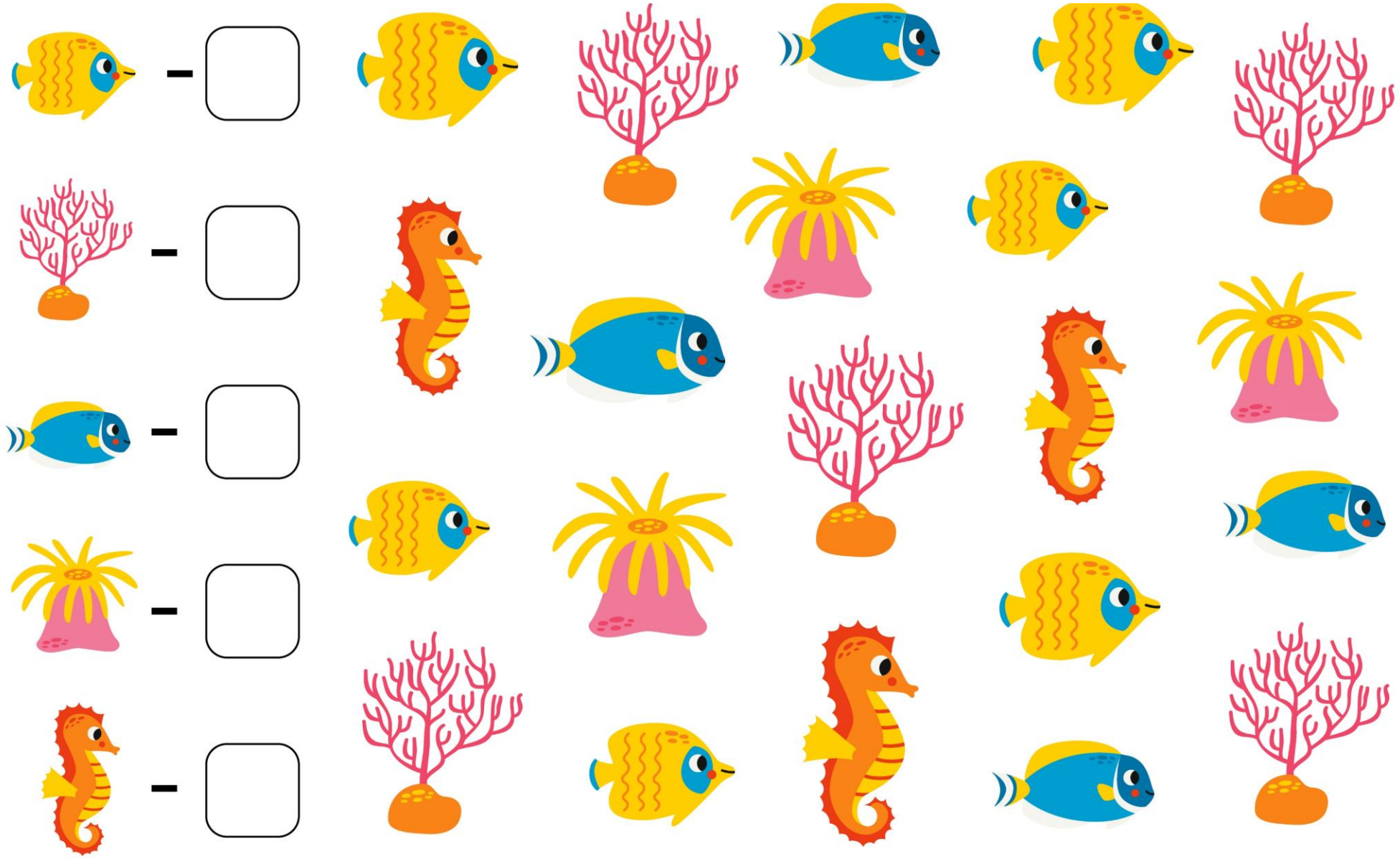

Actividades de Infantil y Primaria

¿Cuántos hay de cada uno?

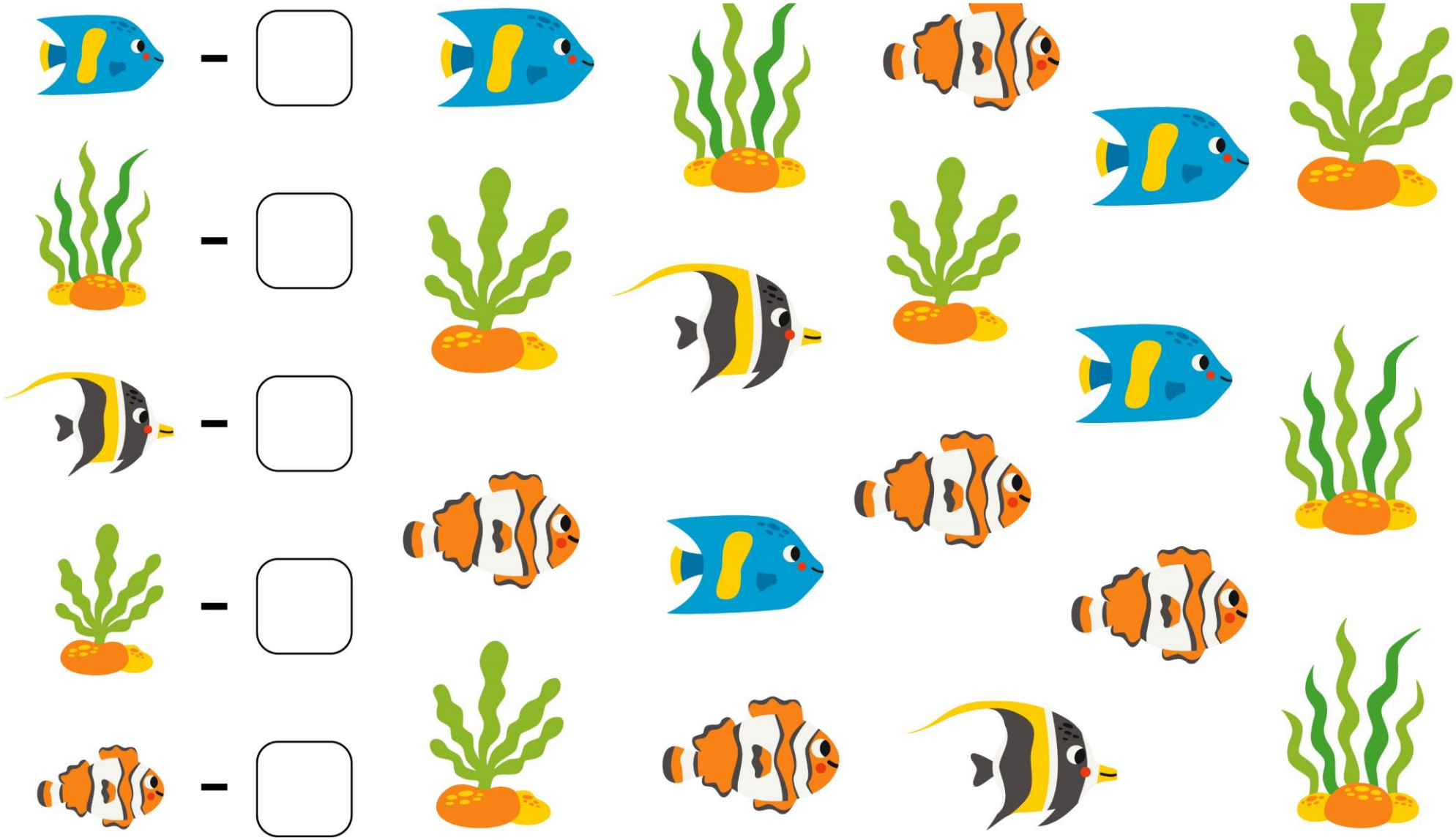

Actividades de Infantil y Primaria

¿Cuántos hay de cada uno?

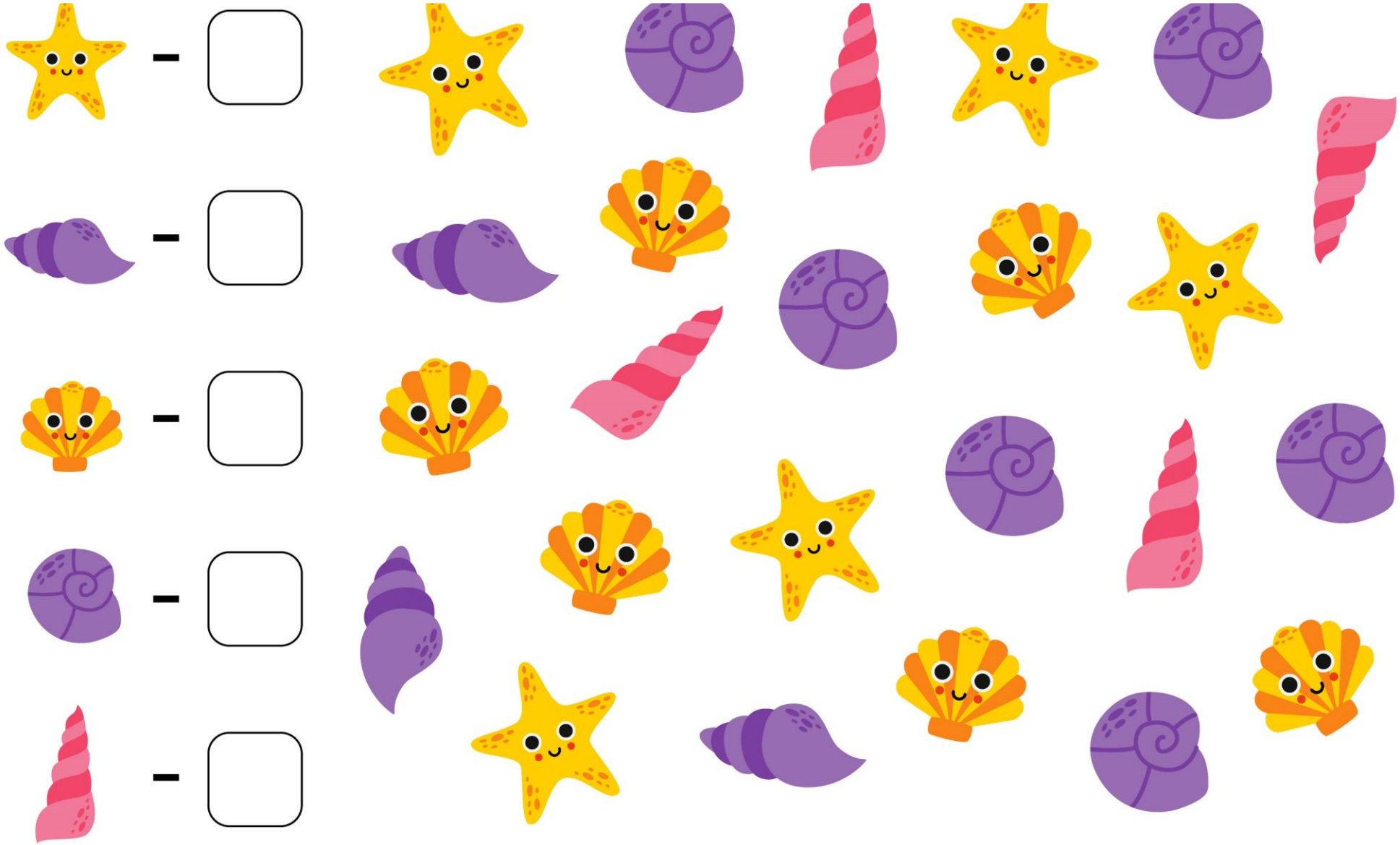

Actividades de Infantil y Primaria

¿Cuántos hay de cada uno?

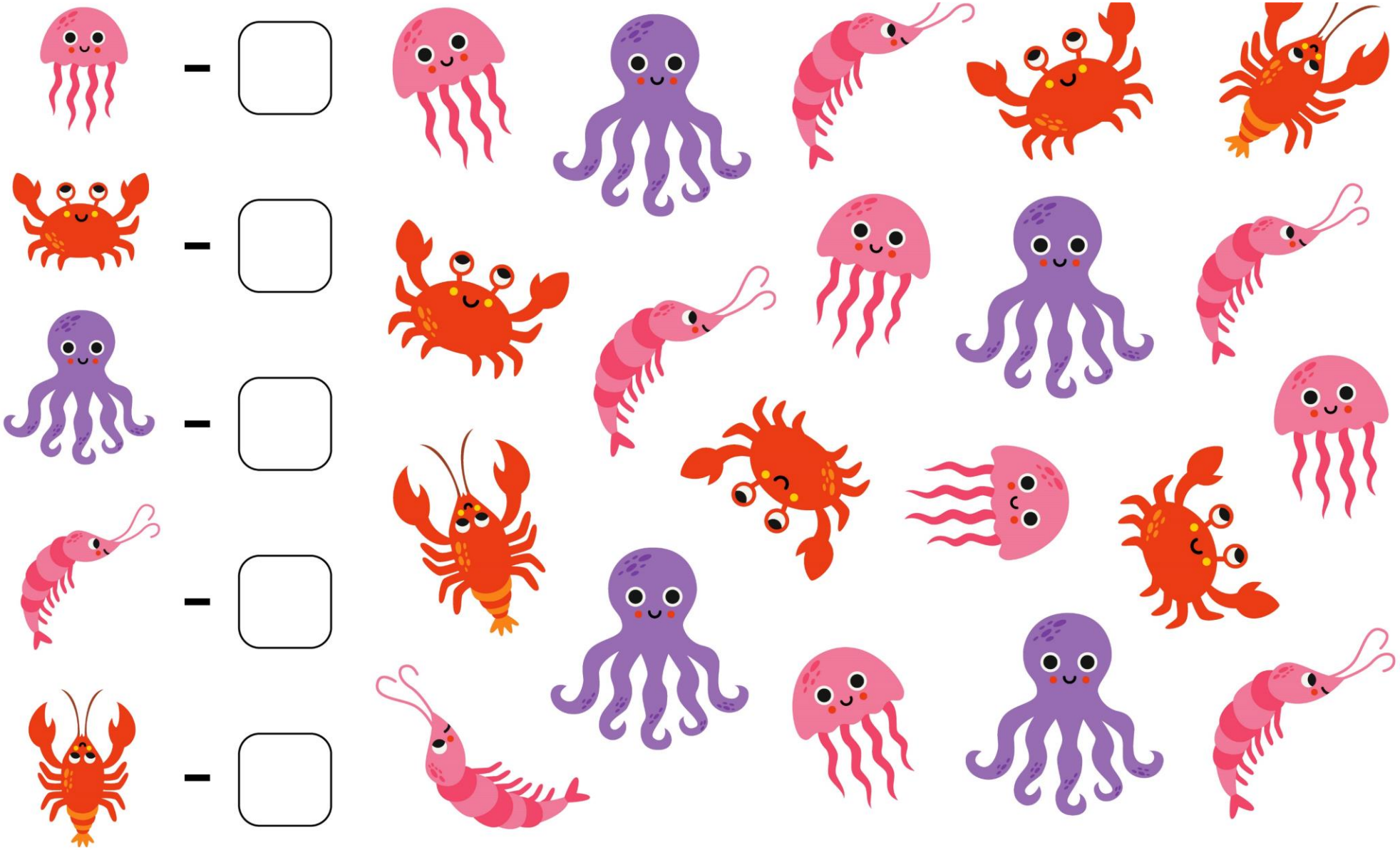

Actividades de Infantil y Primaria

¿Cuántos hay de cada uno?

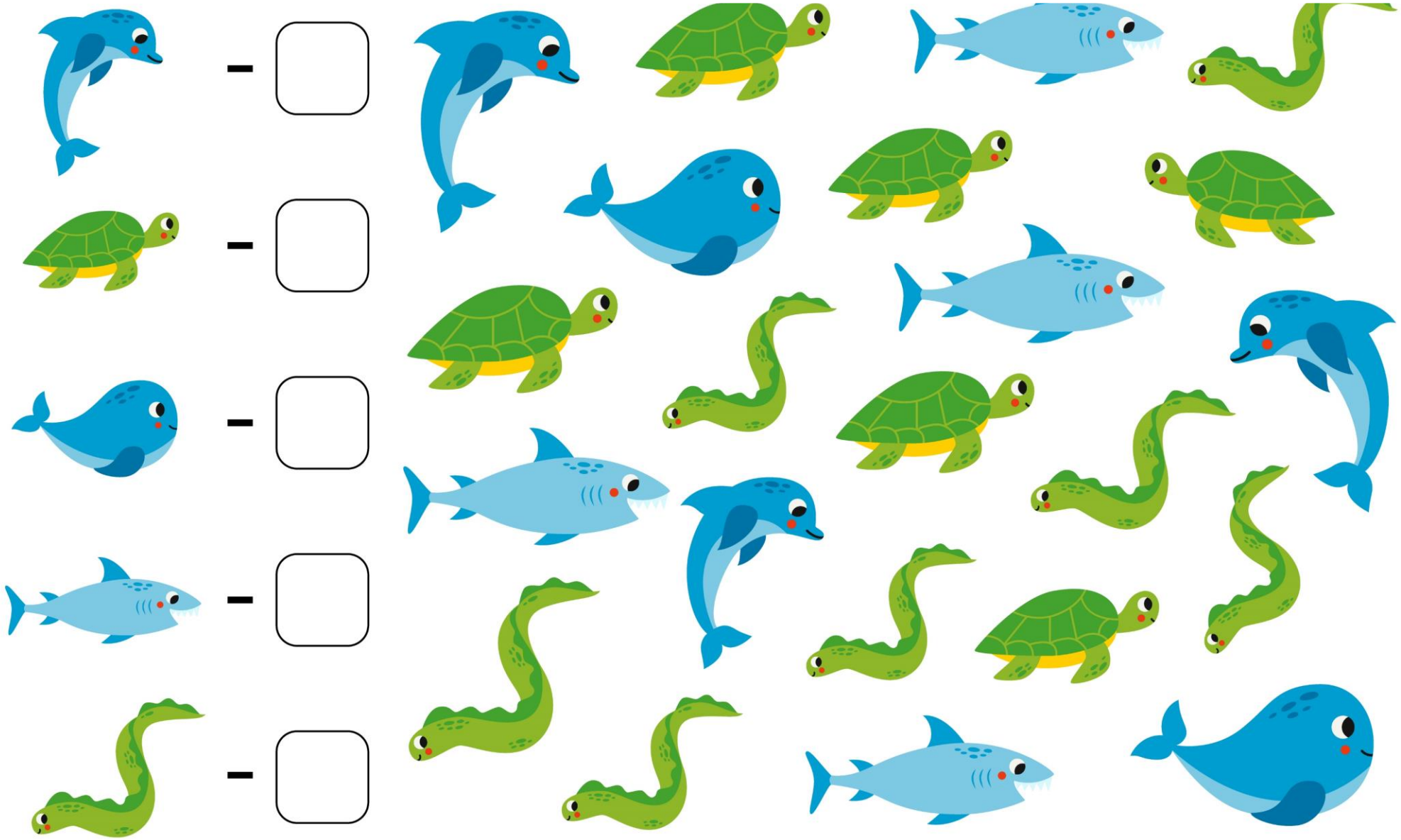

Actividades de Infantil y Primaria