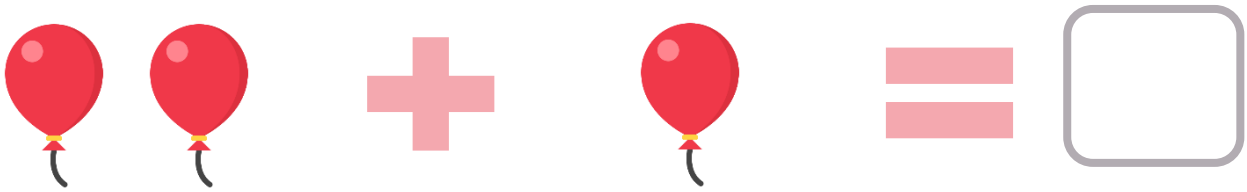

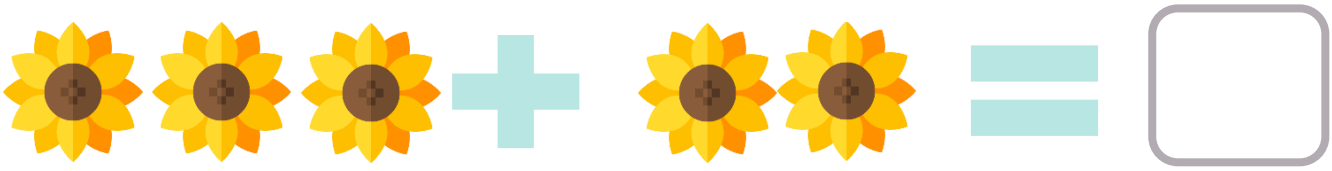

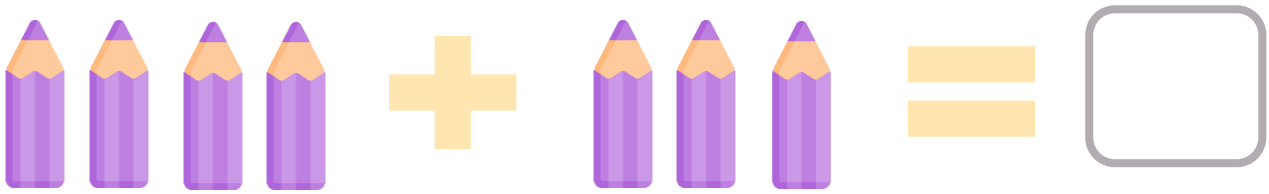

Resuelve las siguientes sumas:

Actividades de Infantil y Primaria

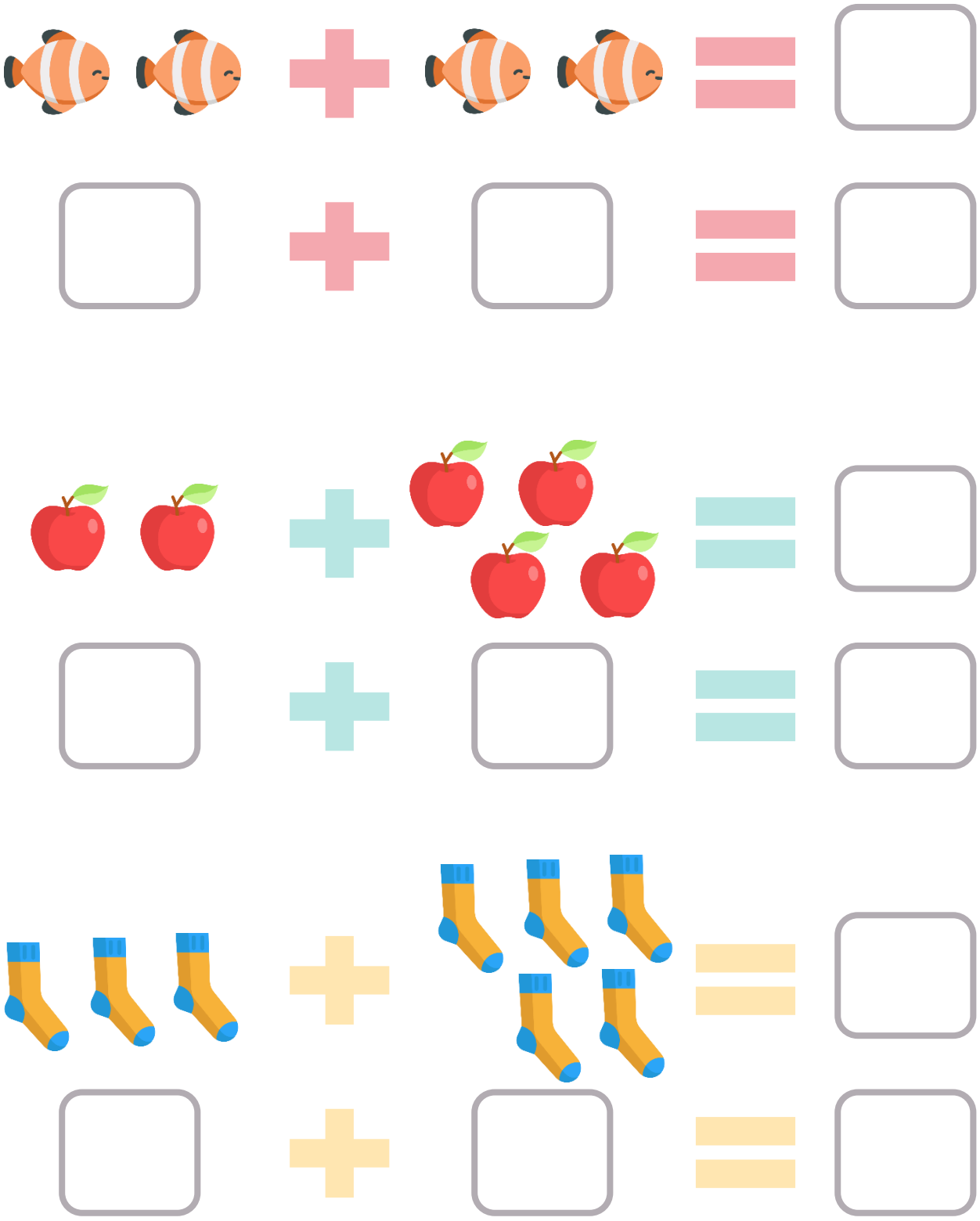

Resuelve las siguientes sumas:

Actividades de Infantil y Primaria

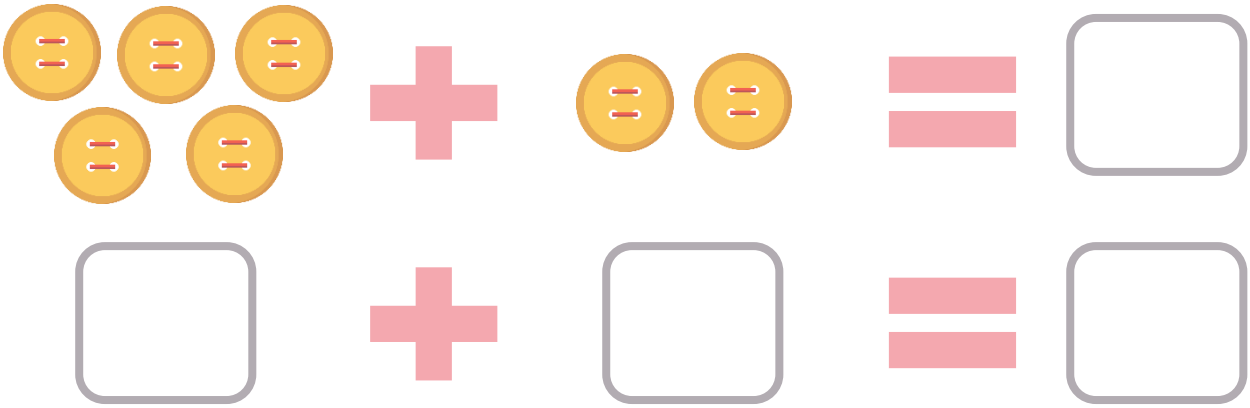

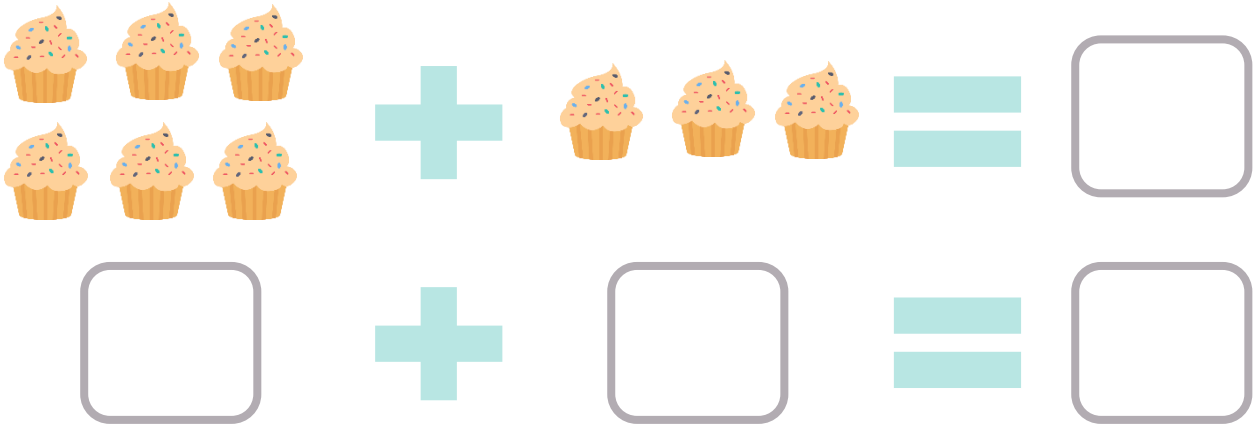

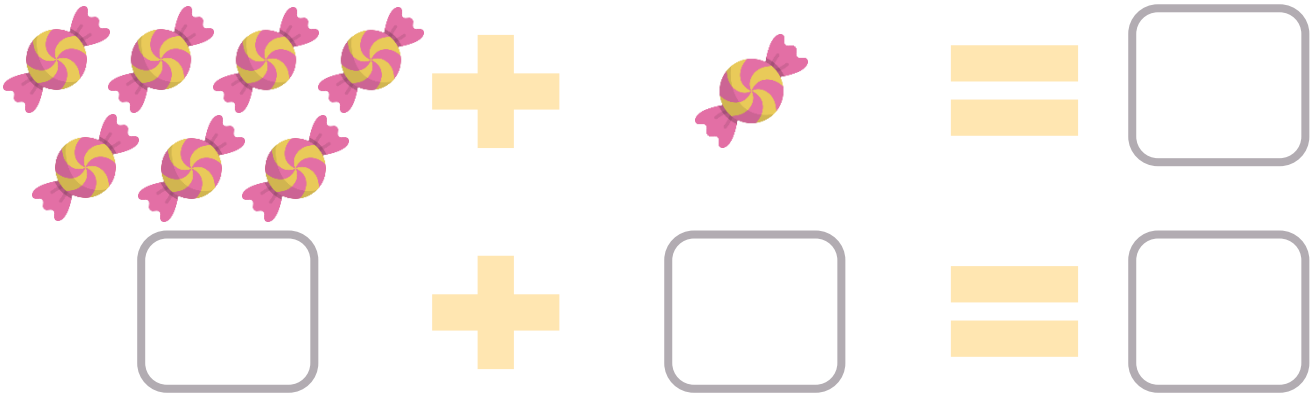

Resuelve las siguientes sumas:

Actividades de Infantil y Primaria

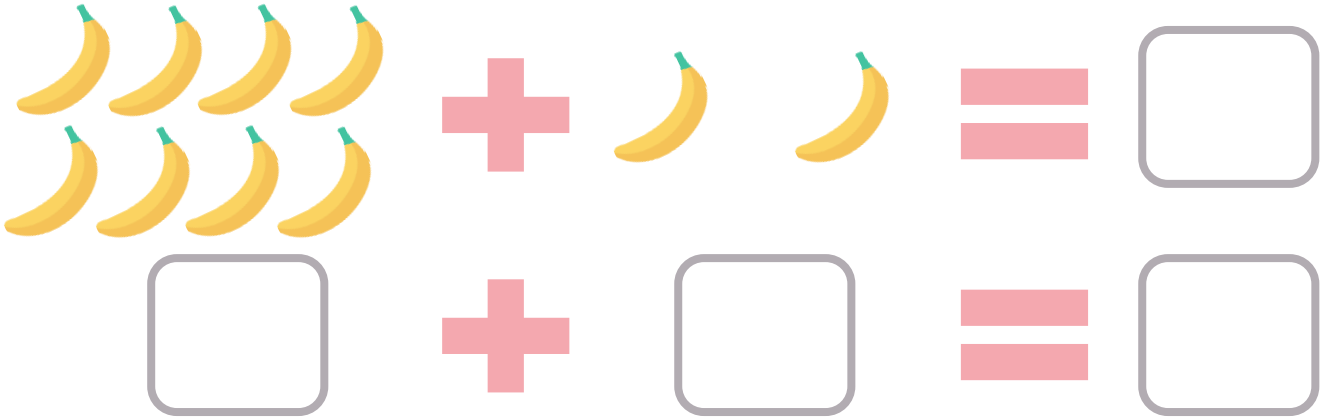

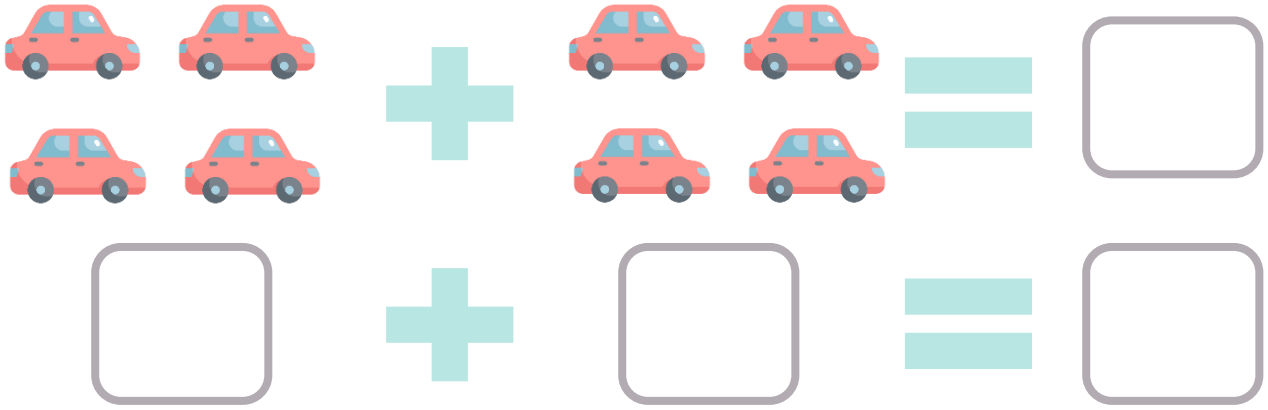

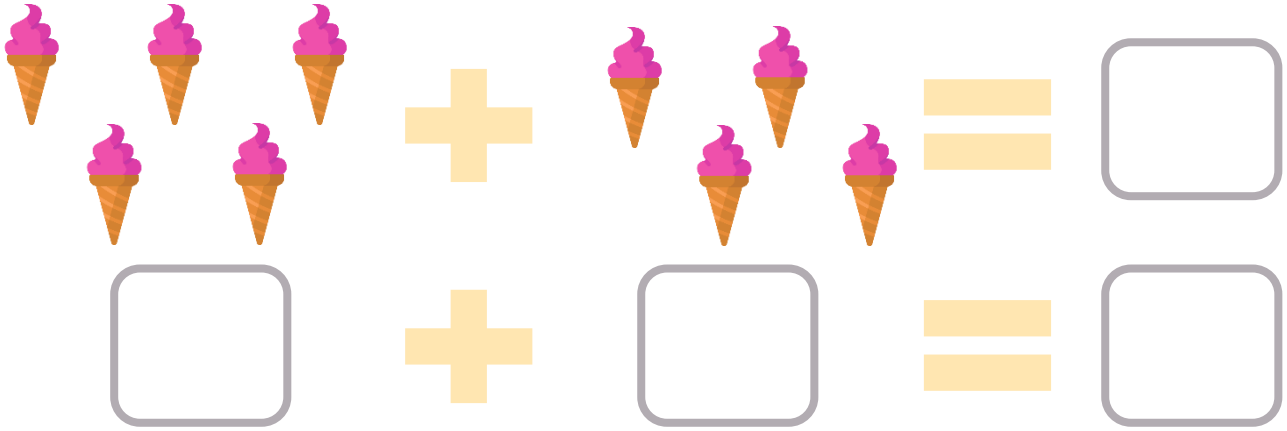

Resuelve las siguientes sumas:

Actividades de Infantil y Primaria