CUADERNO DE ACTIVIDADES

Realiza las siguientes sumas:

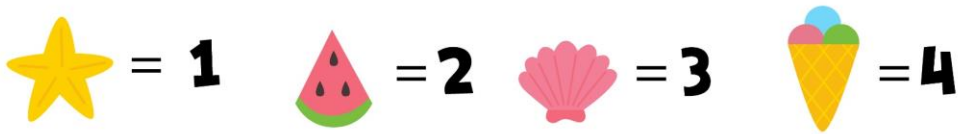

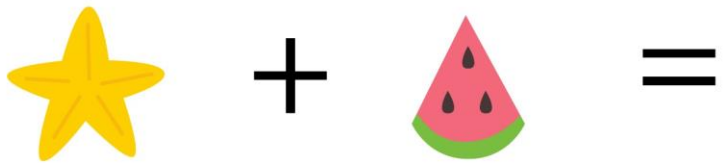

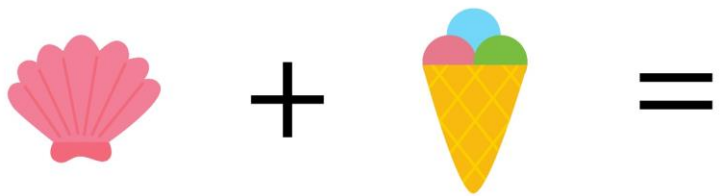

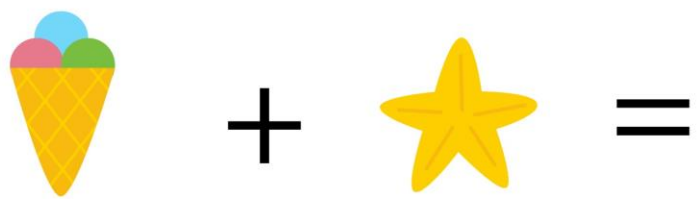

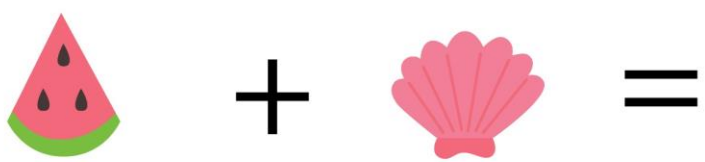

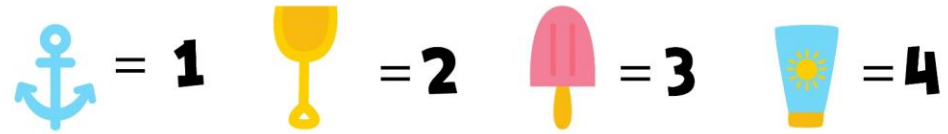

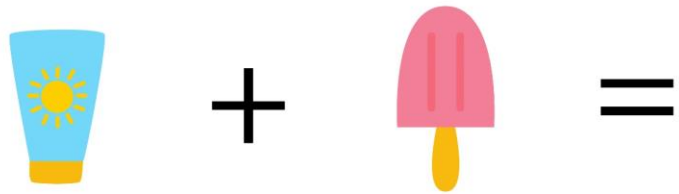

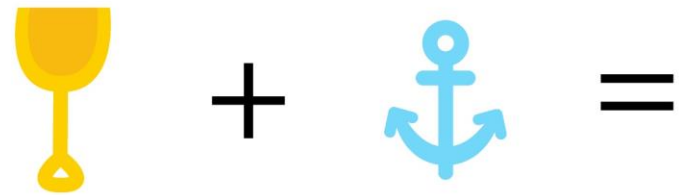

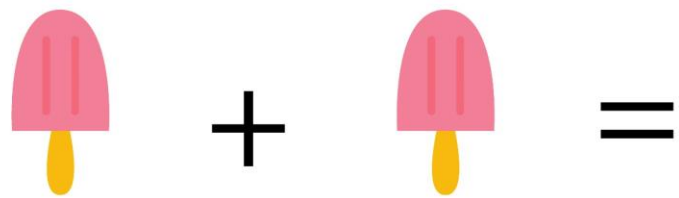

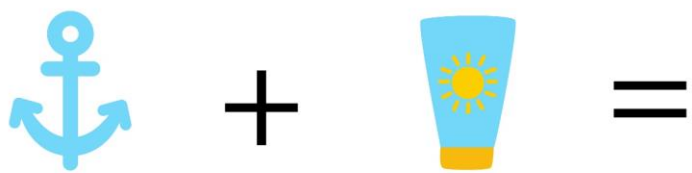

Actividades de Infantil y Primaria

¿Cuál es la silueta del dibujo?

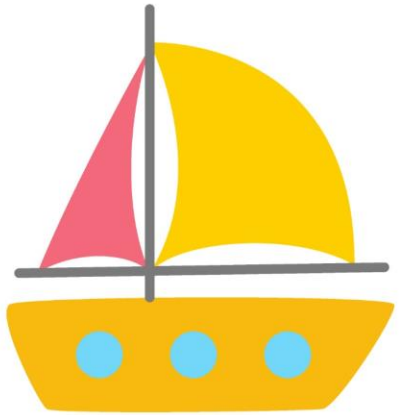

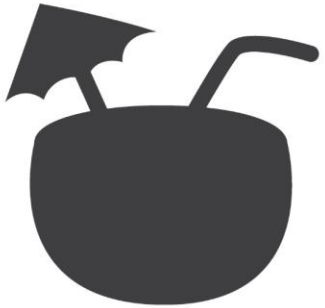

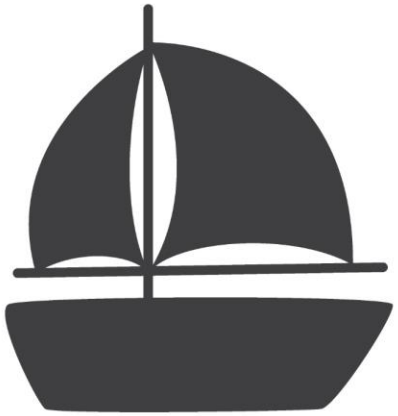

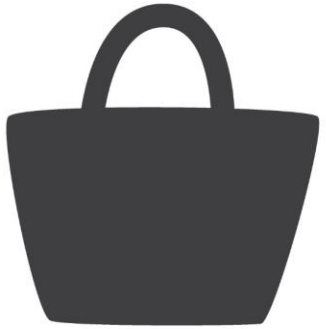

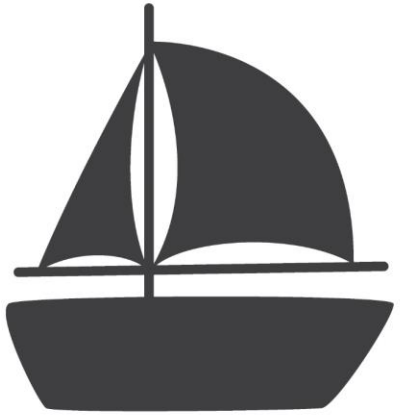

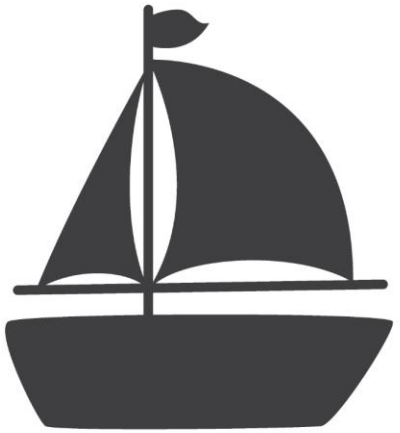

Actividades de Infantil y Primaria

Repasa el trazo:

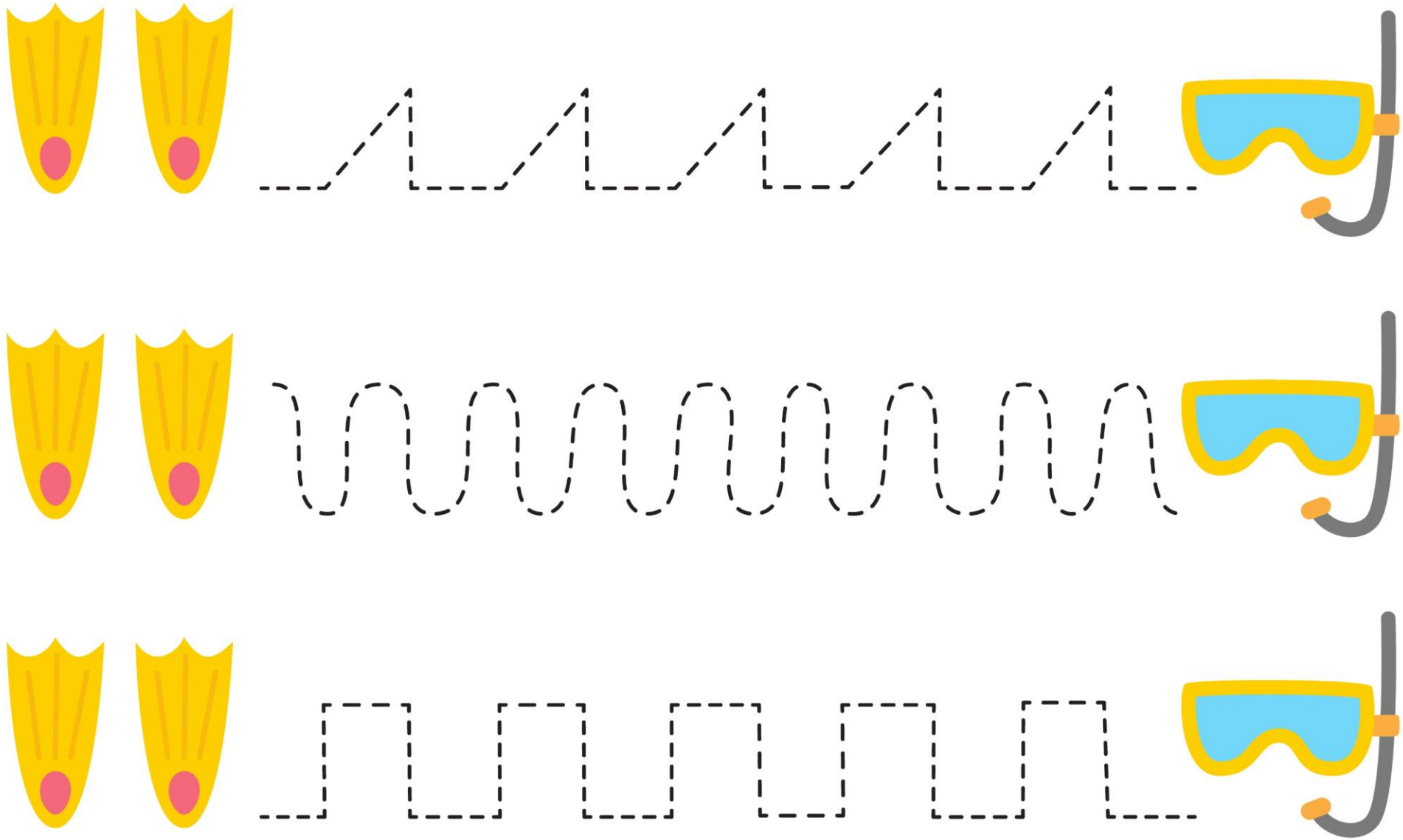

Actividades de Infantil y Primaria

¿Más, menos o igual?

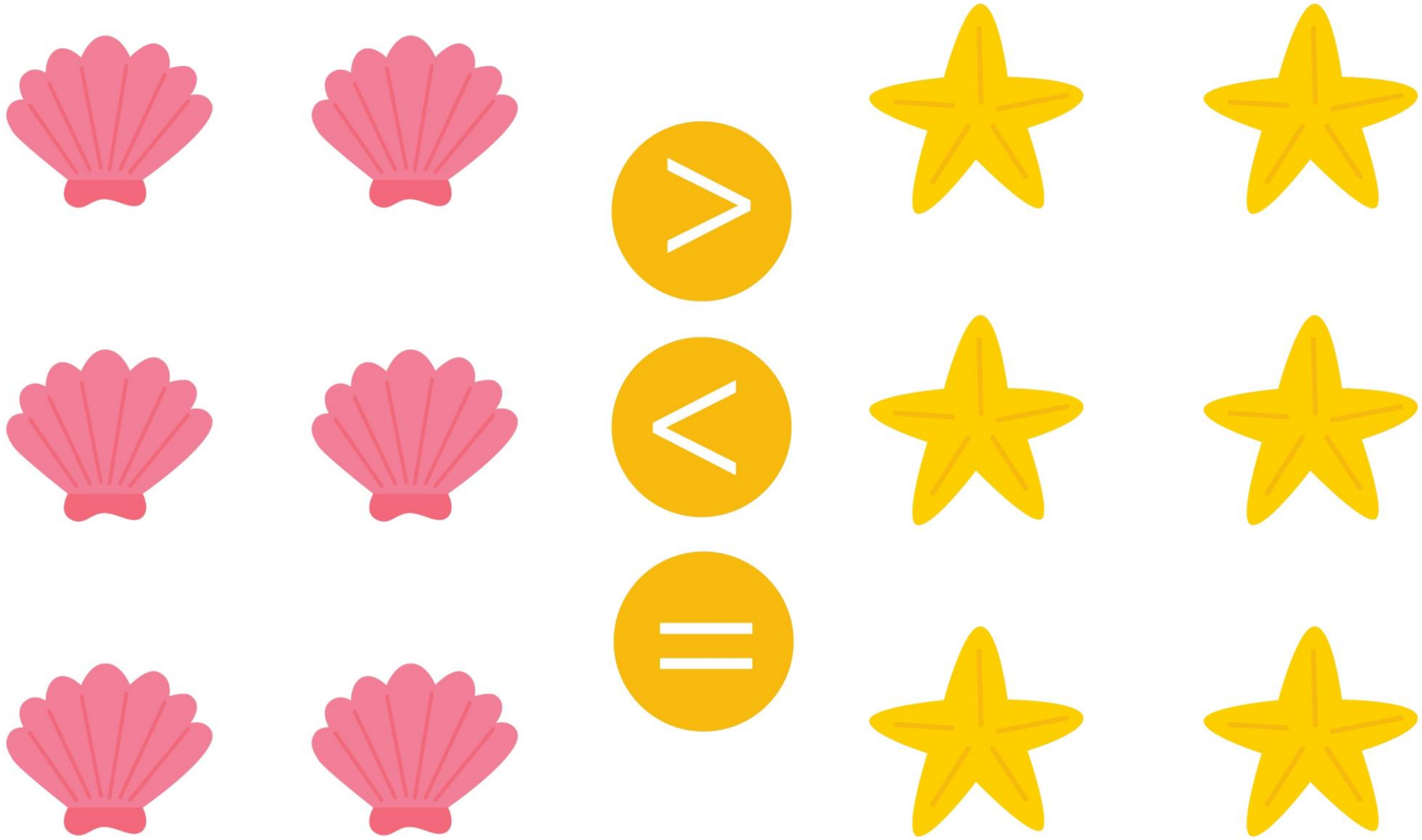

Actividades de Infantil y Primaria

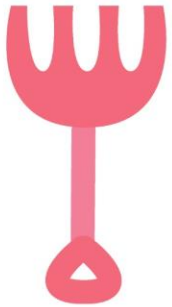

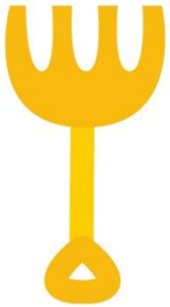

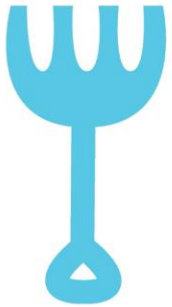

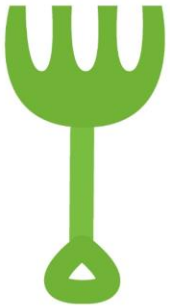

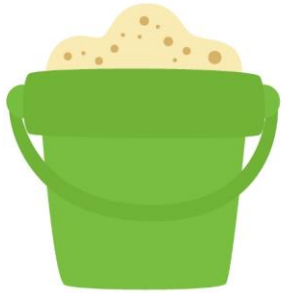

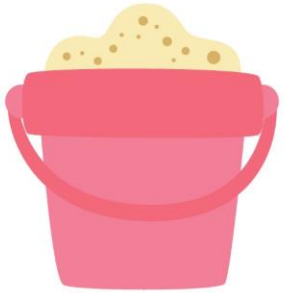

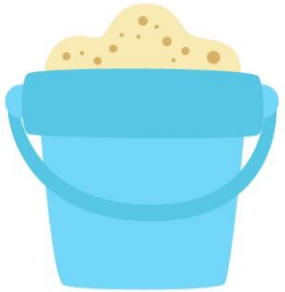

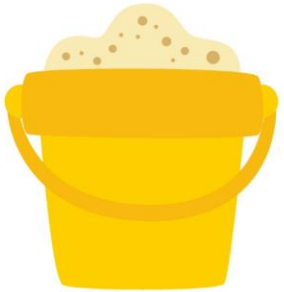

Empareja los dibujos del mismo color:

Actividades de Infantil y Primaria

Completa según el código:

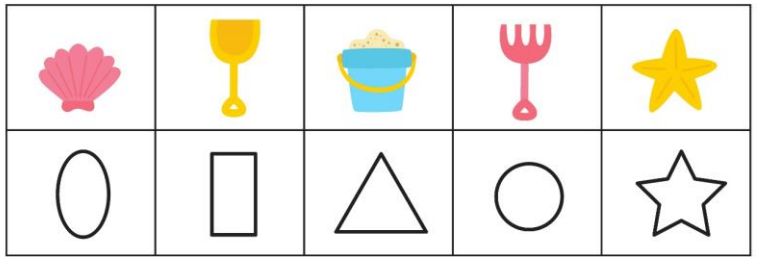

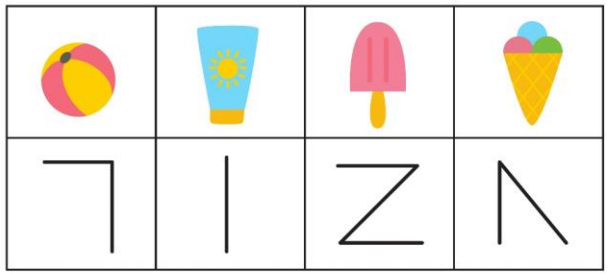

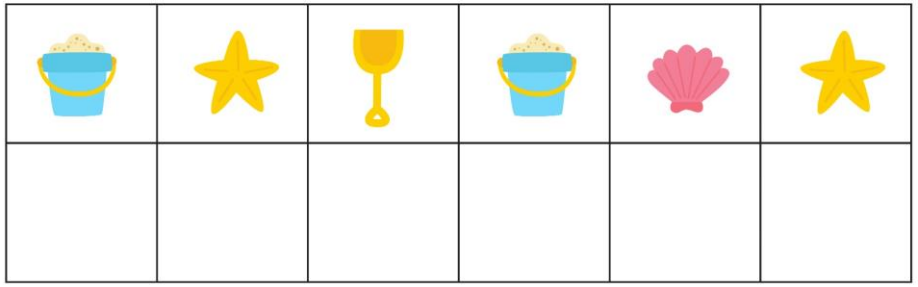

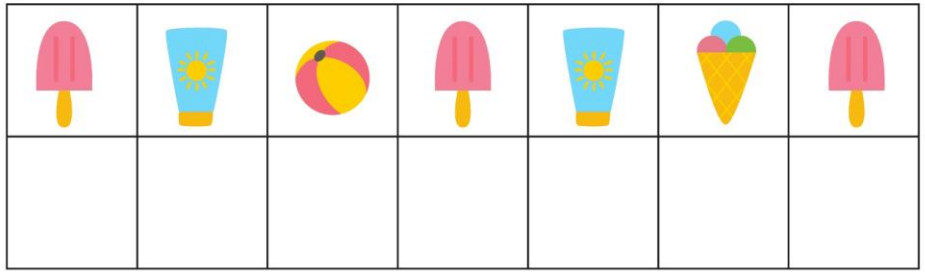

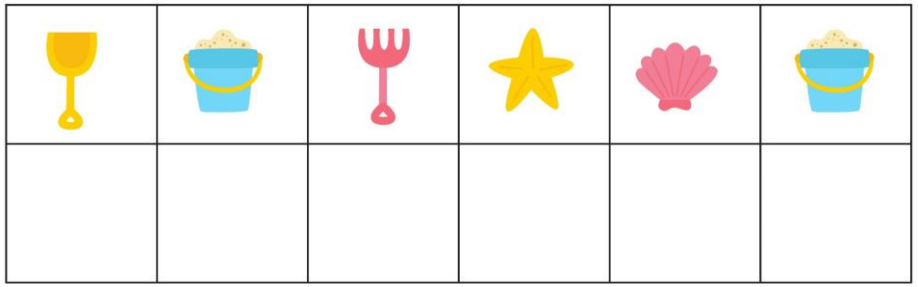

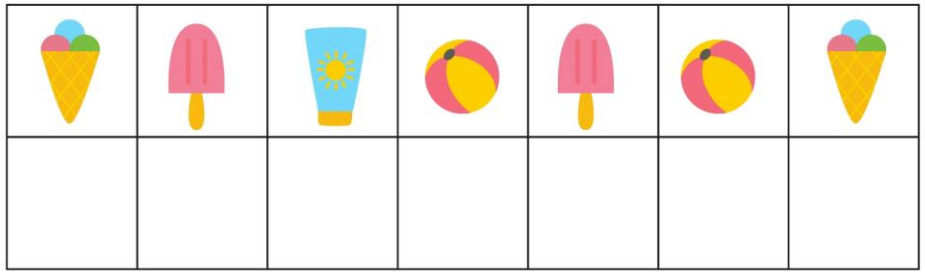

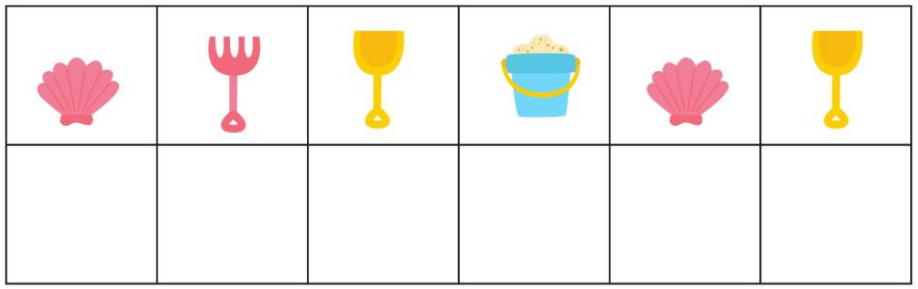

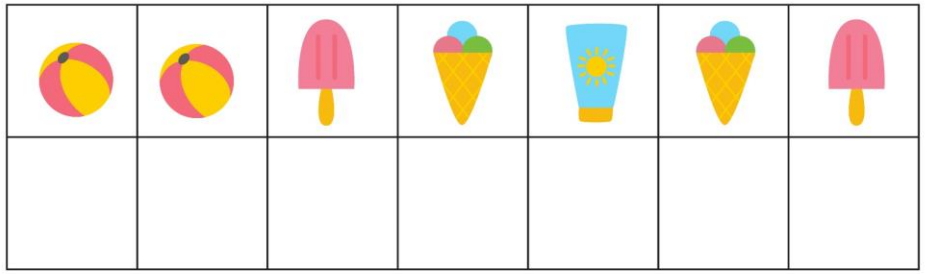

Actividades de Infantil y Primaria

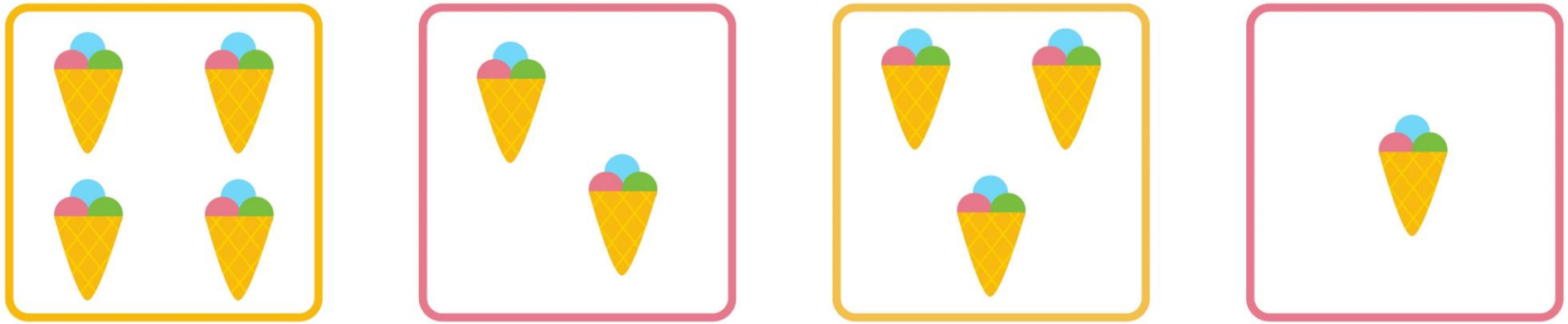

Empareja cada número con el recuadro correspondiente:

1 3 4 2

Actividades de Infantil y Primaria

Repasa el trazo:

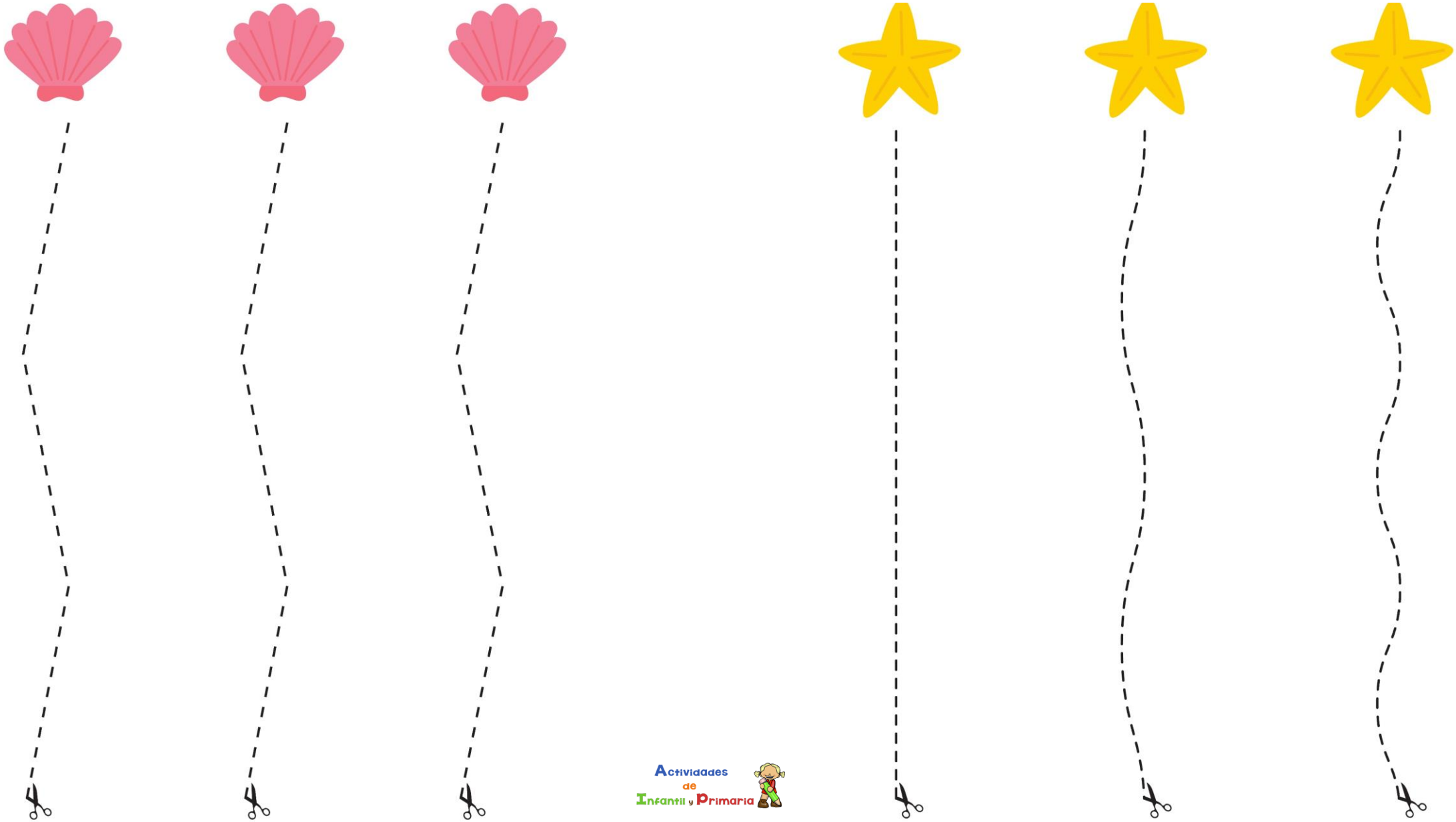

Actividades de Infantil y Primaria

¿Cuántos hay?

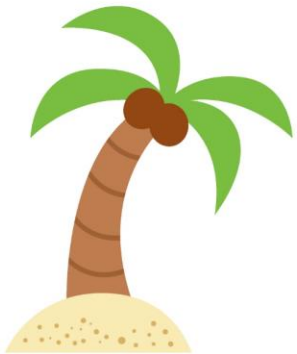

4
1
2
3

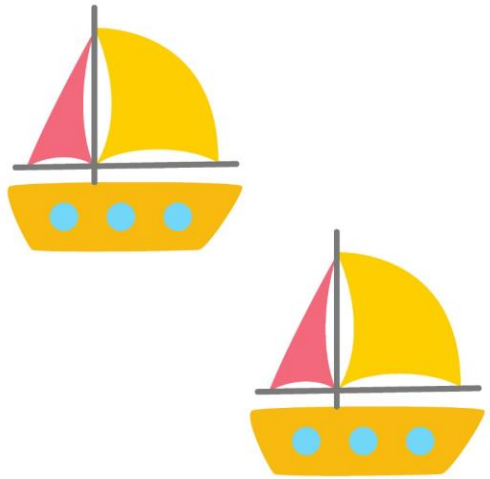

3
2
4
5

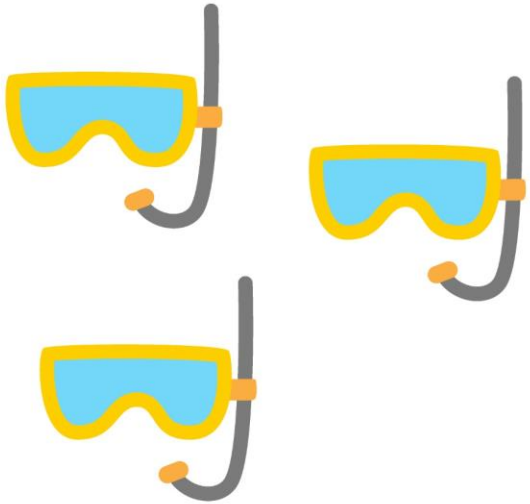

4
6
3
2

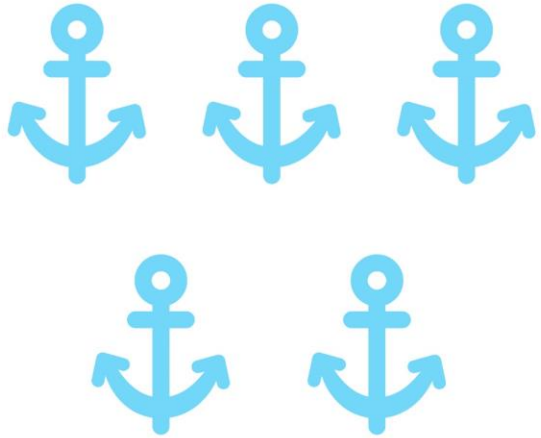

8
7
5
6

Actividades de Infantil y Primaria

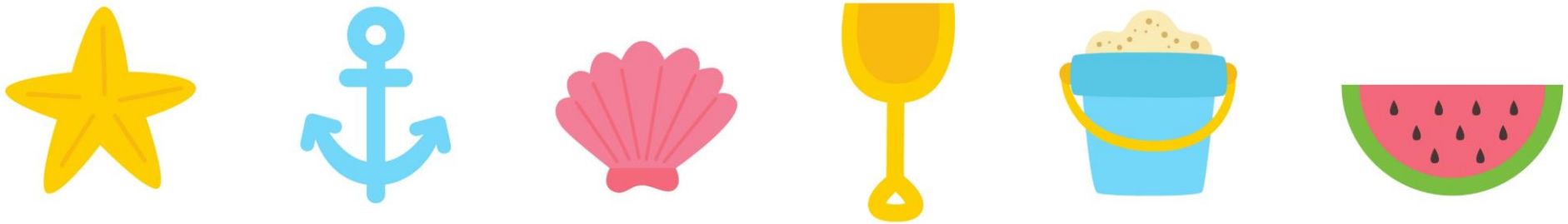

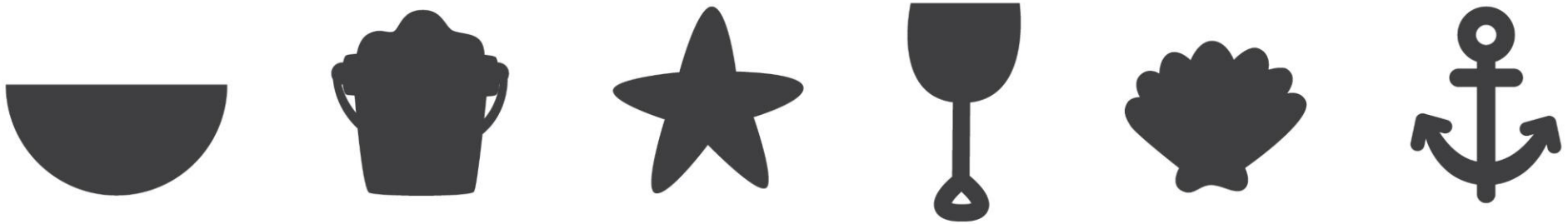

Empareja cada dibujo con su silueta:

Actividades de Infantil y Primaria

¿Cuántos hay de cada uno?

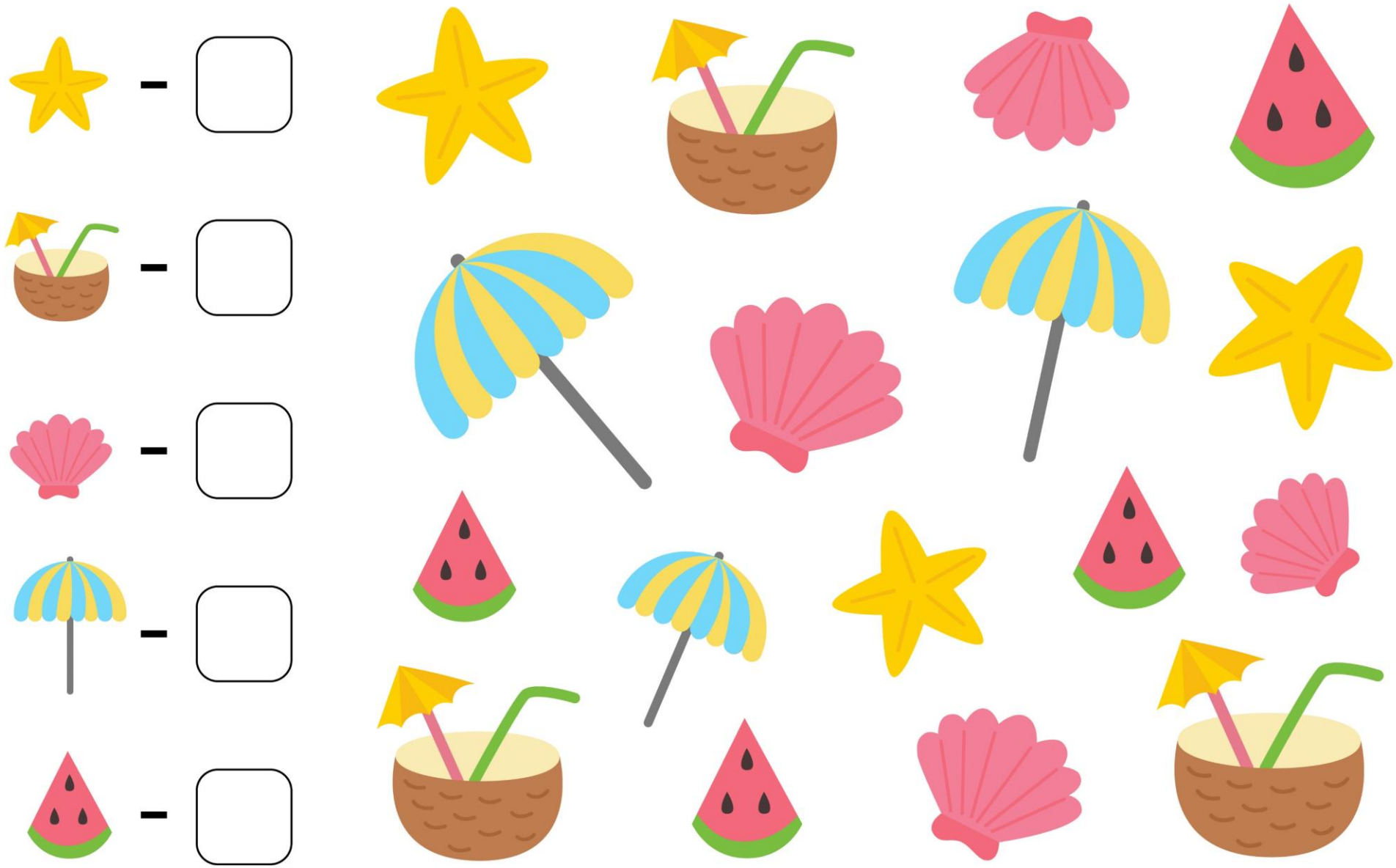

Actividades de Infantil y Primaria

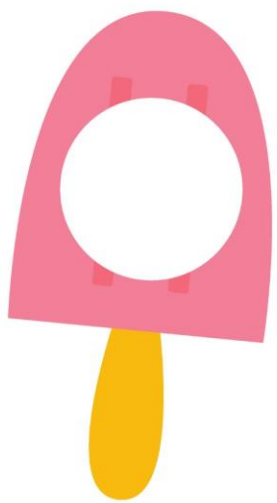

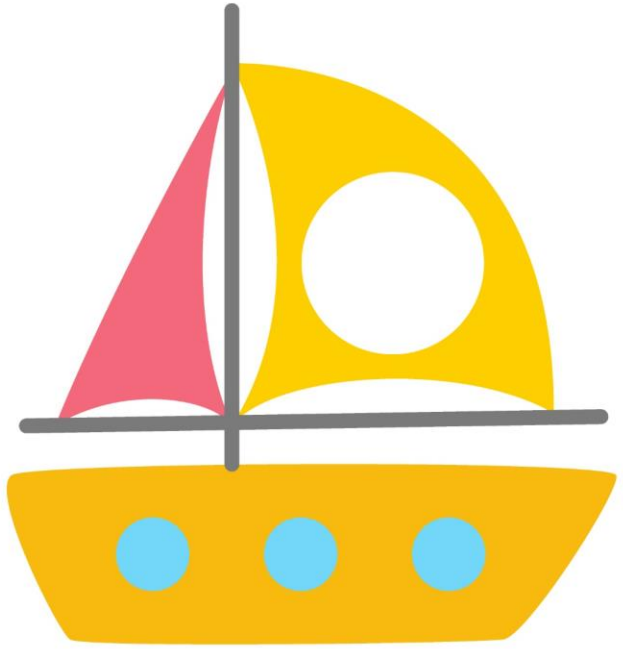

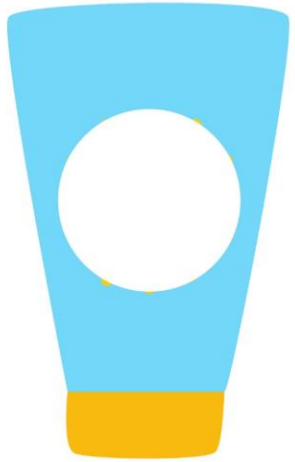

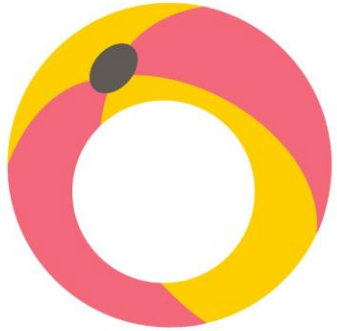

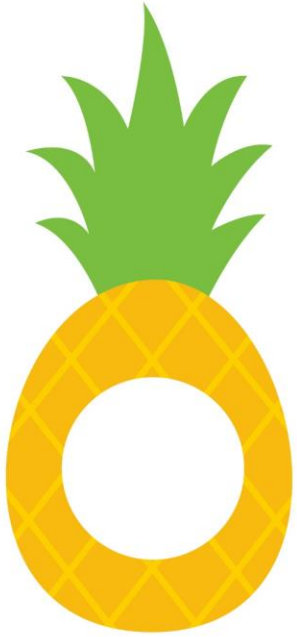

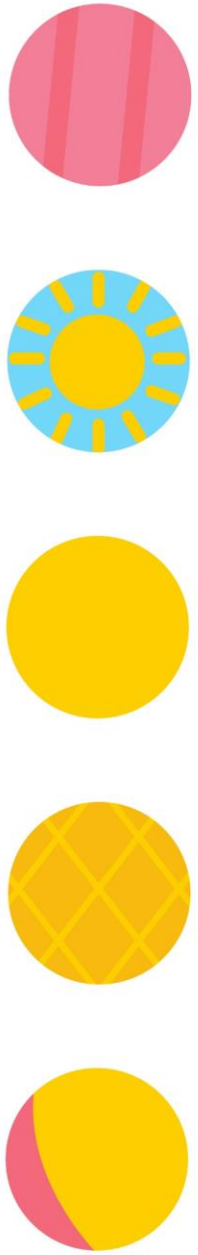

Actividades de Infantil y Primaria

¿Cuál es la silueta del dibujo?

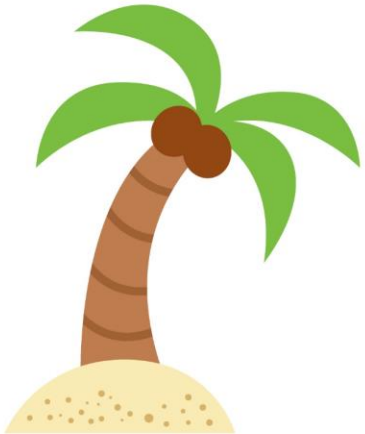

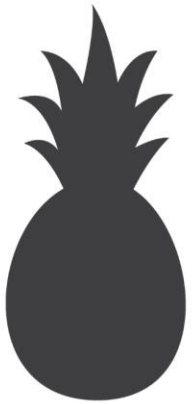

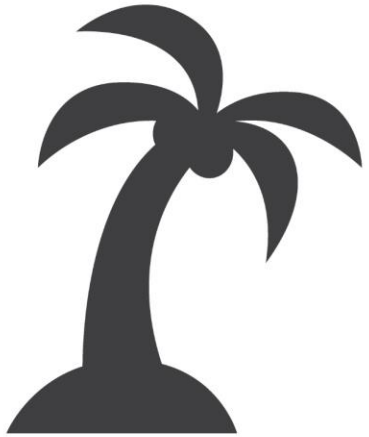

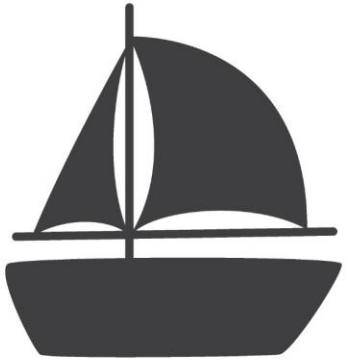

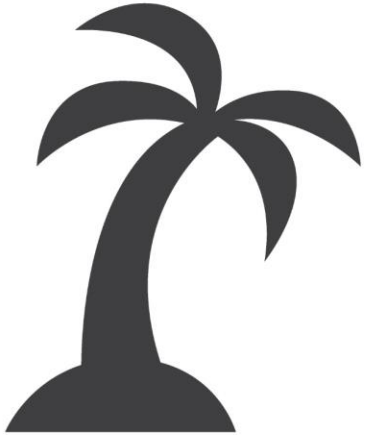

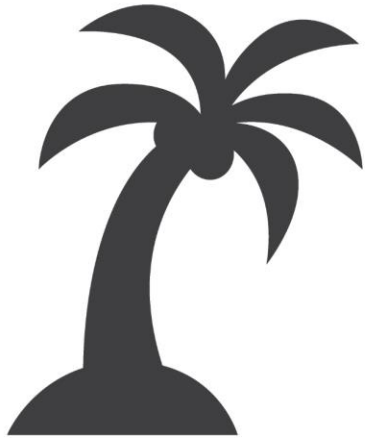

Actividades de Infantil y Primaria

¿Cuántos hay?

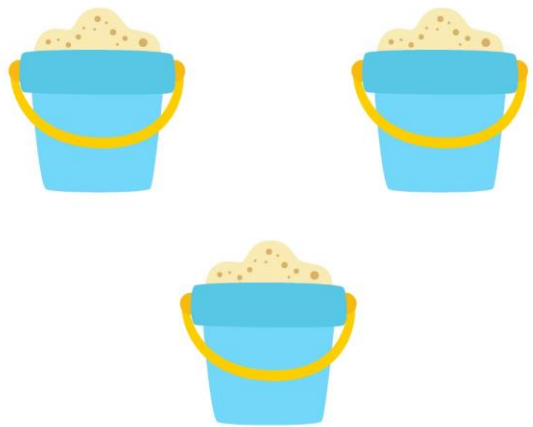

4
3
5
2

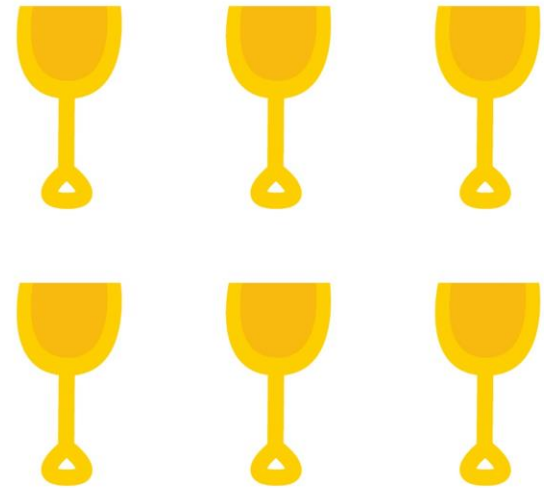

7
9
6
8

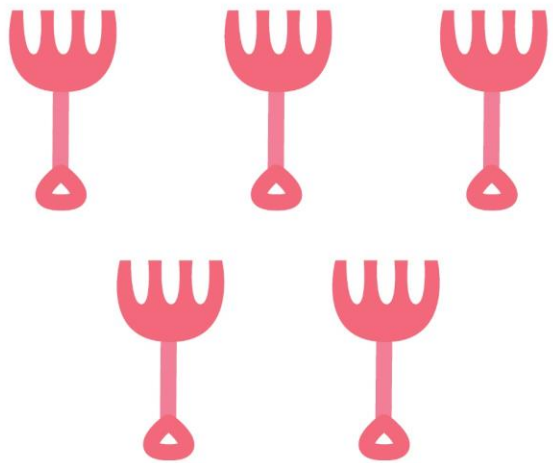

8
7
6
5

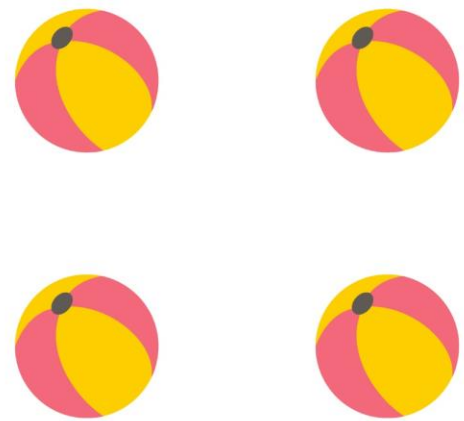

7
4
5
3

Actividades de Infantil y Primaria

¿Más, menos o igual?

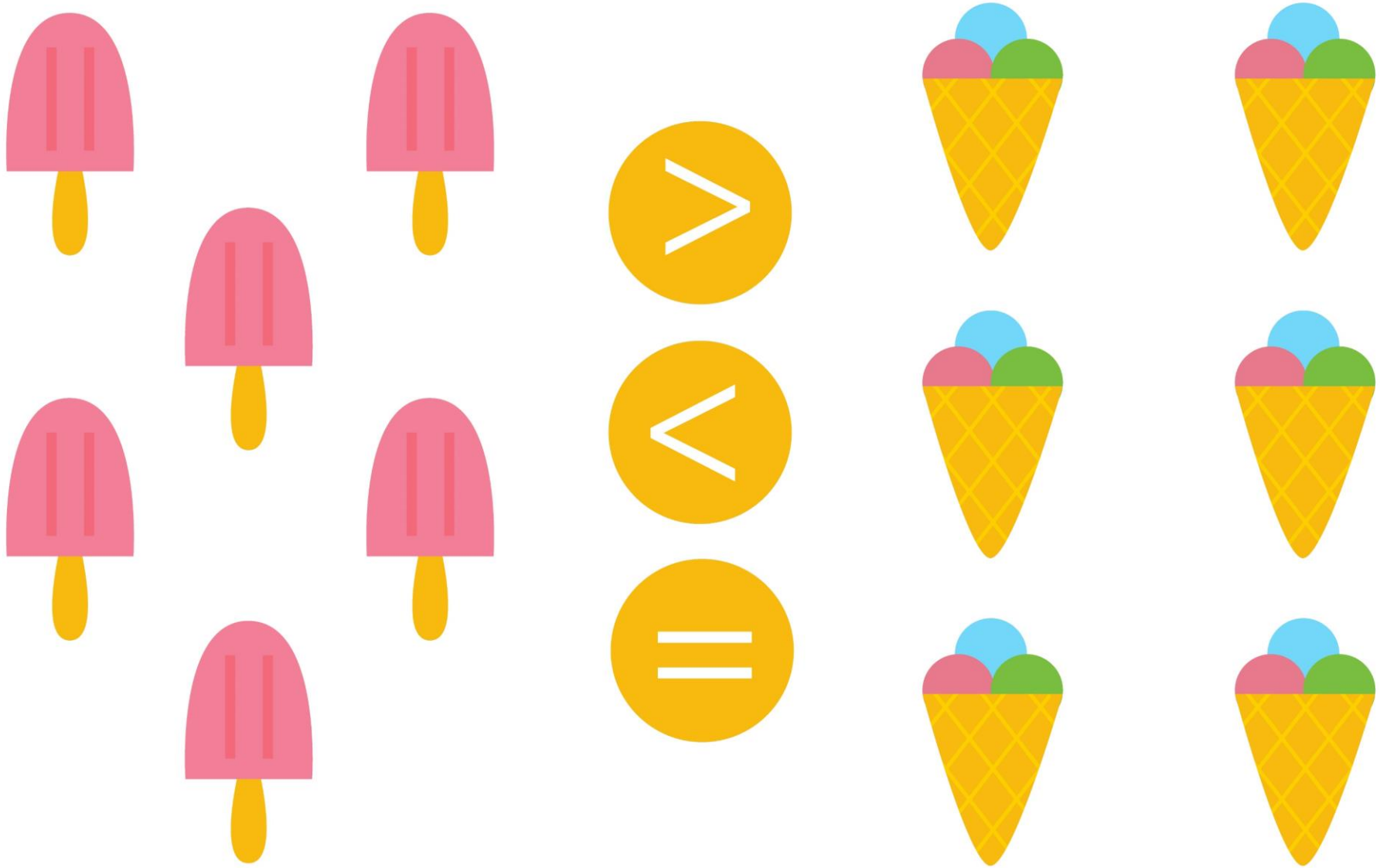

Actividades de Infantil y Primaria

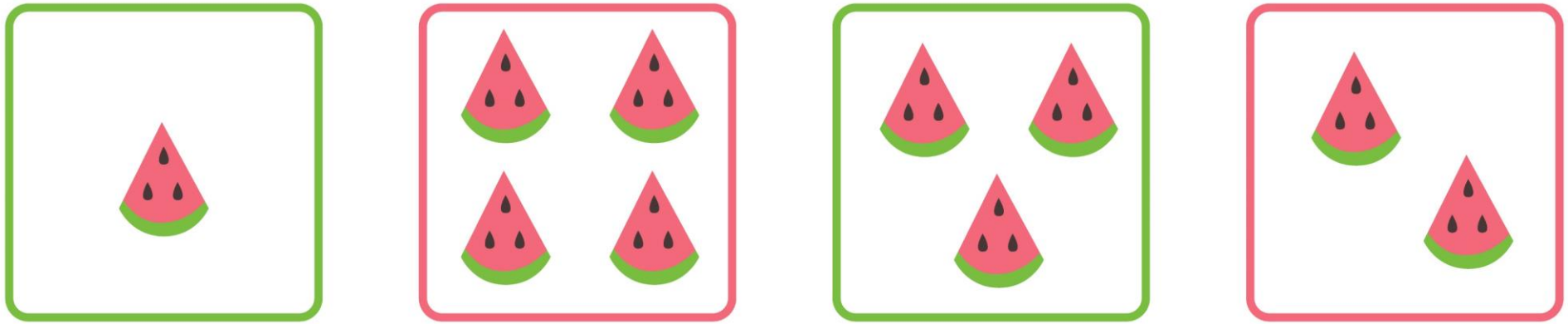

Empareja cada número con el recuadro correspondiente:

4 2 1 3

Actividades de Infantil y Primaria

Empareja los dibujos del mismo color:

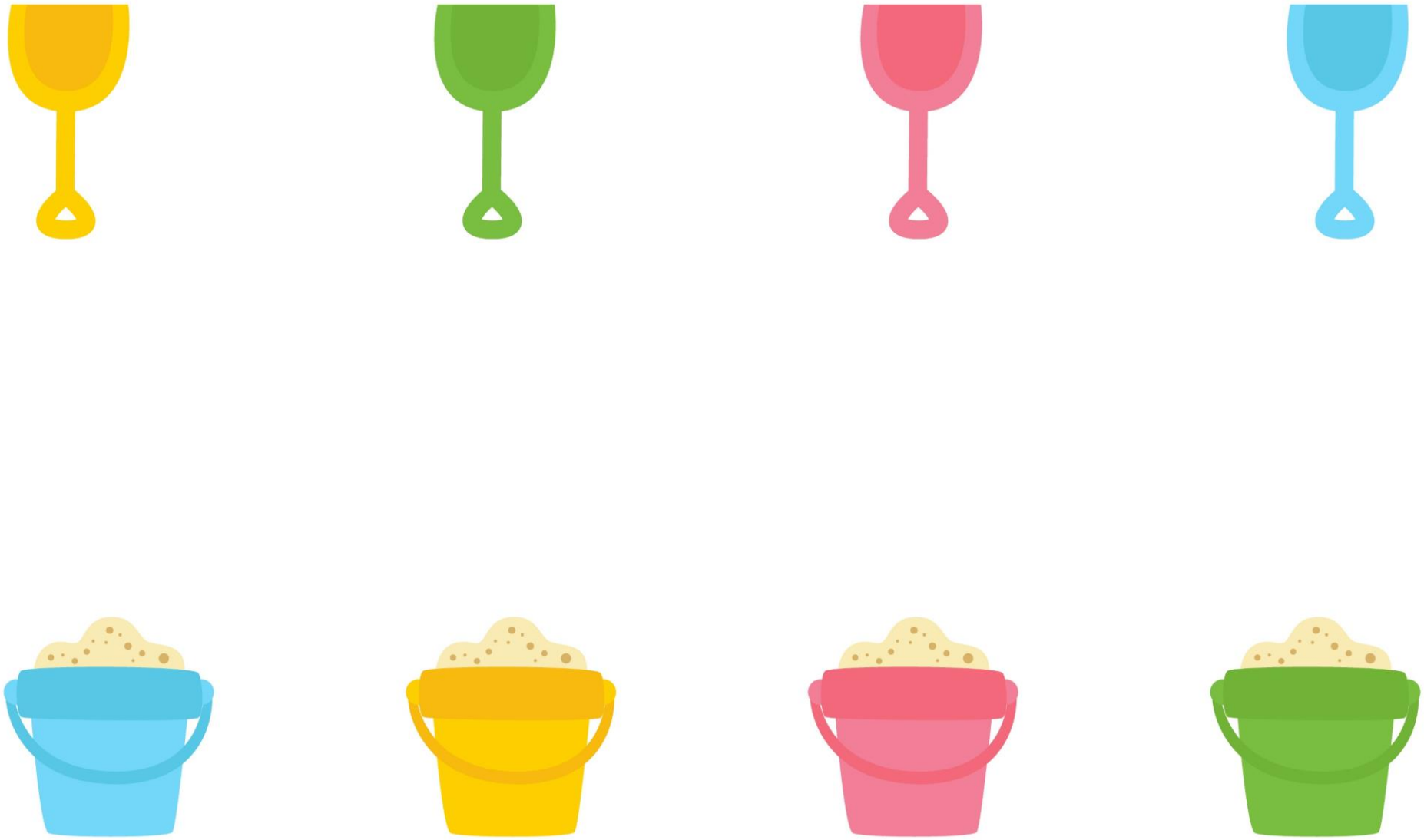

Actividades de Infantil y Primaria

¿Cuál es el siguiente?

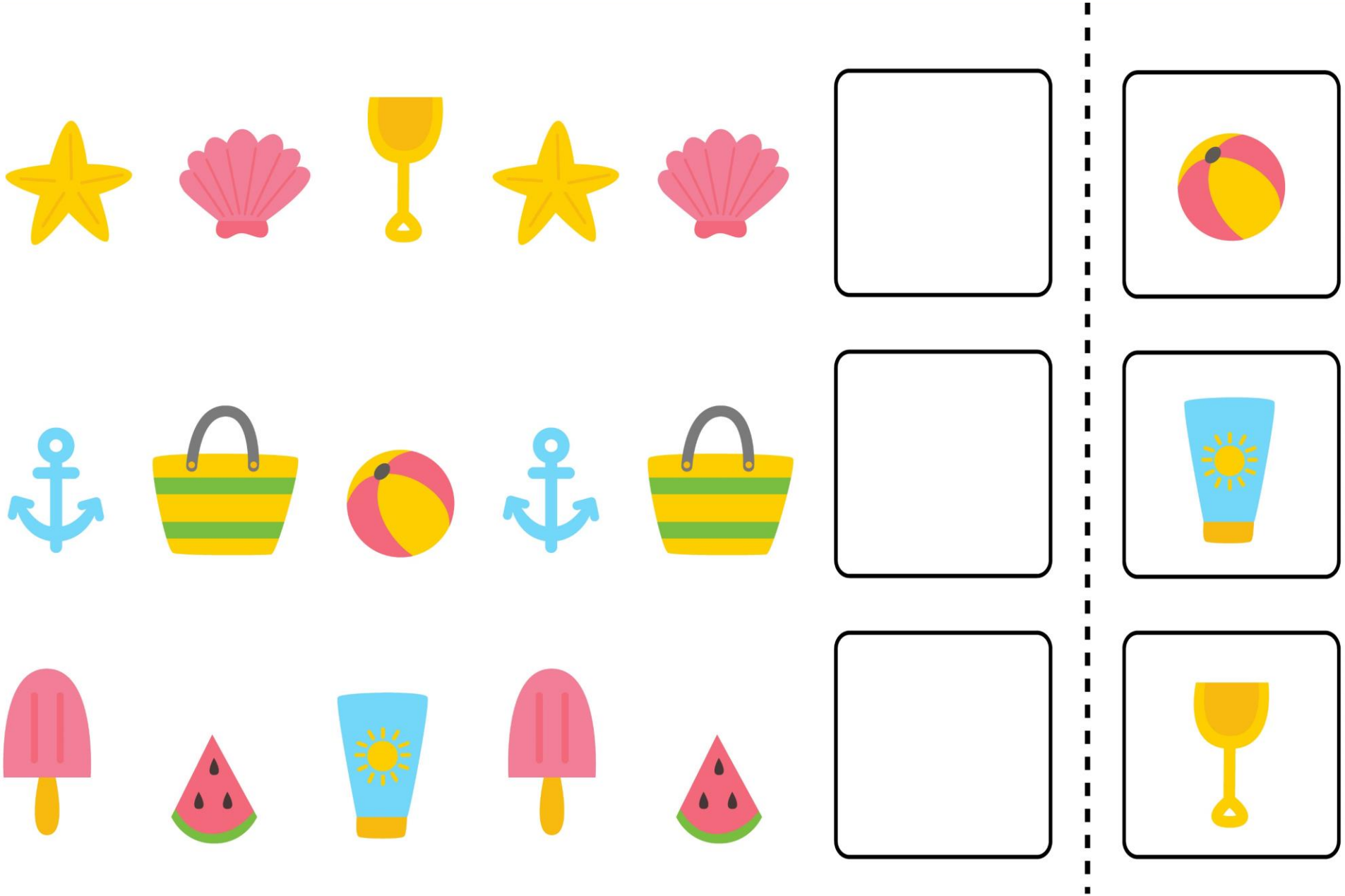

Actividades de Infantil y Primaria

Empareja cada dibujo con su silueta:

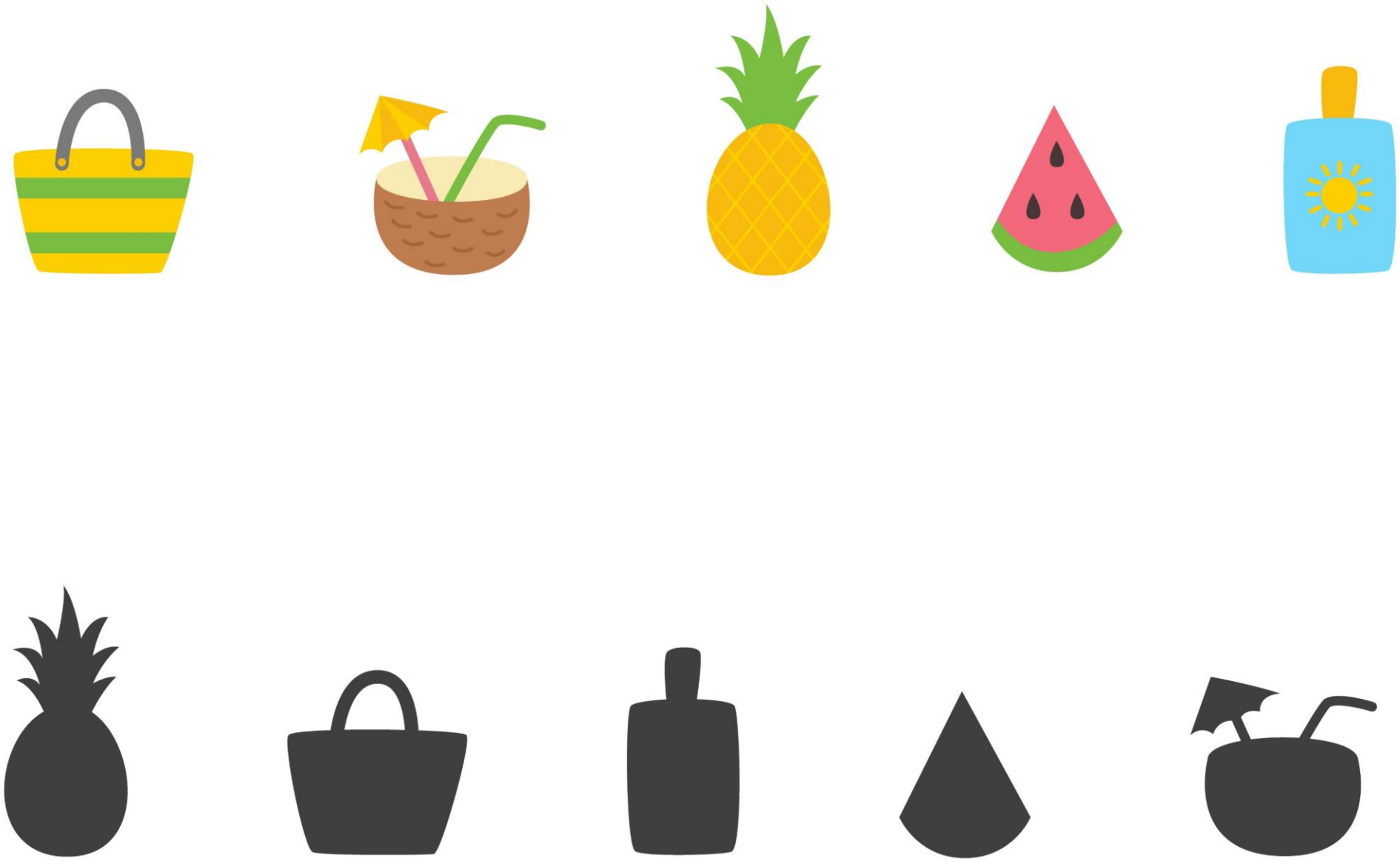

Actividades de Infantil y Primaria

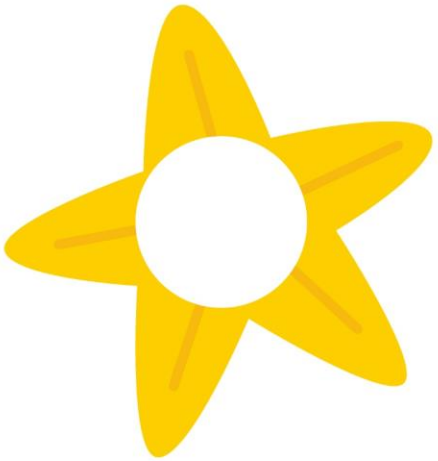

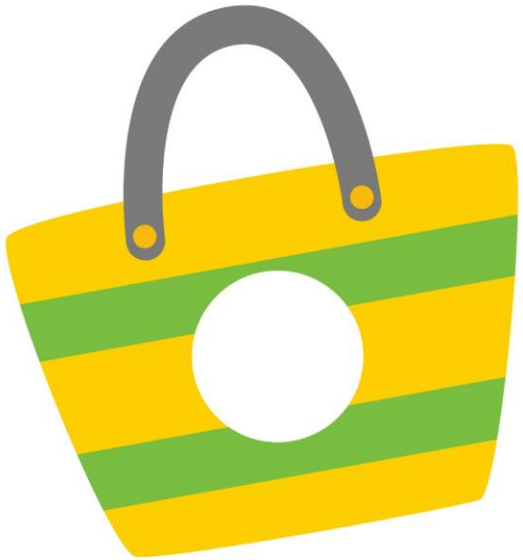

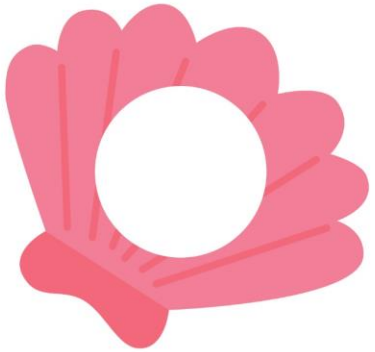

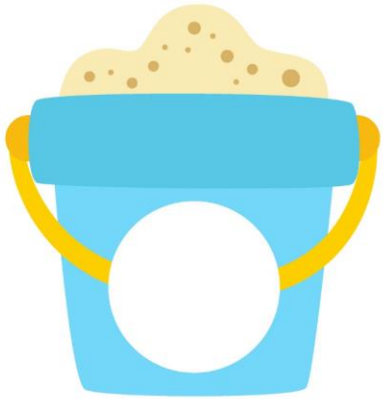

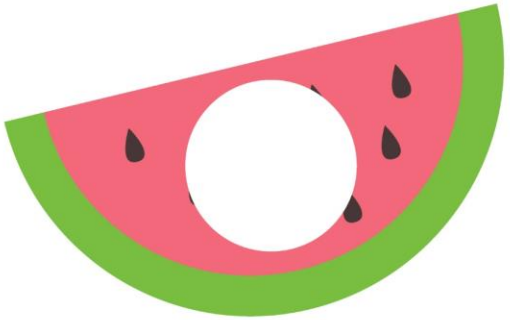

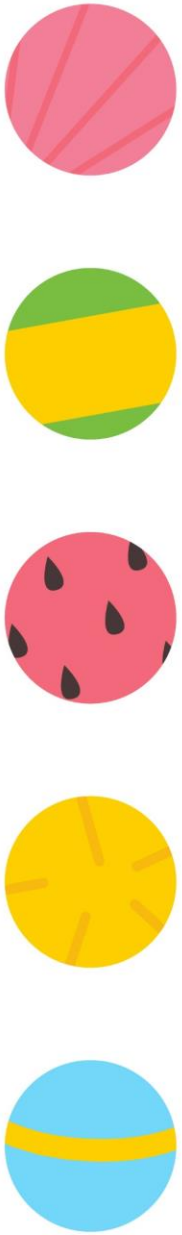

Actividades de Infantil y Primaria