Colorea para representar el número. Fíjate en el ejemplo.

Centenas Decenas Unidades

426

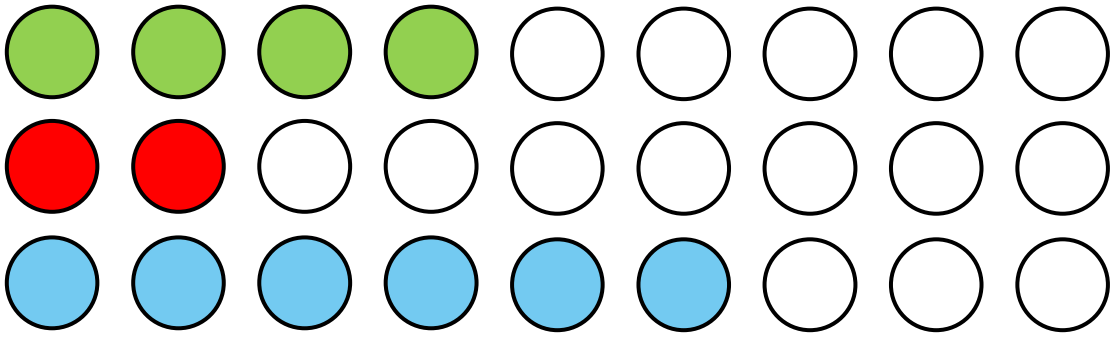

358

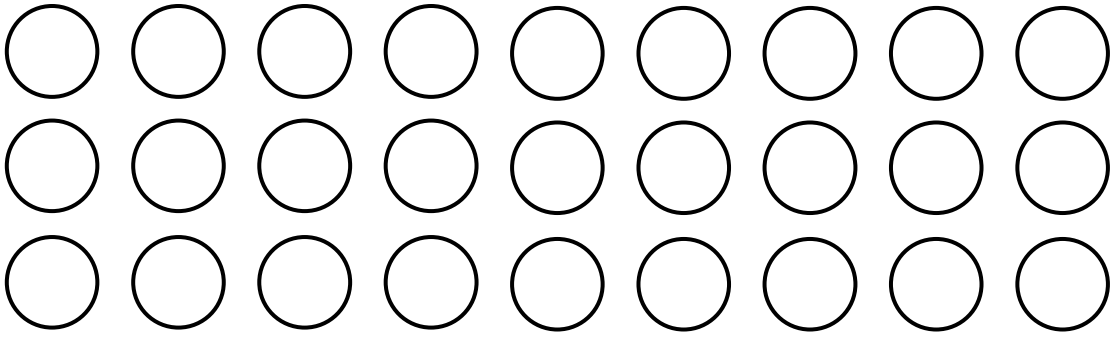

741

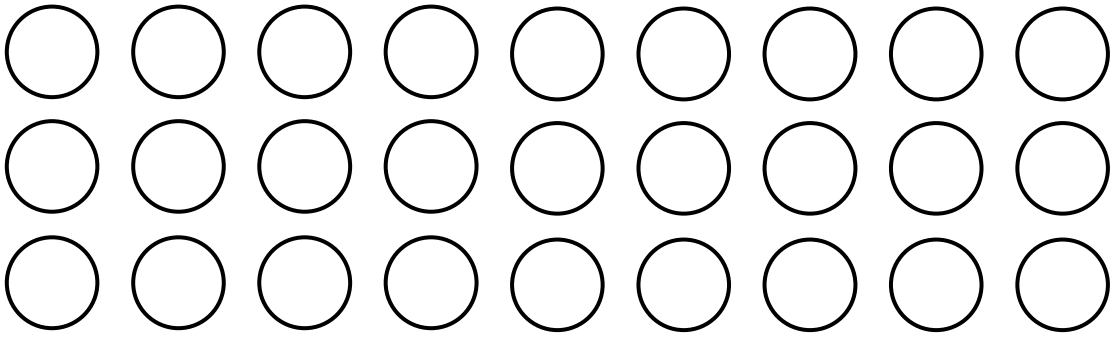

Actividades de Infantil y Primaria

Colorea para representar el número. Fíjate en el ejemplo.

Centenas Decenas Unidades

509

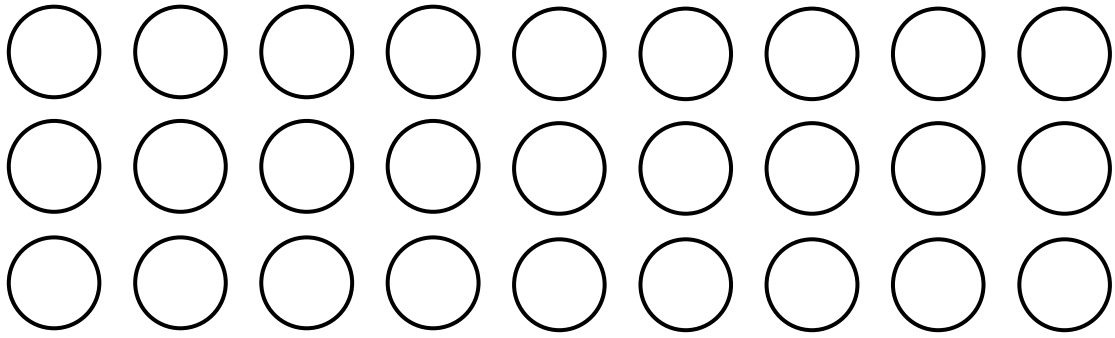

172

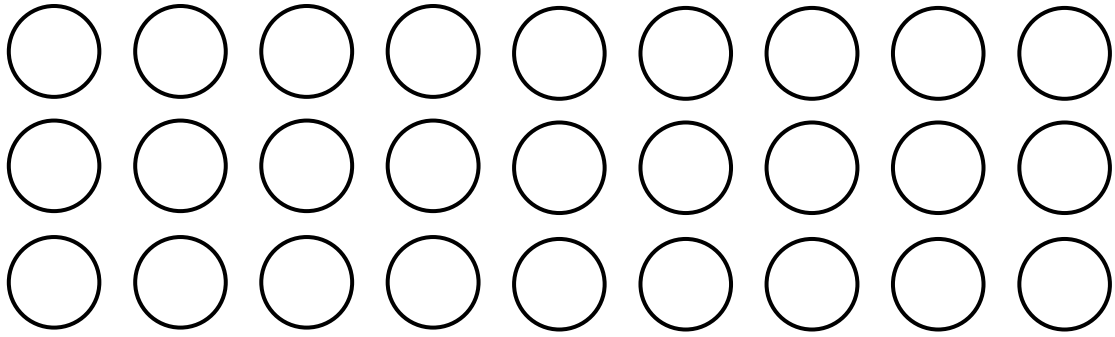

636

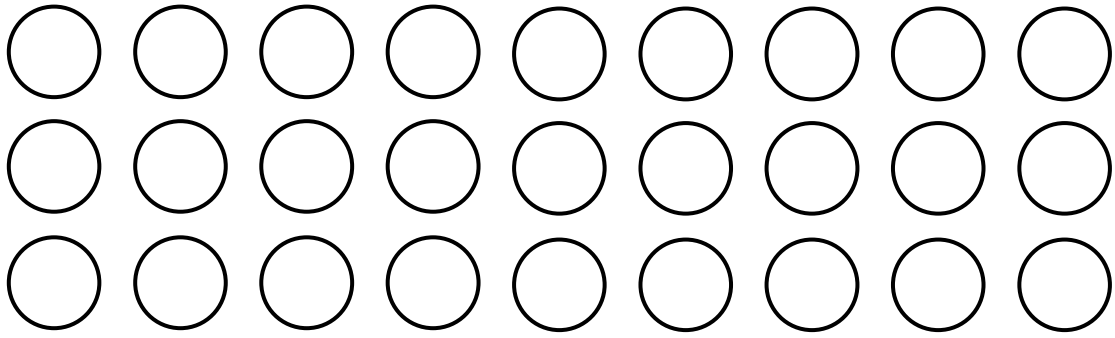

Actividades de Infantil y Primaria

Colorea para representar el número. Fíjate en el ejemplo.

Centenas Decenas Unidades

295

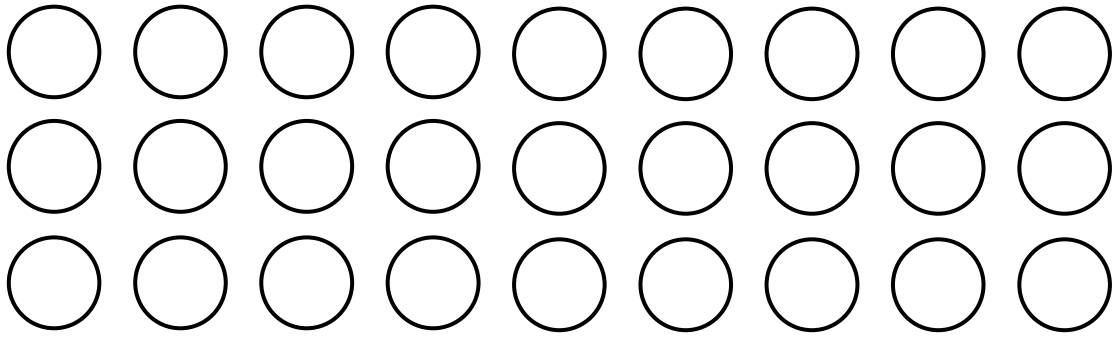

824

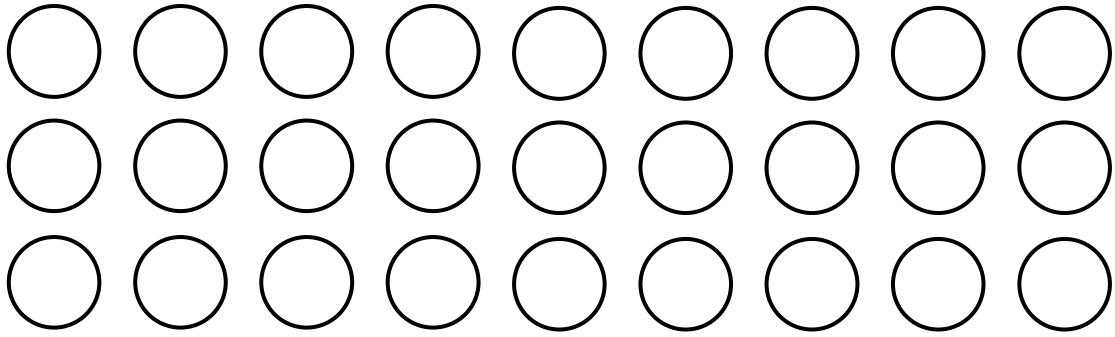

750

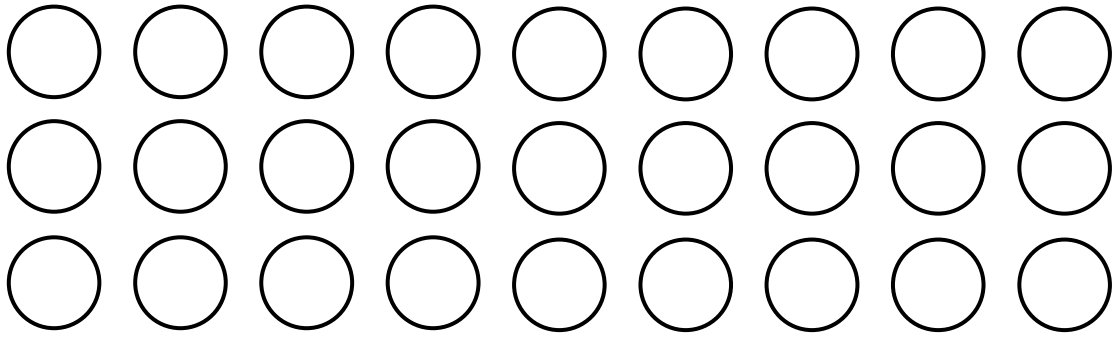

Actividades de Infantil y Primaria

Colorea para representar el número. Fíjate en el ejemplo.

Centenas Decenas Unidades

931

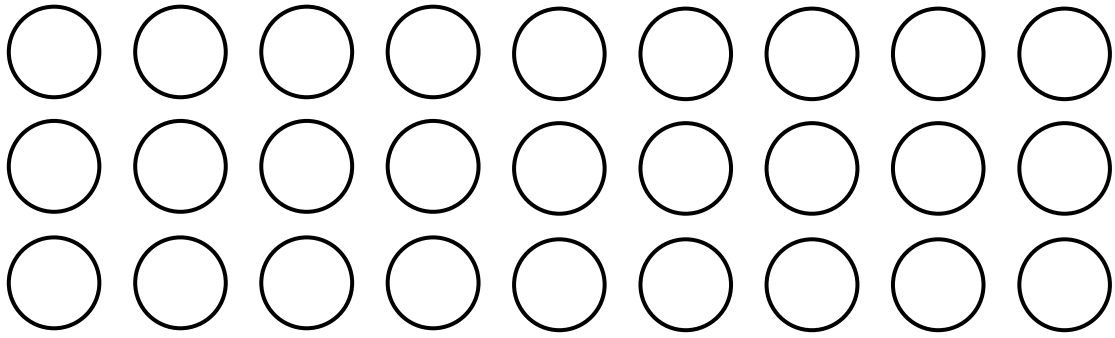

488

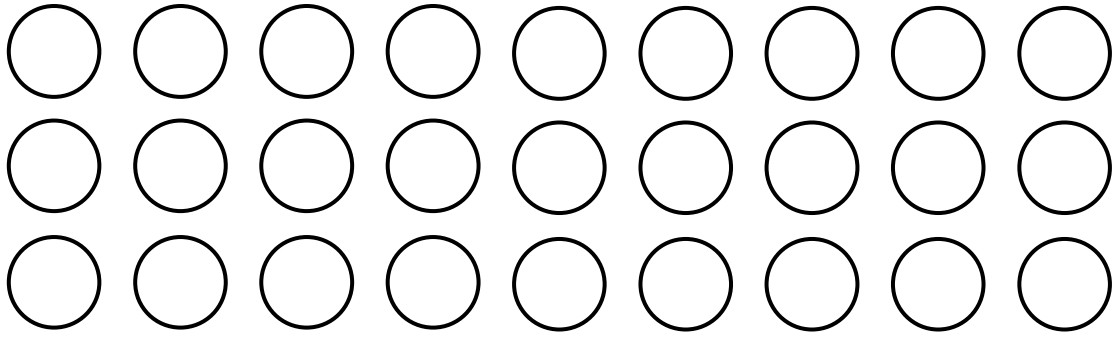

609

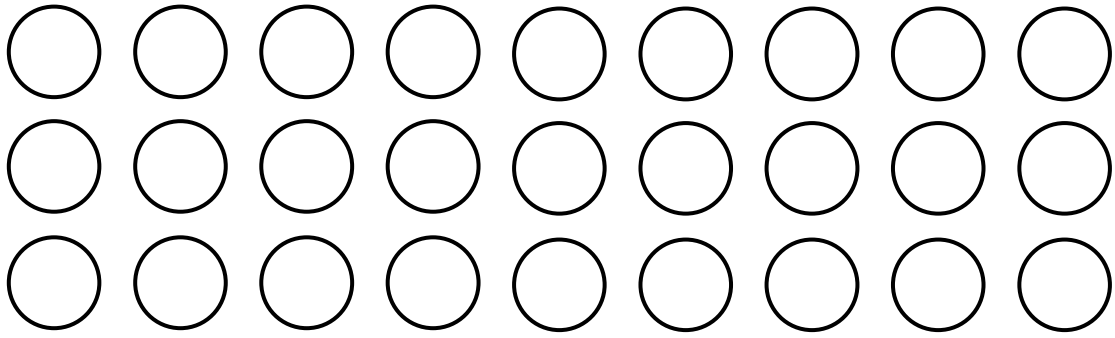

Actividades de Infantil y Primaria

Colorea para representar el número. Fíjate en el ejemplo.

Centenas Decenas Unidades

173

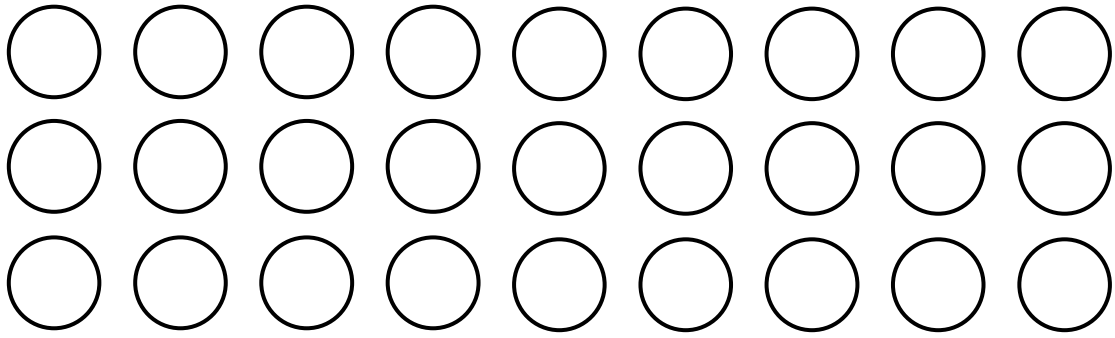

265

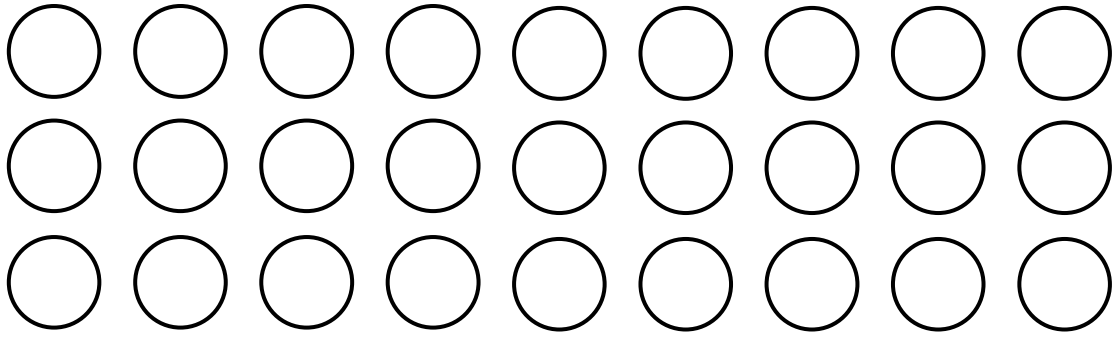

849

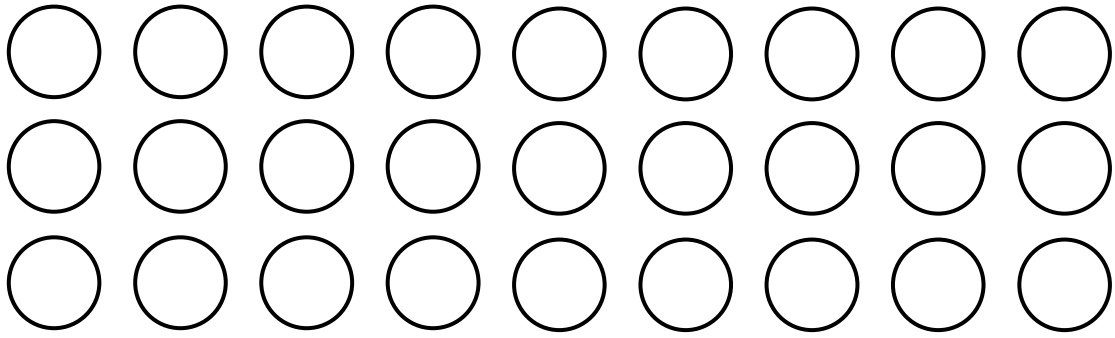

Actividades de Infantil y Primaria

Colorea para representar el número. Fíjate en el ejemplo.

Centenas Decenas Unidades

300

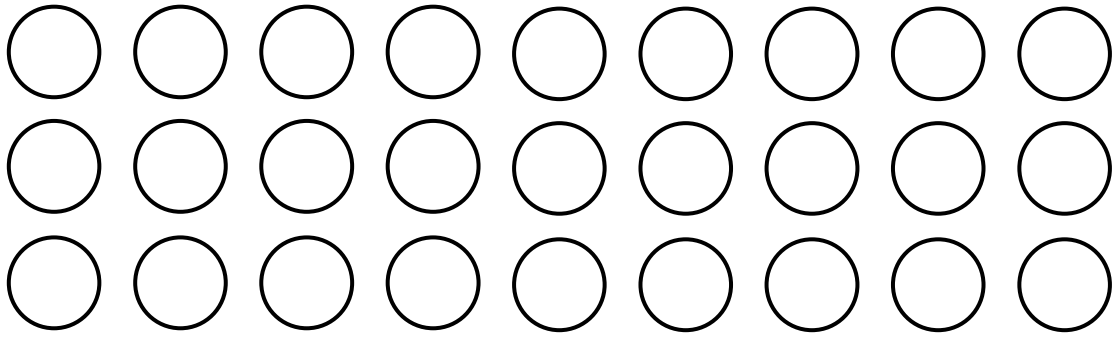

728

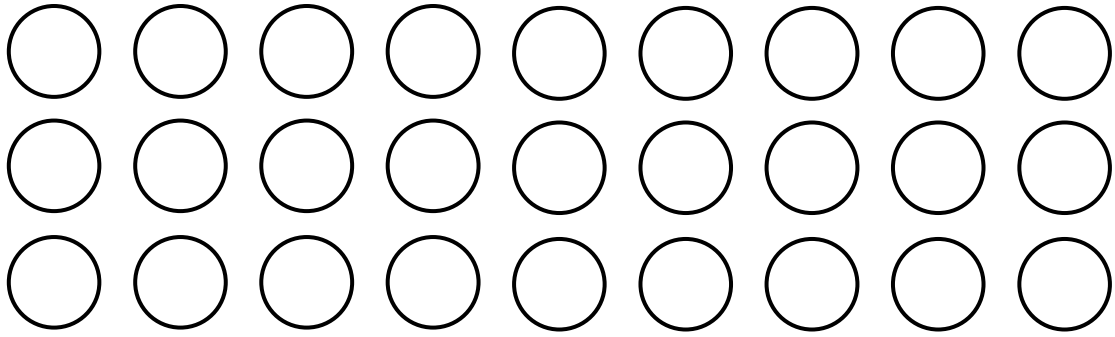

914

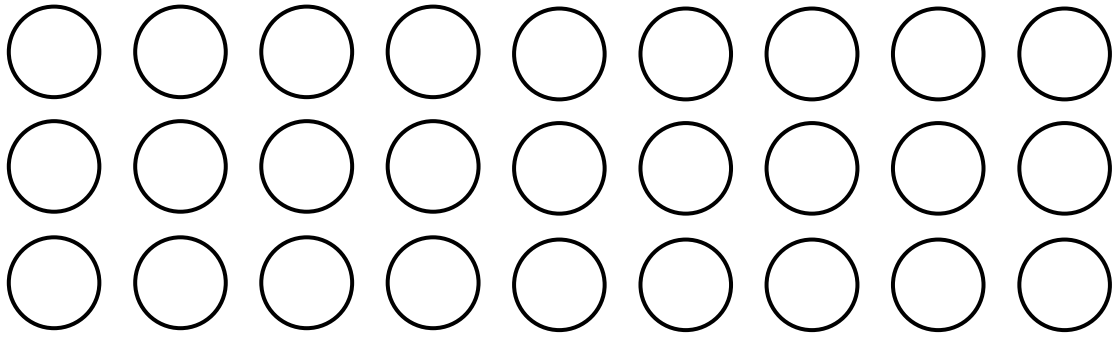

Actividades de Infantil y Primaria

Colorea para representar el número. Fíjate en el ejemplo.

Centenas Decenas Unidades

558

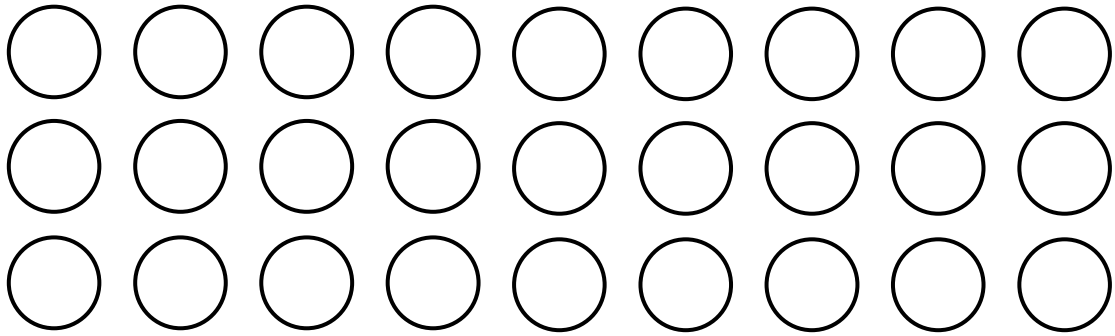

427

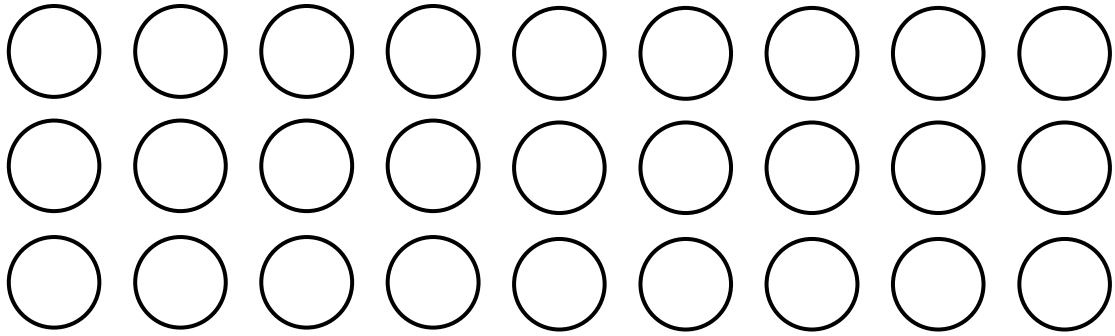

162

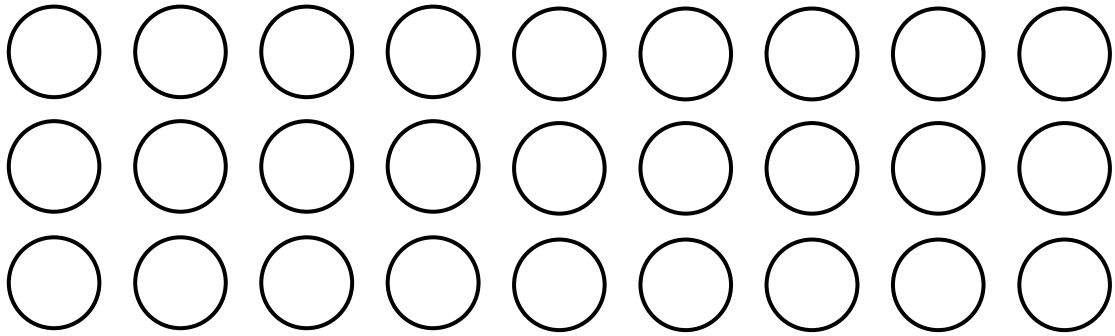

Actividades de Infantil y Primaria

Colorea para representar el número. Fíjate en el ejemplo.

Centenas Decenas Unidades

297

983

360

Actividades de Infantil y Primaria