CUADERNO DE ACTIVIDADES:

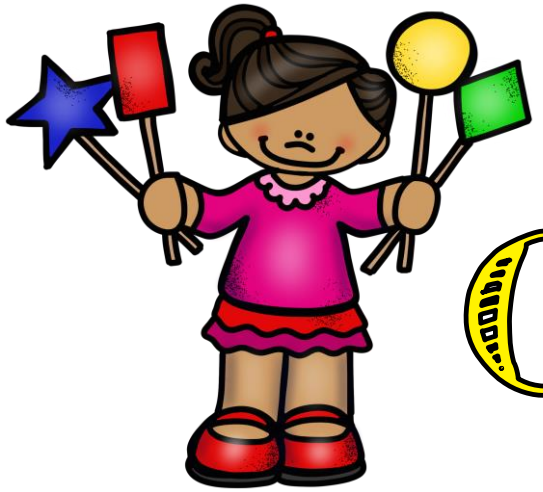

FIGURAS GEOMÉTRICAS

Actividades de Infantil y Primaria

Actividades de Infantil y Primaria

¿Cuántos lados tiene cada uno?

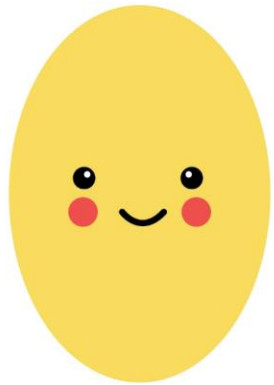

3
2
1
0

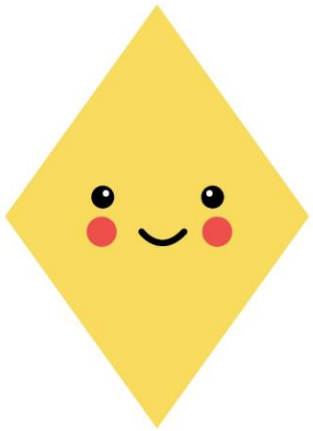

4
5
6
3

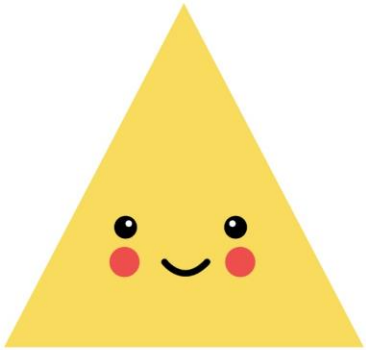

5
3
4
2

Actividades de Infantil y Primaria

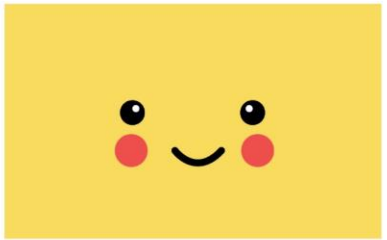

3
4
5
6

Actividades de Infantil y Primaria

Recorta y pega donde corresponda:

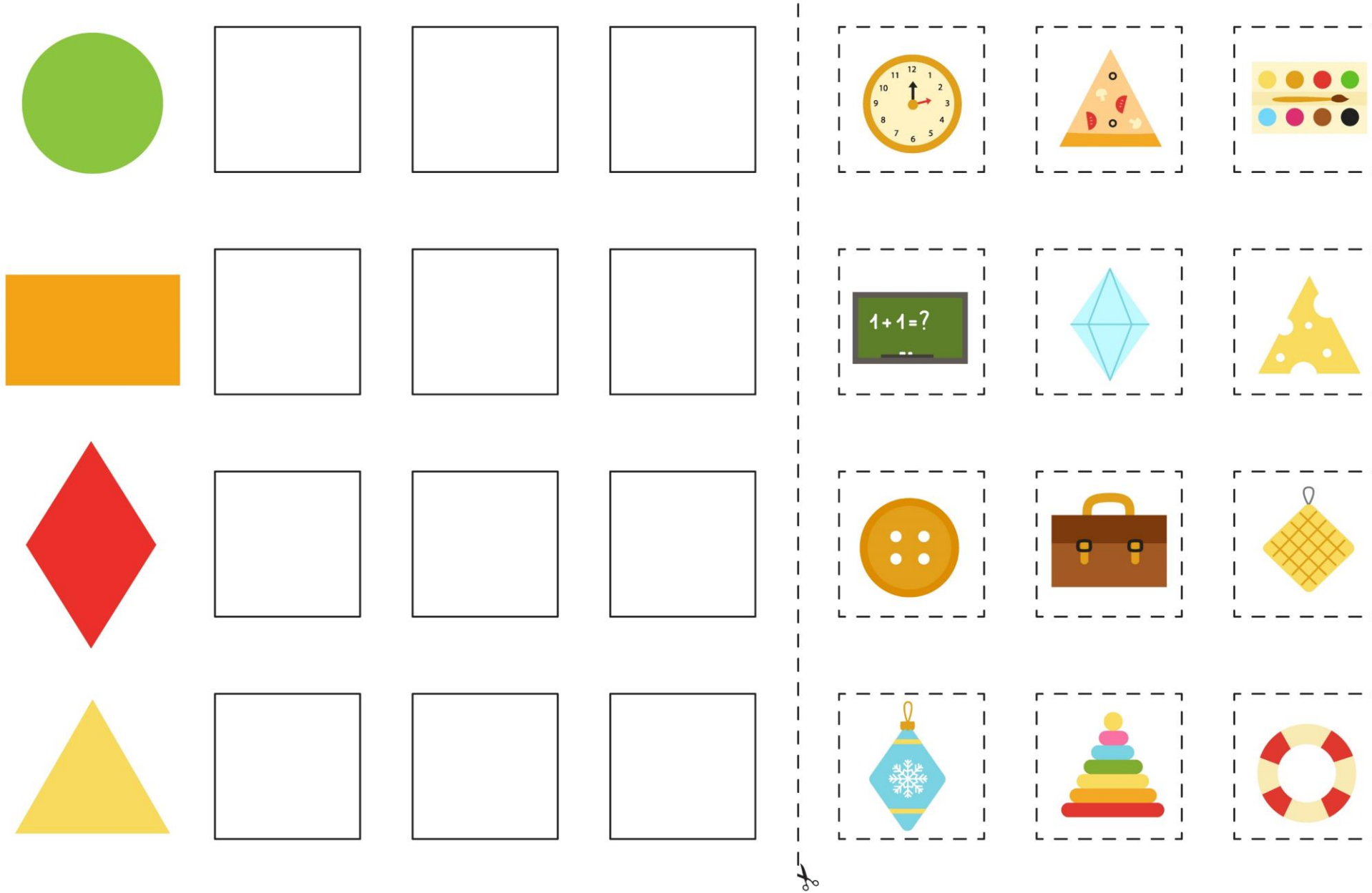

¿Cuál es la silueta del dibujo?

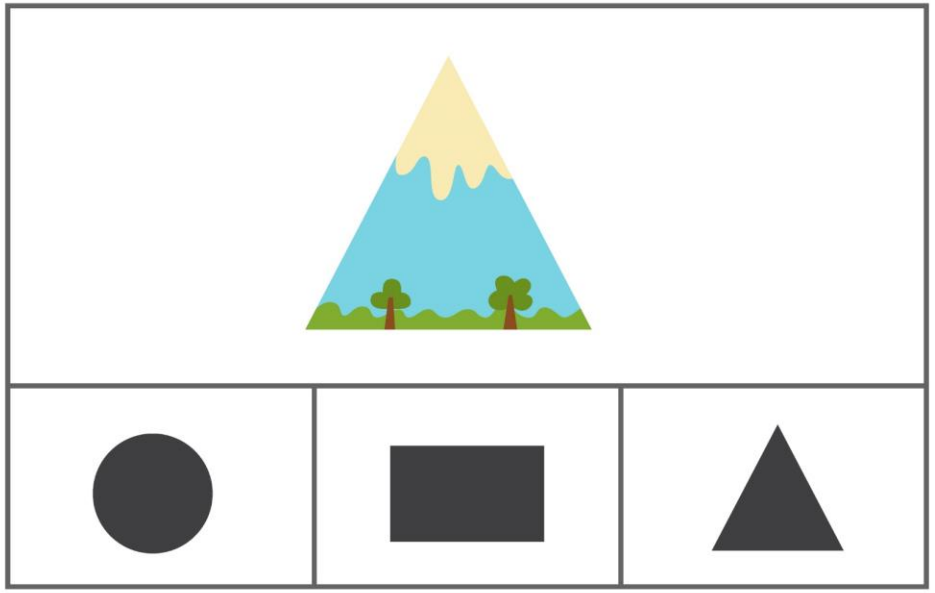

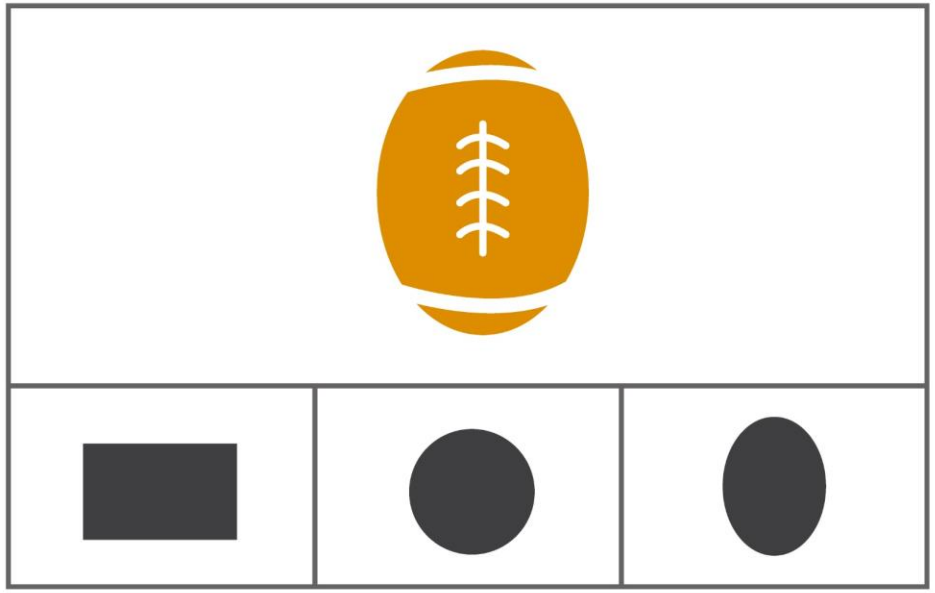

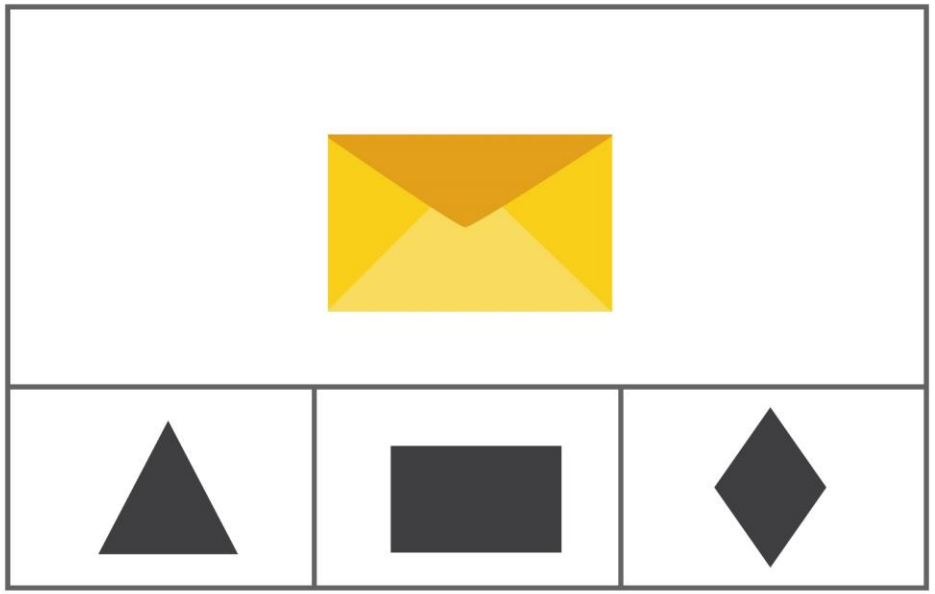

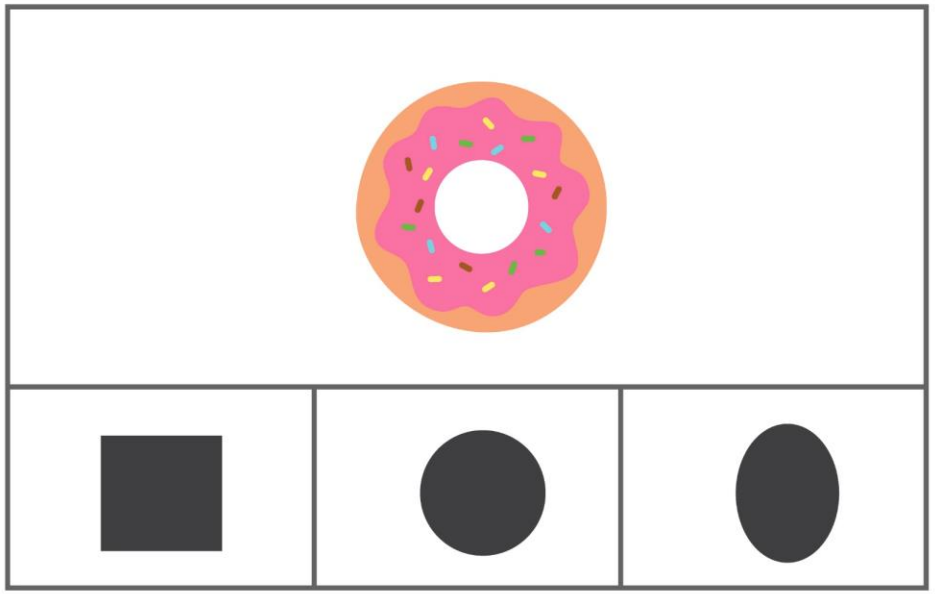

Empareja:

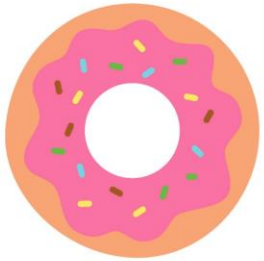
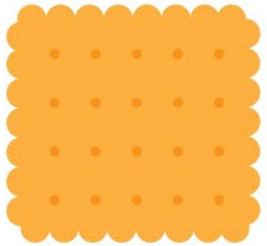
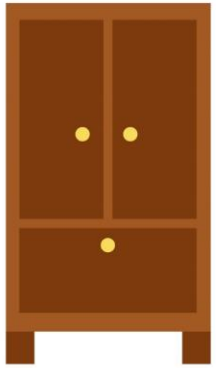
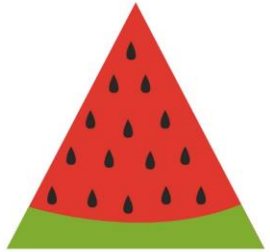

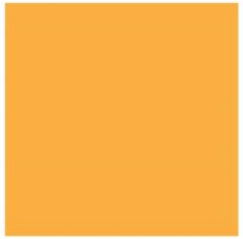
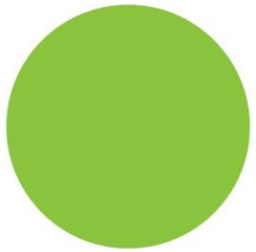
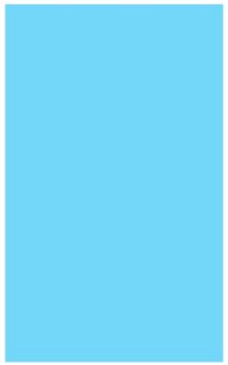

Actividades de Infantil y Primaria

¿Cuántos lados tiene cada uno?

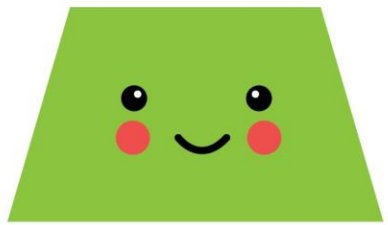

3
5
2
4

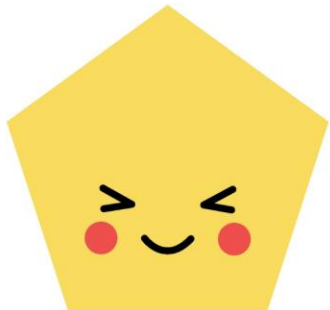

4
3
6
5

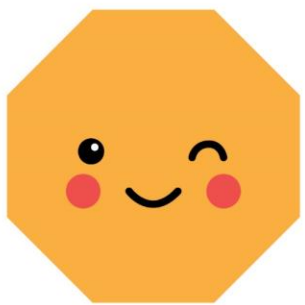

6
7
8
9

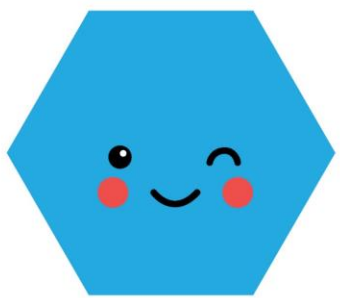

7
6
8
5

Actividades de Infantil y Primaria

Rodea el dibujo que tenga la forma geométrica de la izquierda:

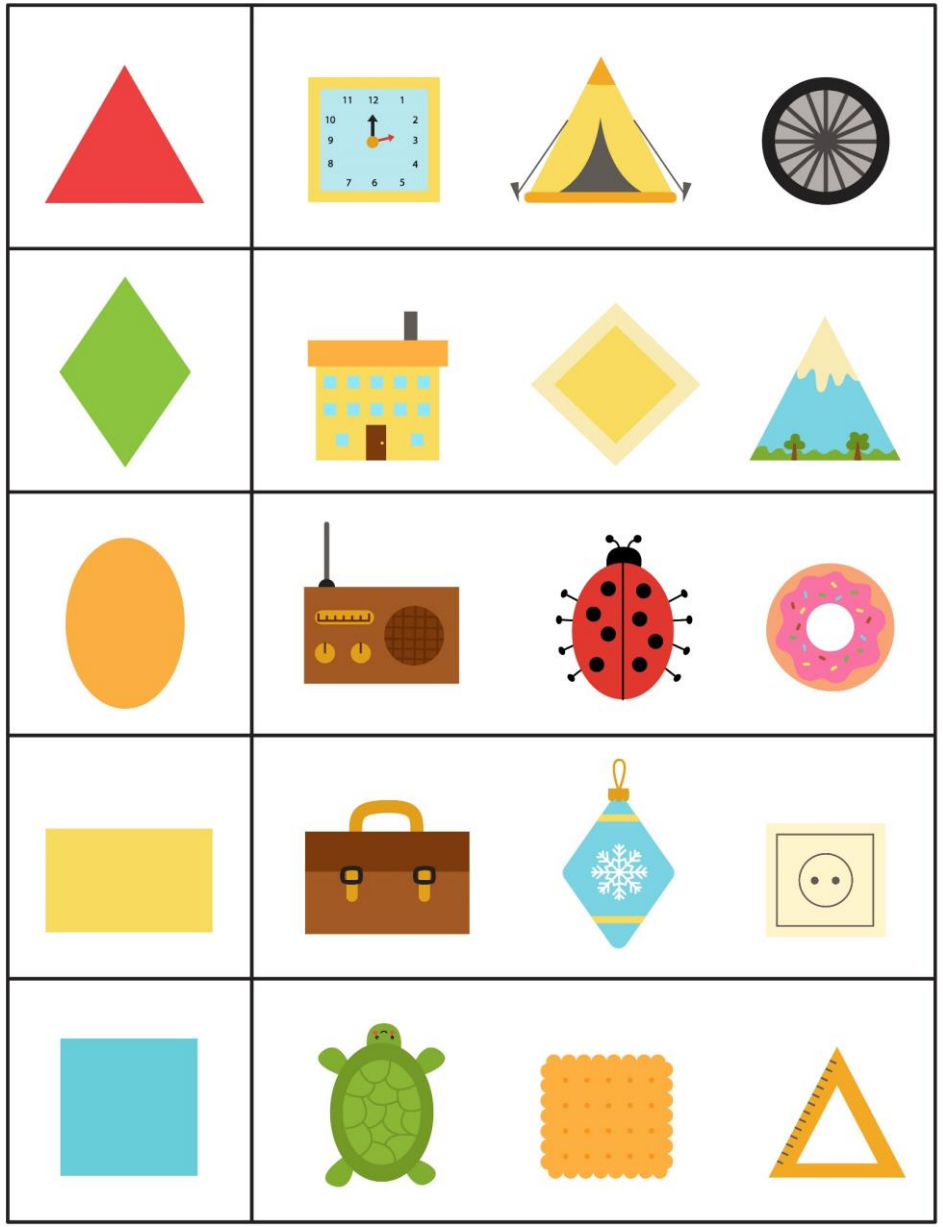

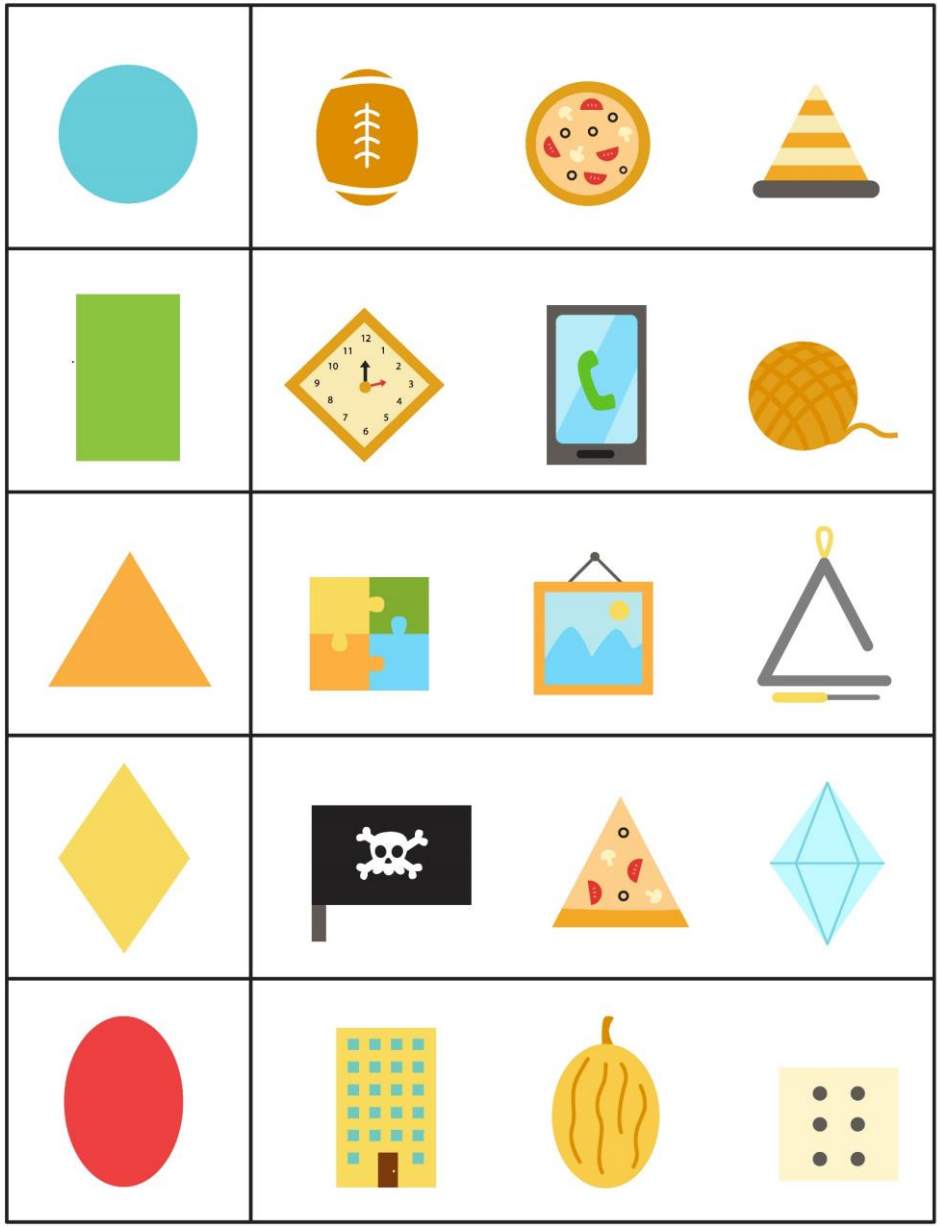

¿Cuál es la silueta del dibujo?

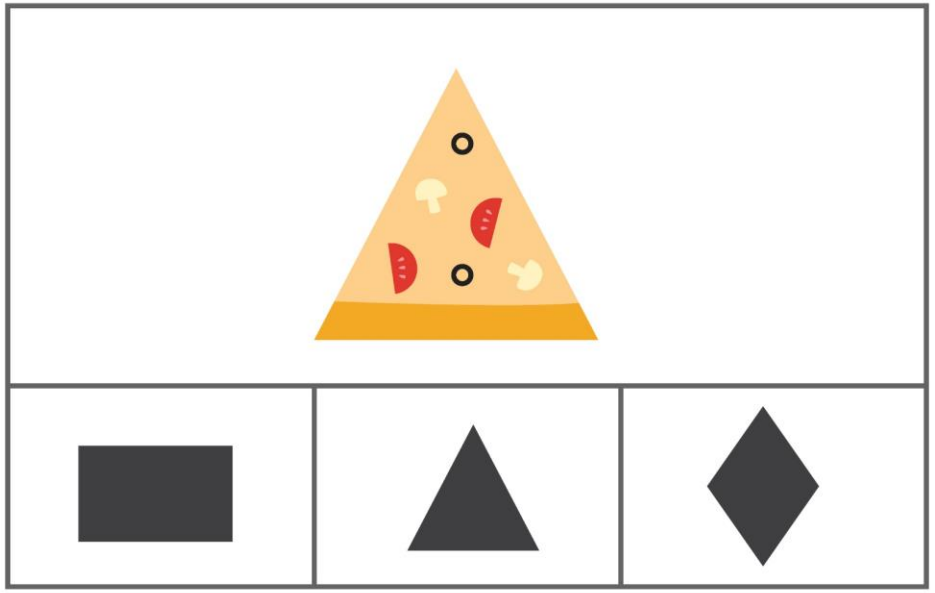

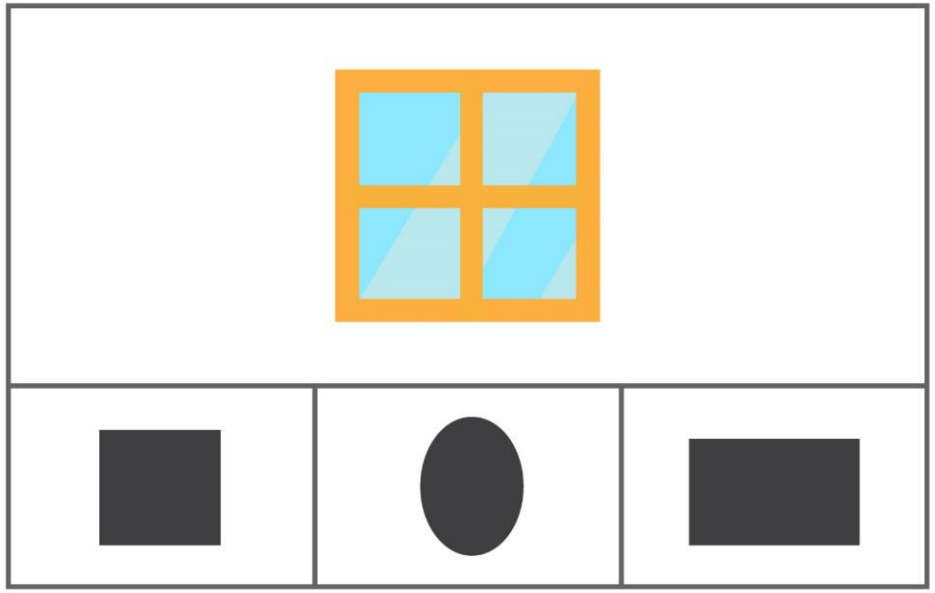

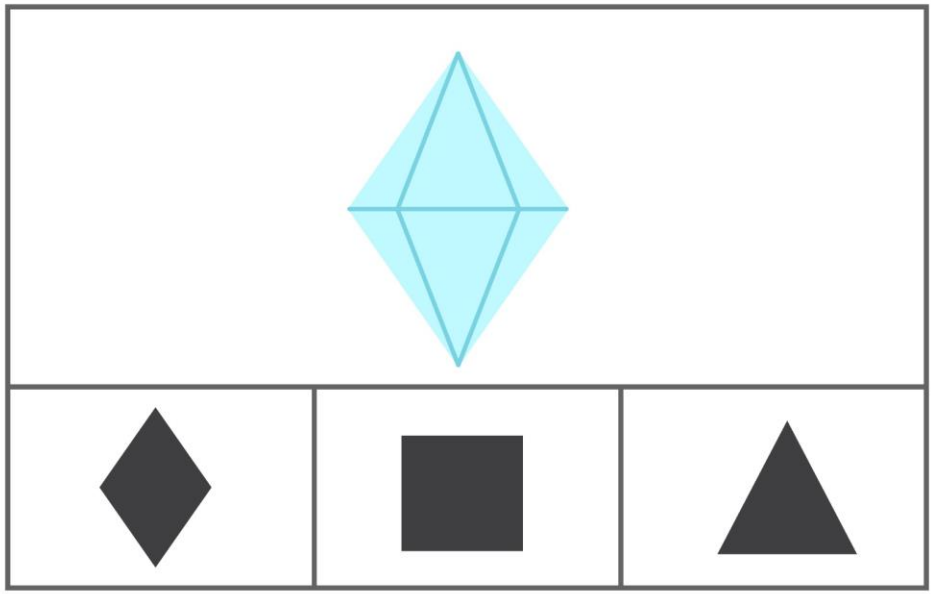

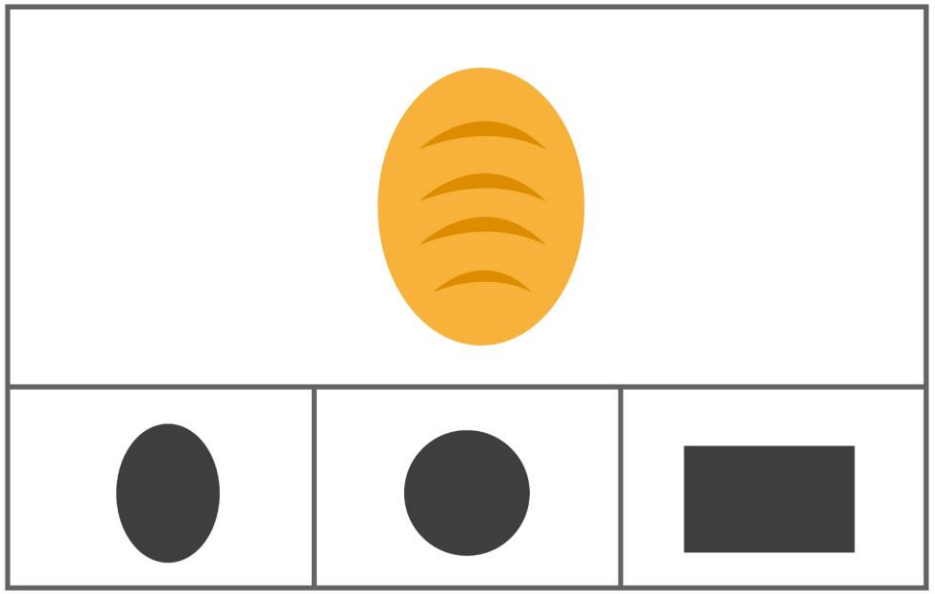

Actividades de Infantil y Primaria

Recorta y pega donde corresponda:

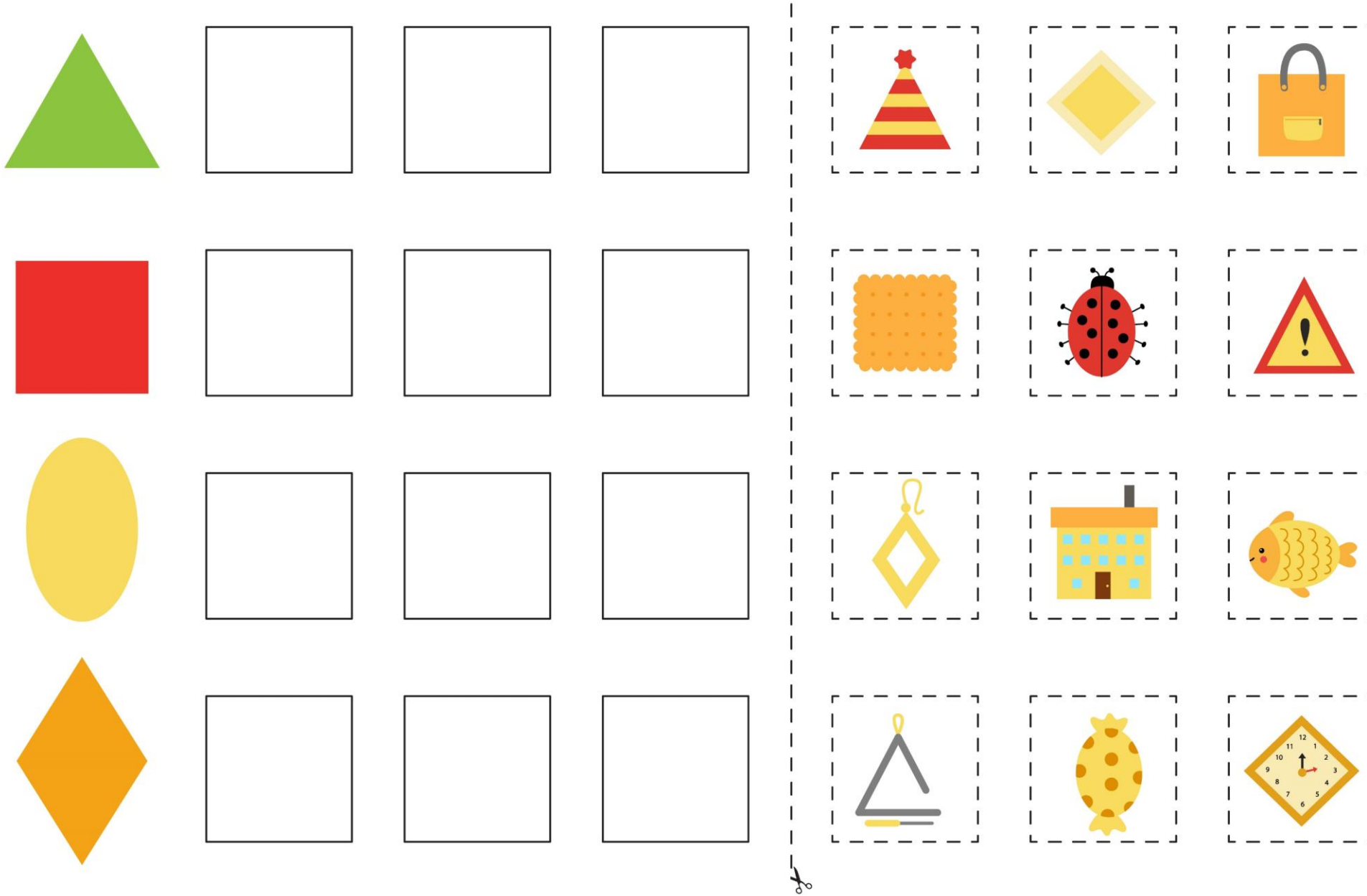

Actividades de Infantil y Primaria

Empareja:

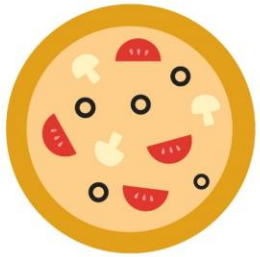
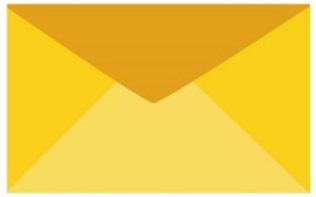
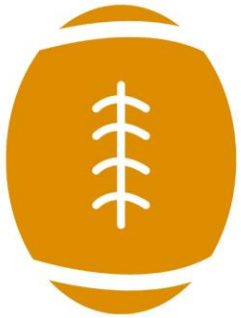
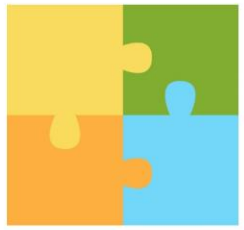

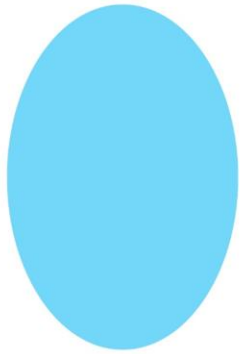
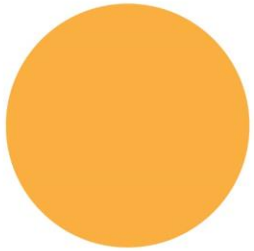
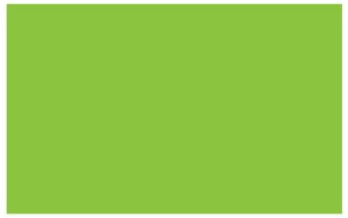

Actividades de Infantil y Primaria

¿Cuántos lados tiene cada uno?

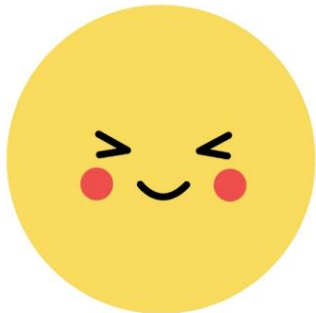

3
2
1
0

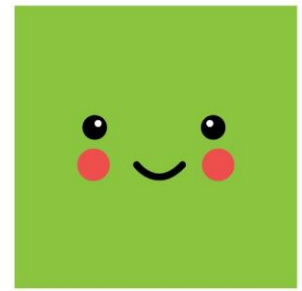

3
4
5
6

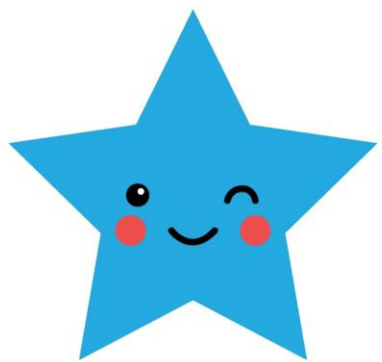

4
7
5
6

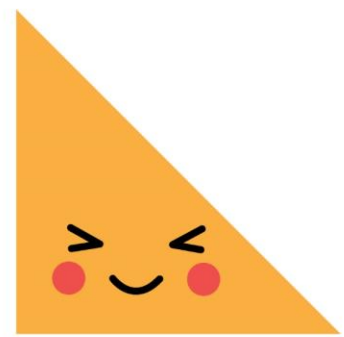

2
3
4
5

Actividades de Infantil y Primaria

Recorta y pega donde corresponda:

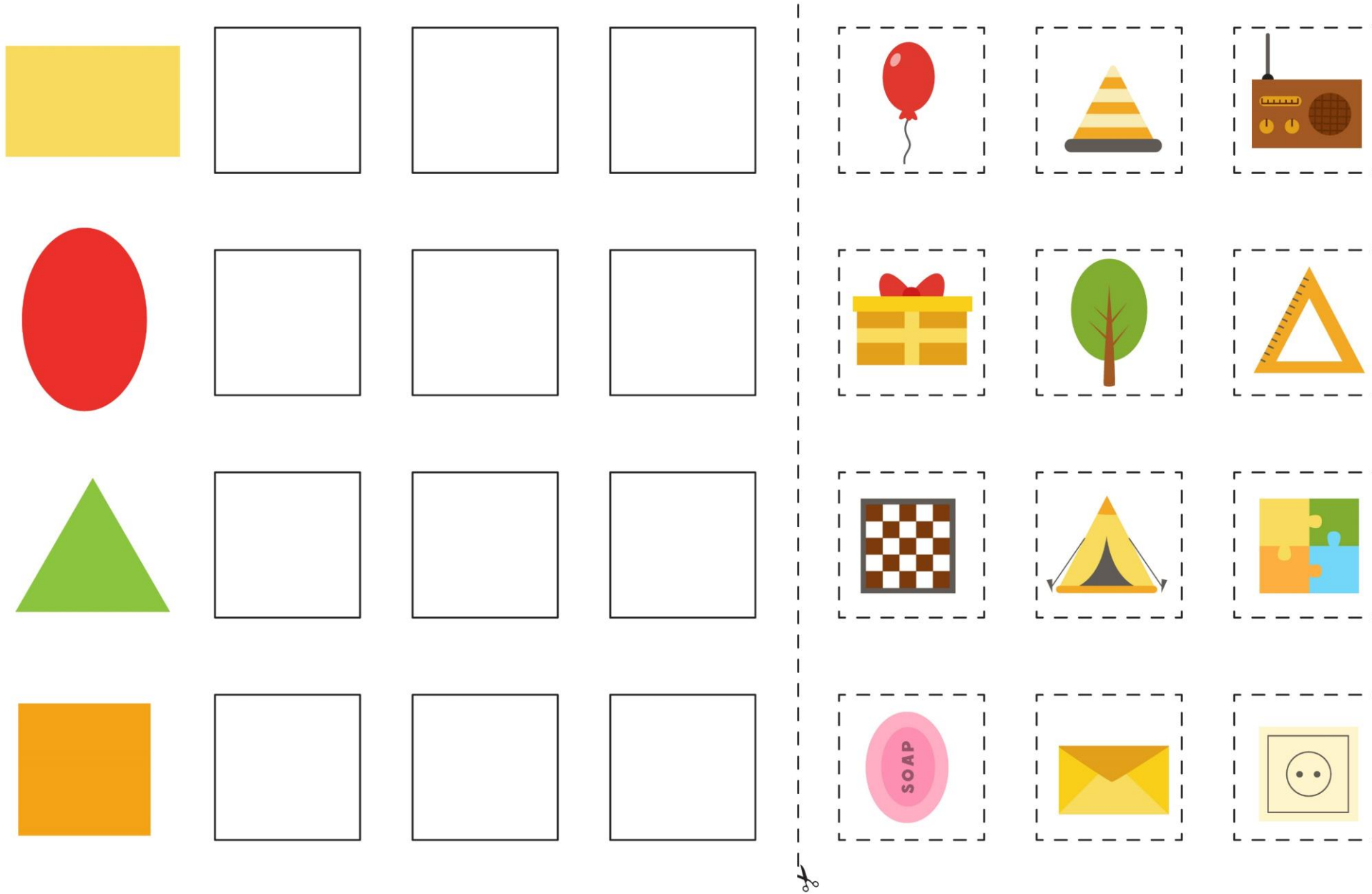

Empareja:

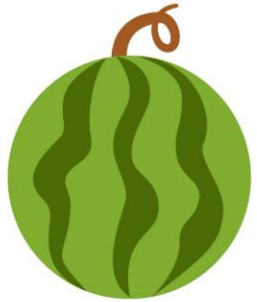
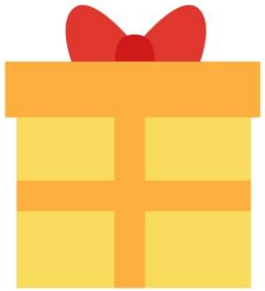

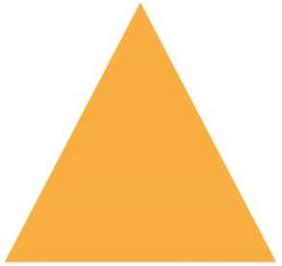
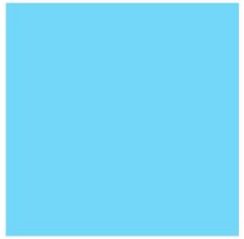

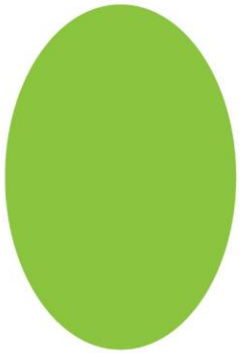

Actividades de Infantil y Primaria

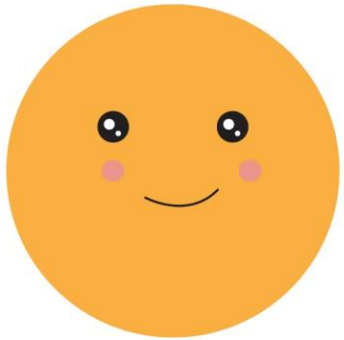

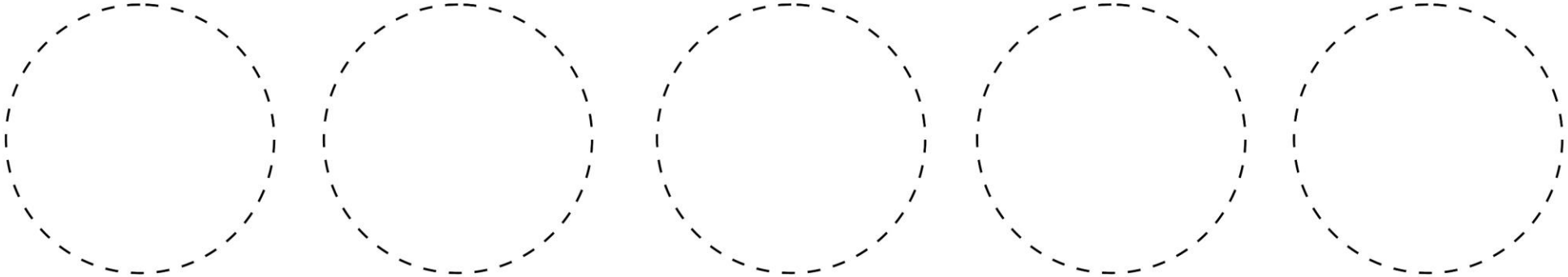

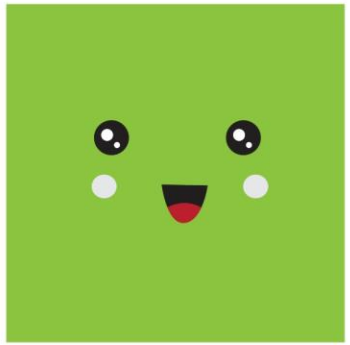

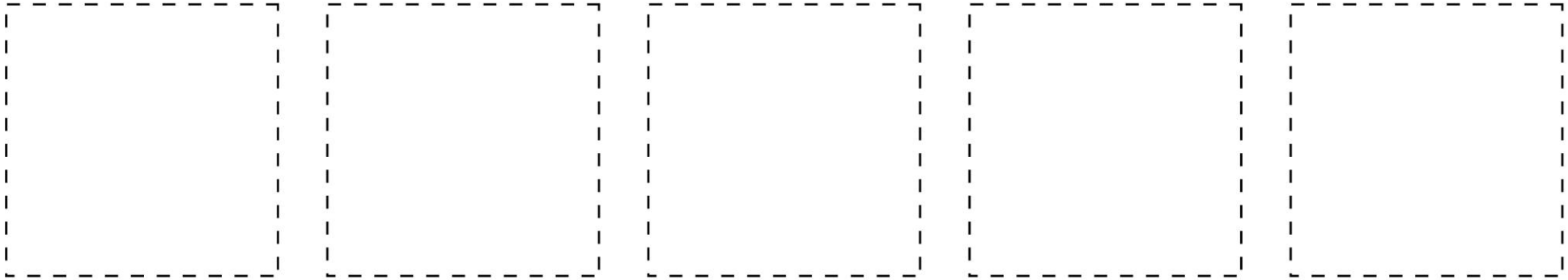

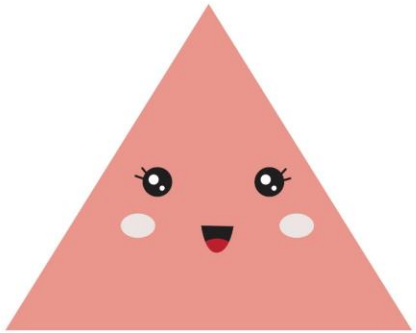

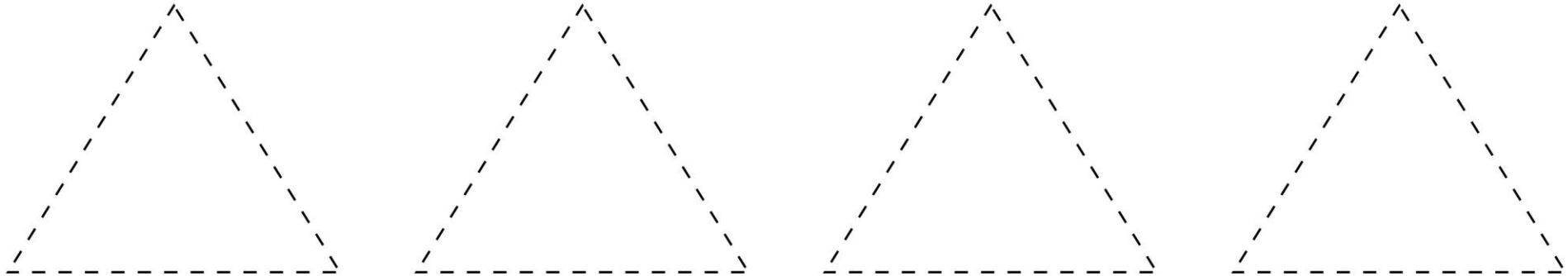

Actividades de Infantil y Primaria

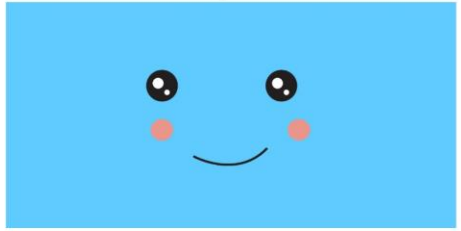

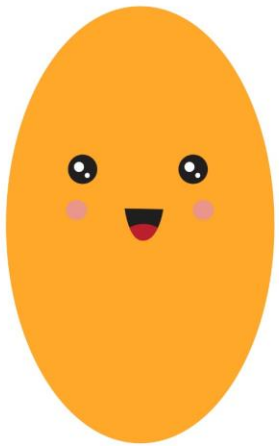

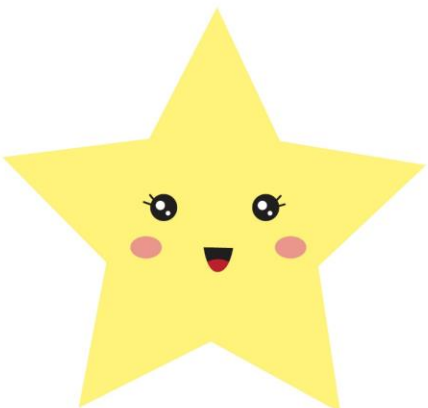