Actividades de Infantil y Primaria

CUADERNO MATEMÁTICO DE NAVIDAD

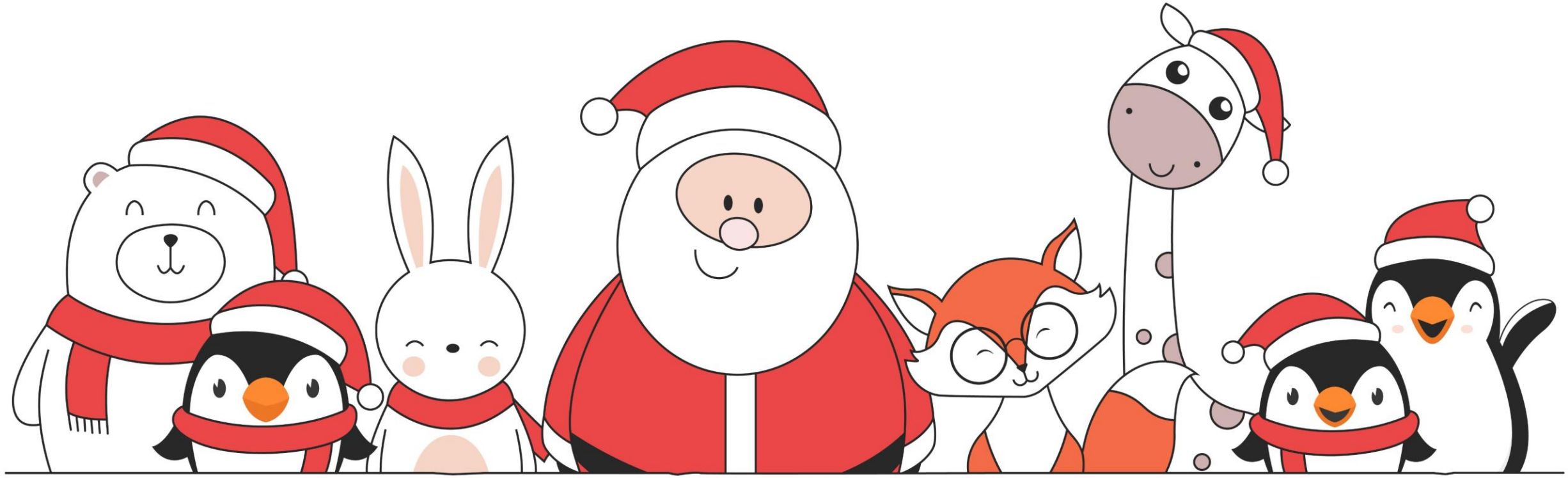

Empareja:

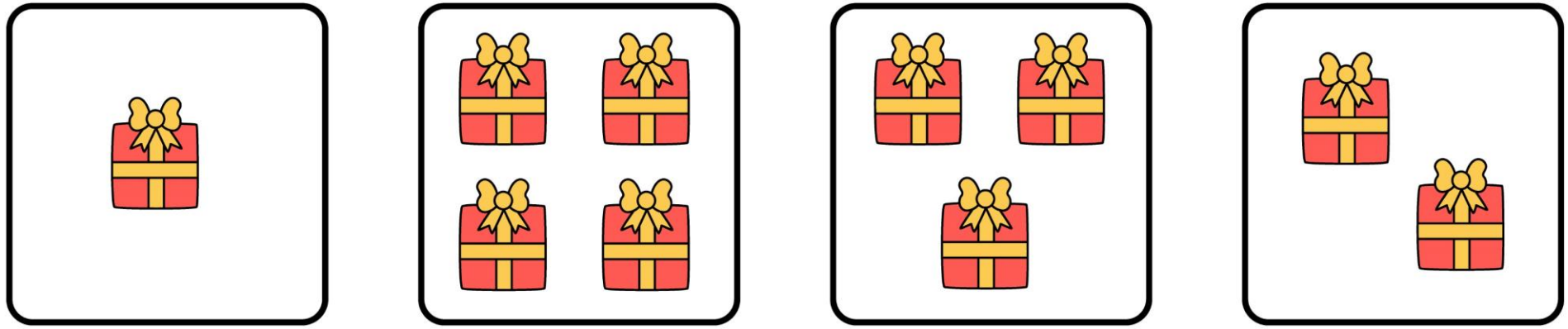

1 2 3 4

Actividades de Infantil y Primaria

¿Más, menos o igual?

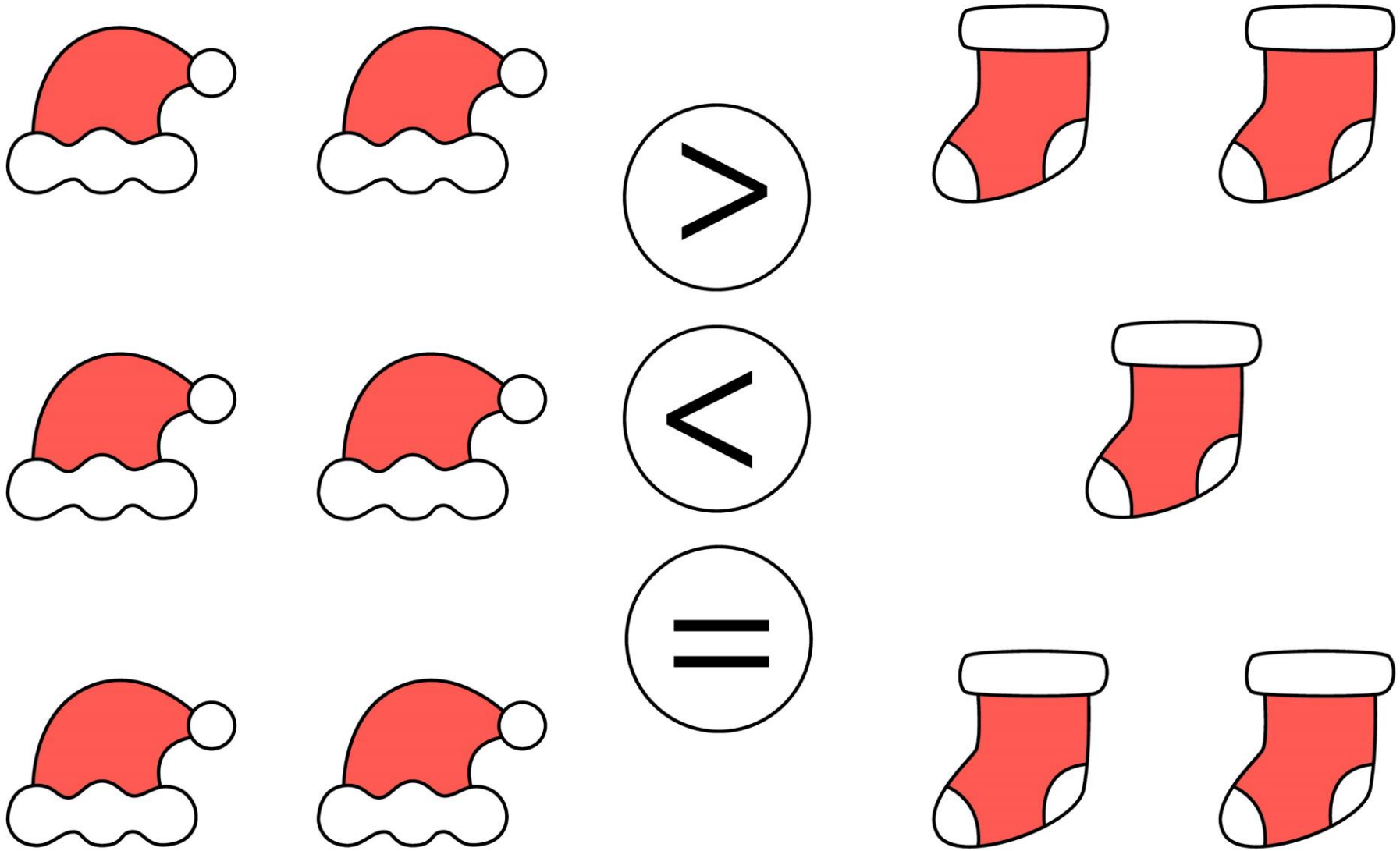

Actividades de Infantil y Primaria

Recorta y pega

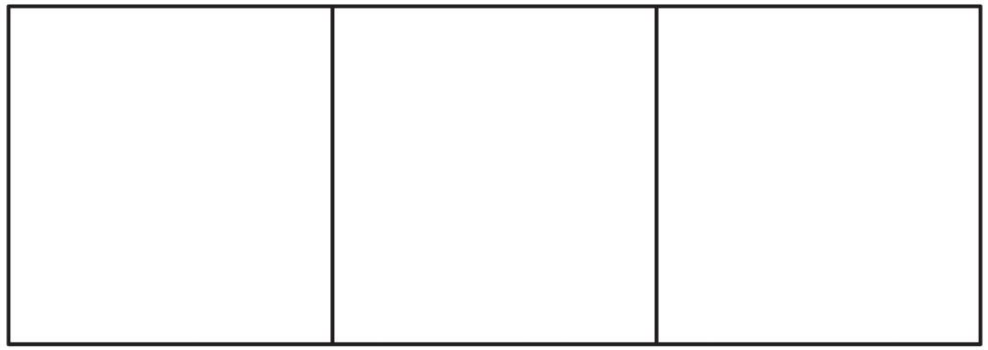

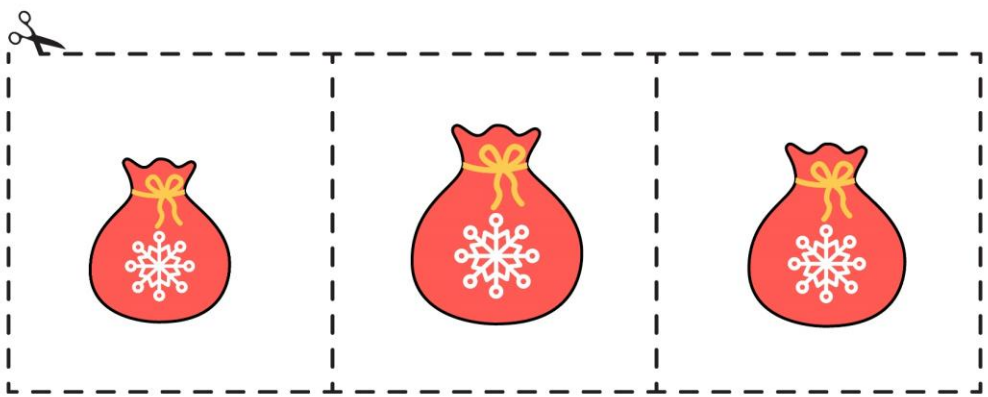

De menor a mayor:

De mayor a menor:

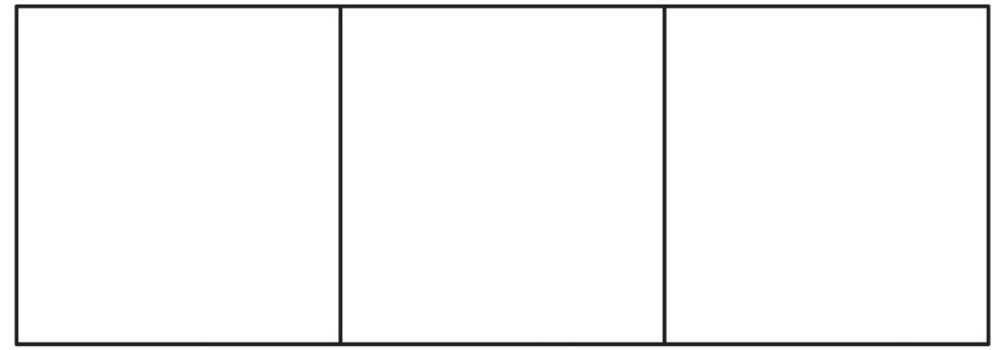

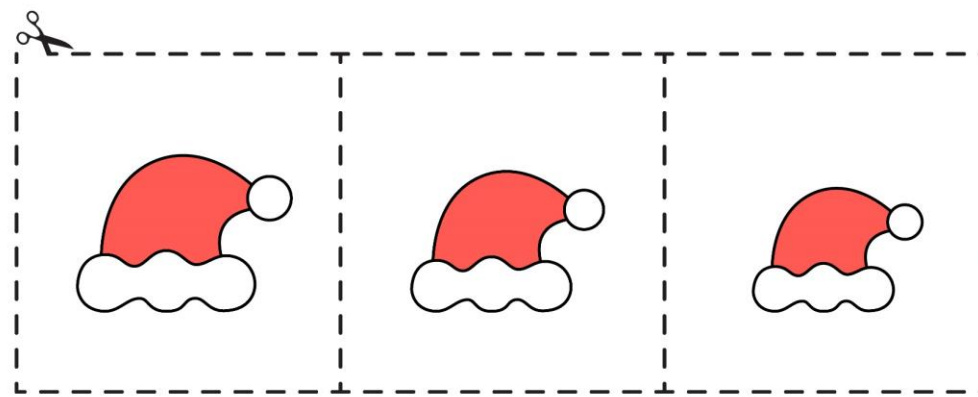

Actividades de Infantil y Primaria

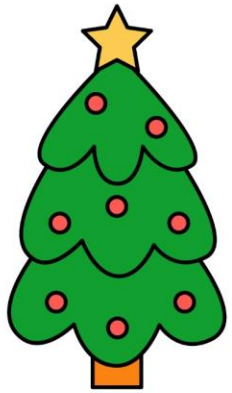

Cuenta y rodea el número correcto:

0
2
3
1

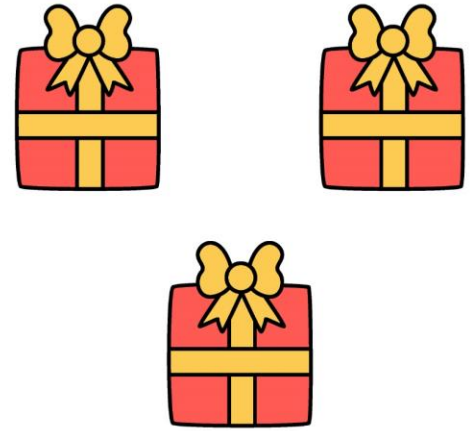

7
3
5
4

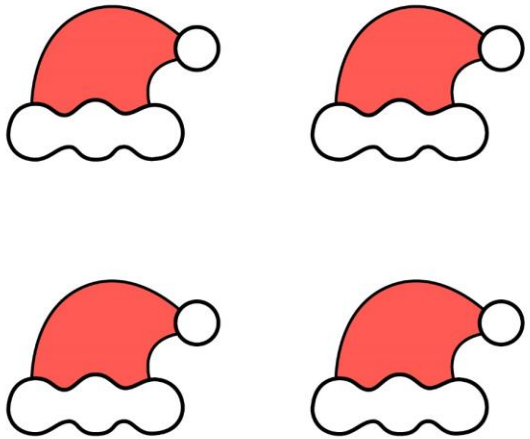

5
3
4
2

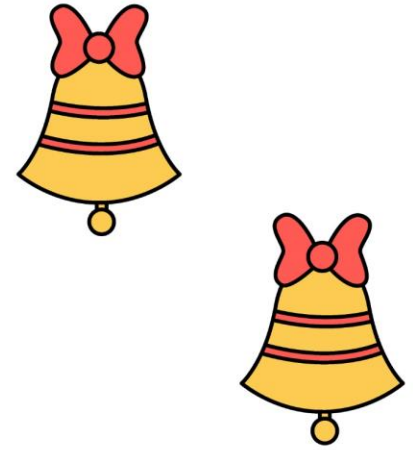

4
2
1
3

Actividades de Infantil y Primaria

¿Más, menos o igual?

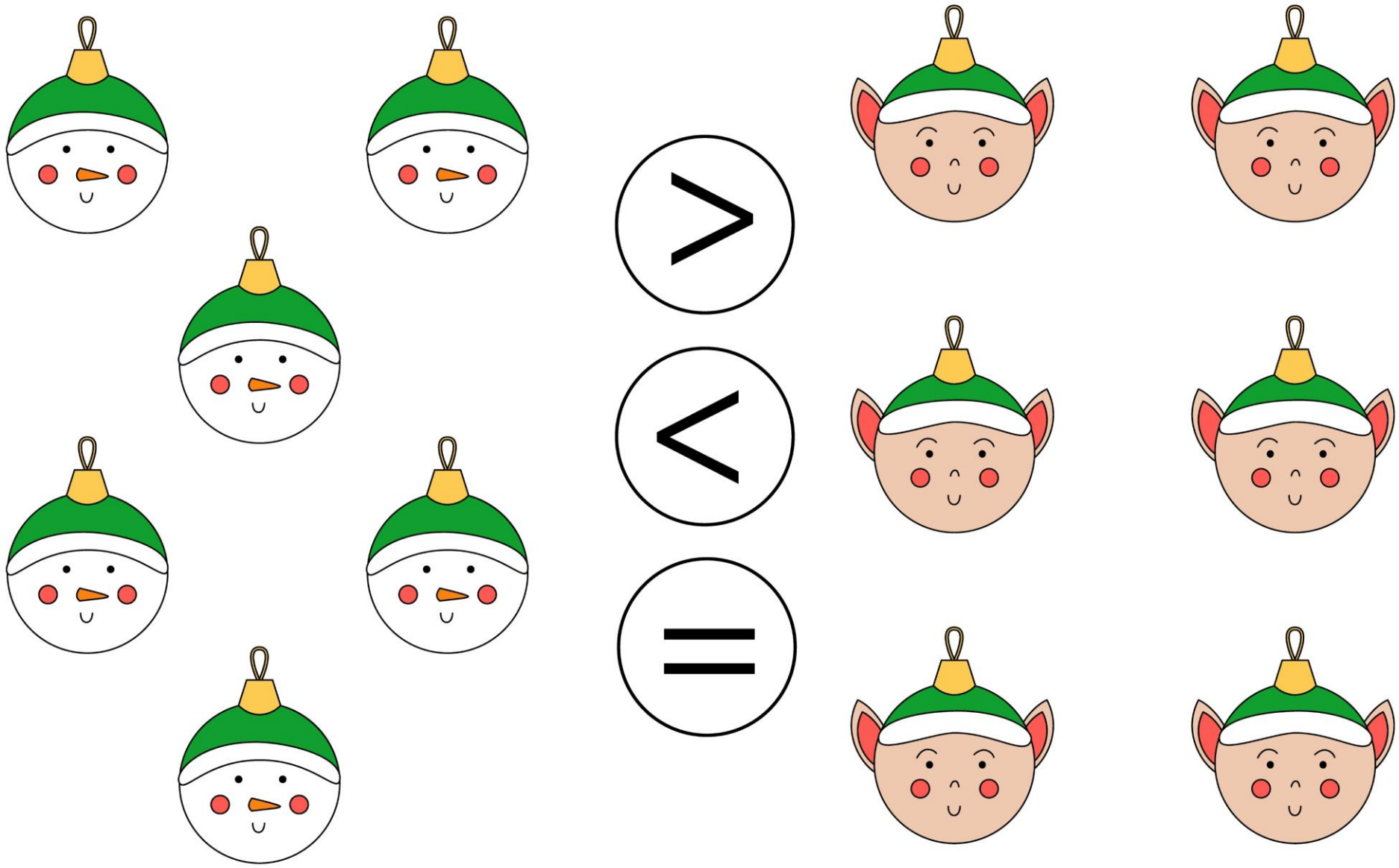

Actividades de Infantil y Primaria

Calcula:

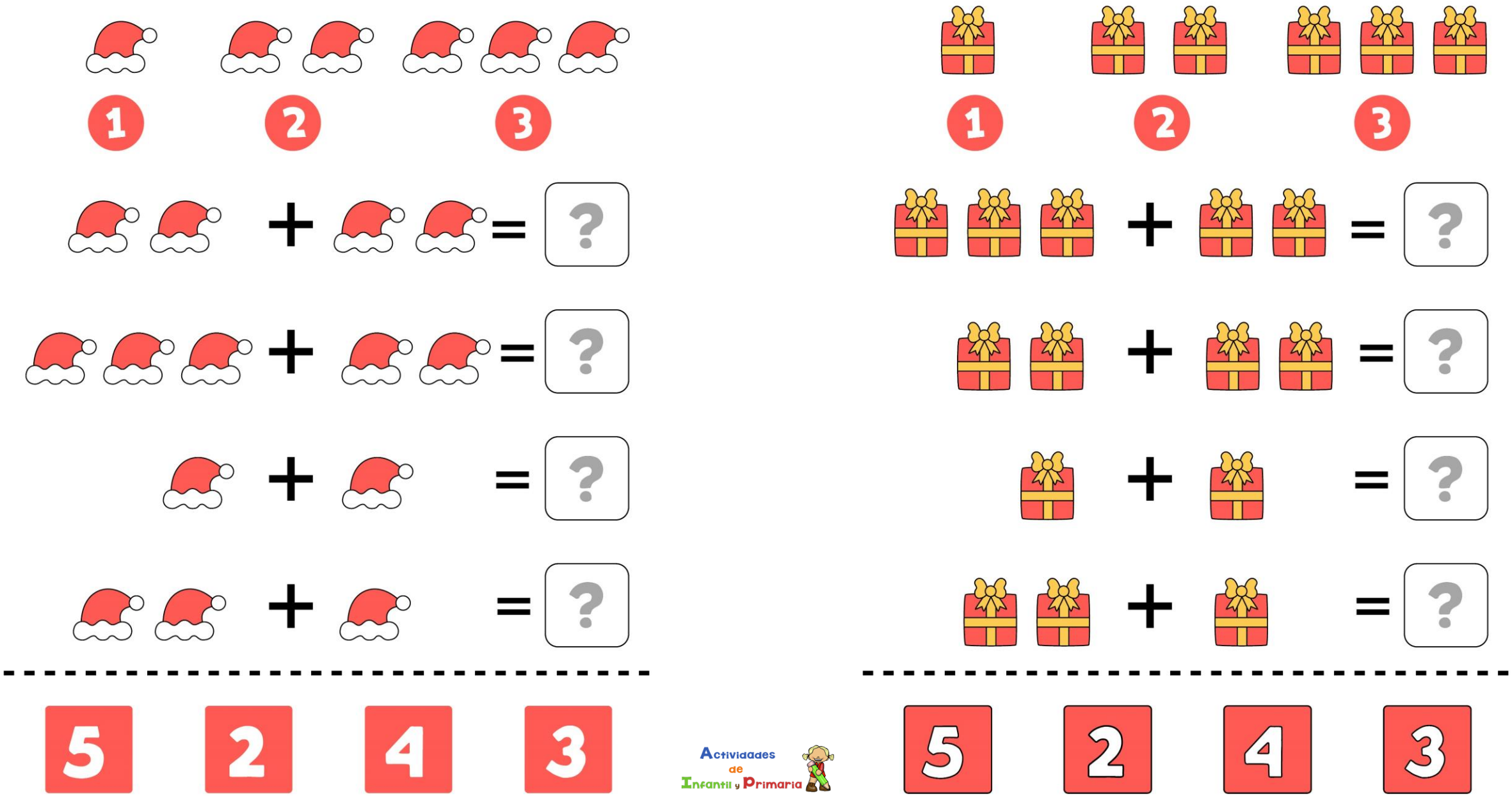

Actividades de Infantil y Primaria

Cuenta y rodea el número correcto:

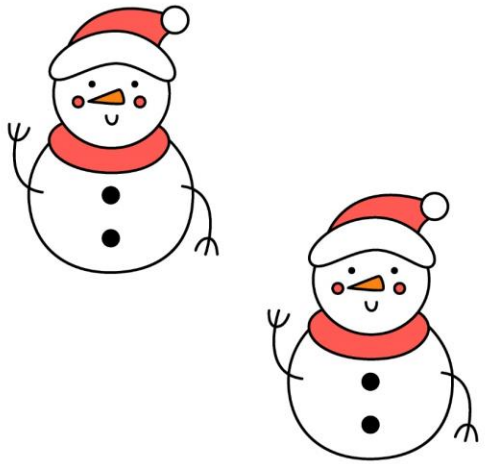

4

1

3

2

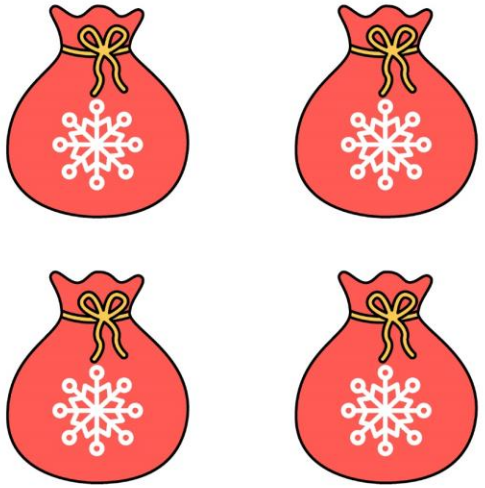

6

4

5

7

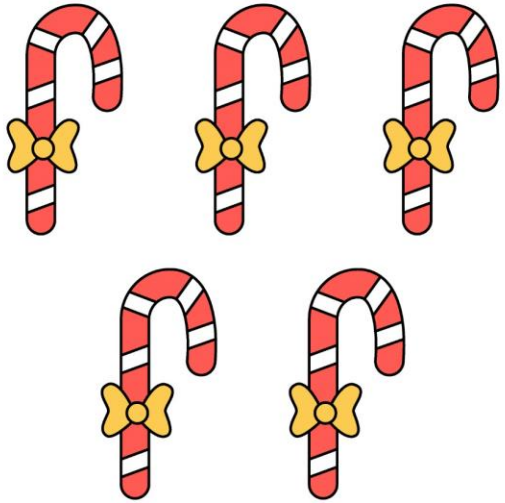

4

7

6

5

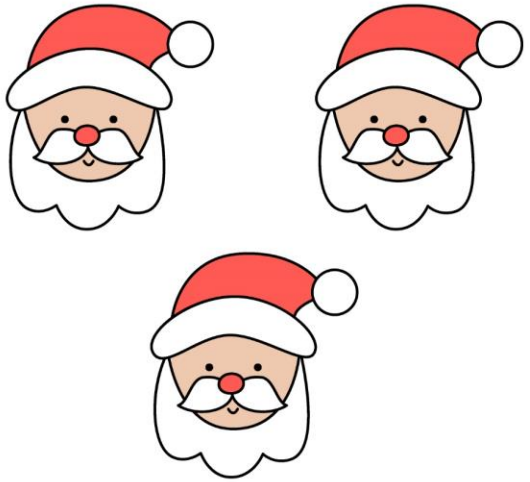

1

2

3

4

Actividades de Infantil y Primaria

Empareja:

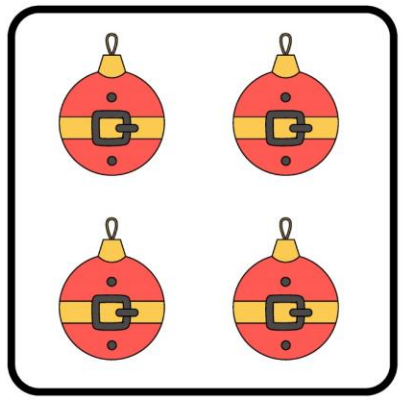

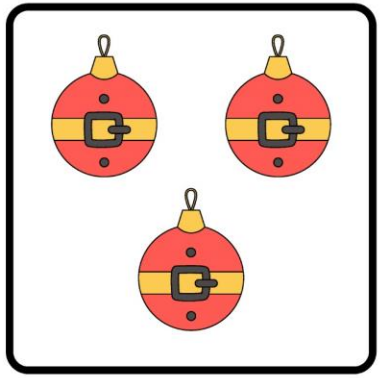

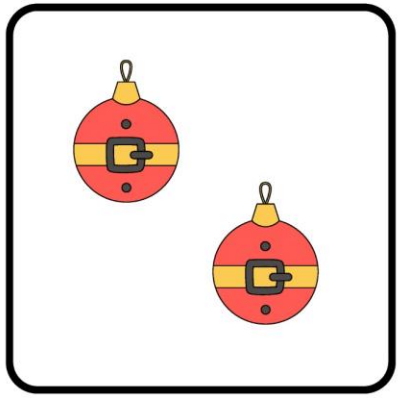

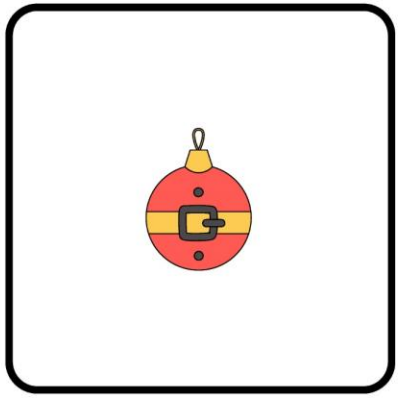

1 3 4 2

Actividades de Infantil y Primaria

¿Más, menos o igual?

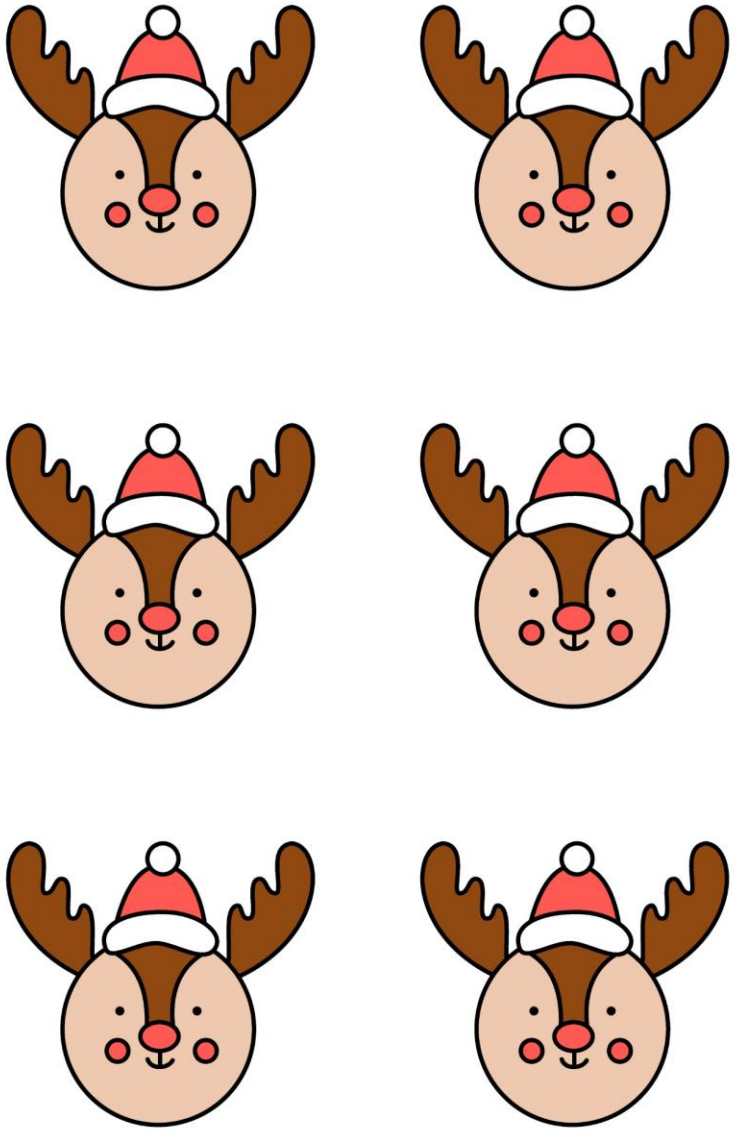

>

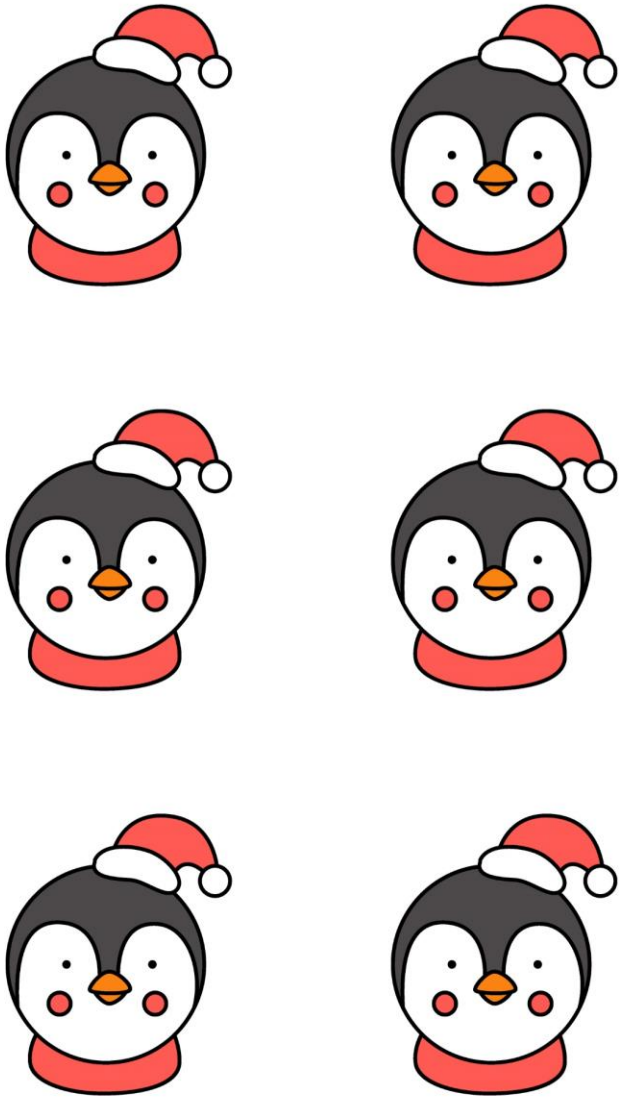

<

=

Actividades de Infantil y Primaria

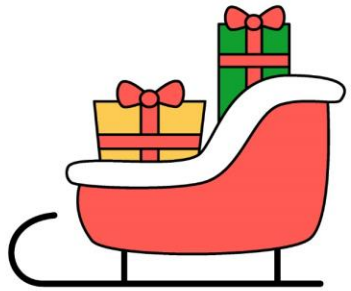

Cuenta y rodea el número correcto:

1
0
2
3

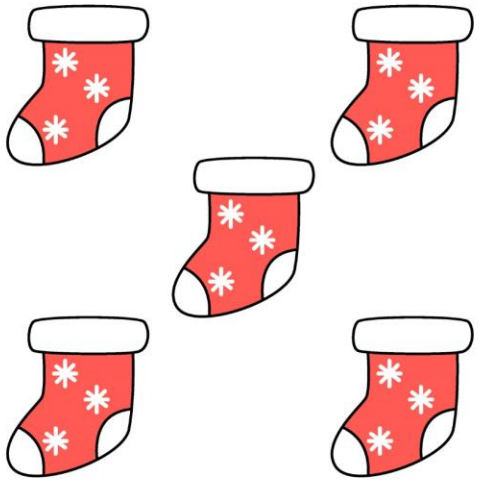

7
6
5
4

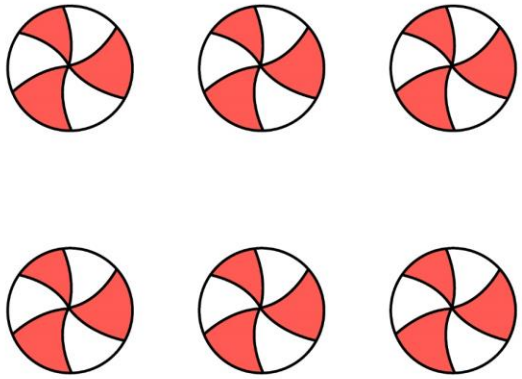

9
6
7
5

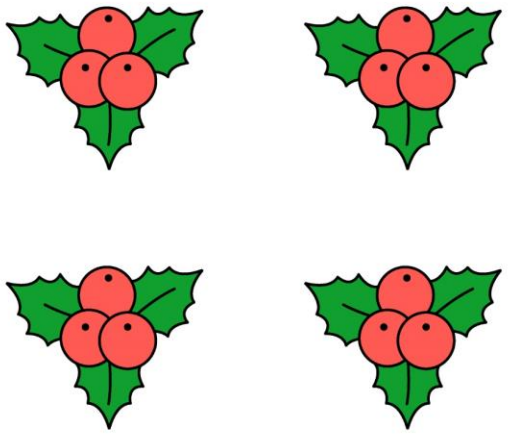

3
4
5
2

Actividades de Infantil y Primaria

Calcula:

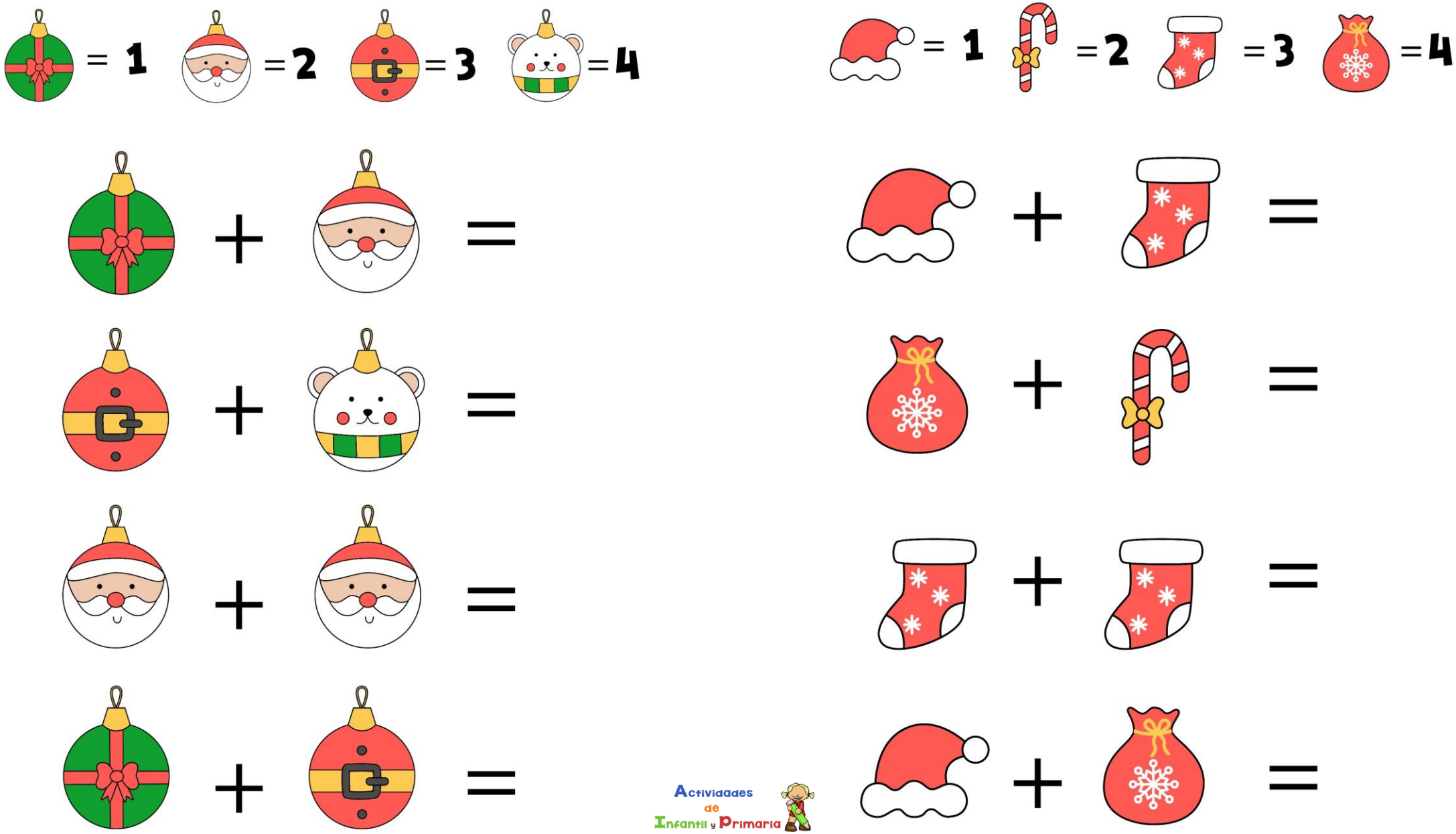

Actividades de Infantil y Primaria

¿Más, menos o igual?

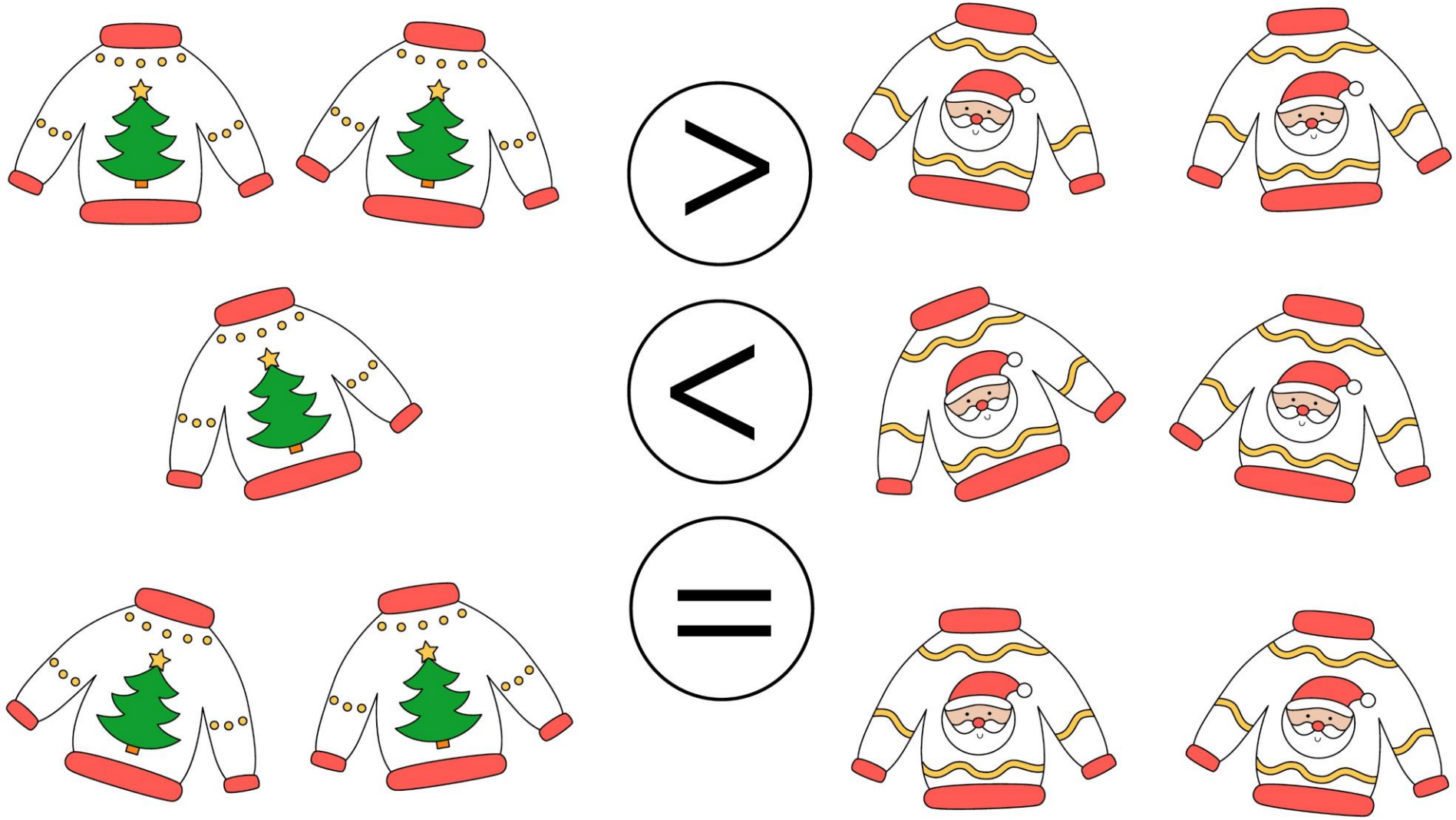

Actividades de Infantil y Primaria

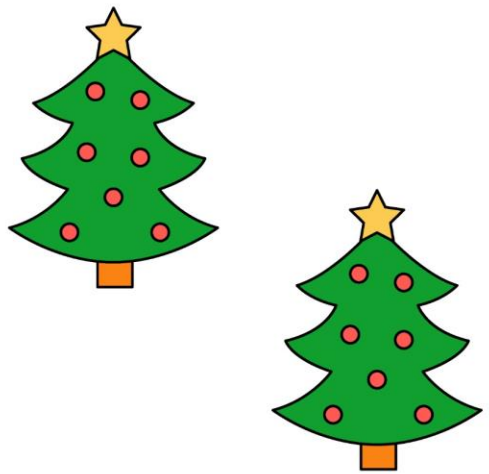

Cuenta y rodea el número correcto:

0
1
2
3

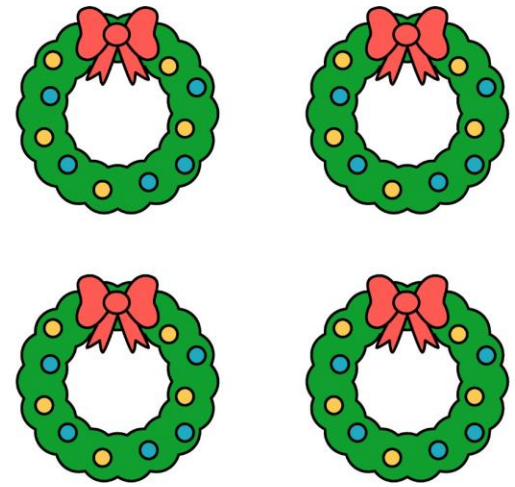

6
8
4
5

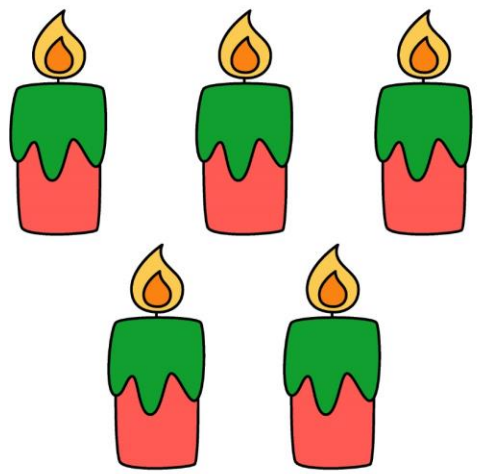

6
5
9
2

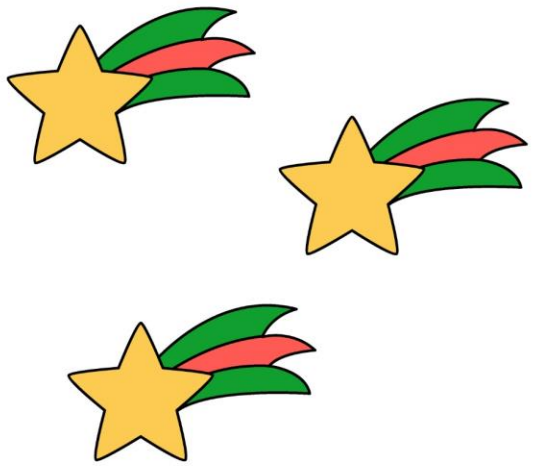

3
4
5
2

Actividades de Infantil y Primaria

¿Más, menos o igual?

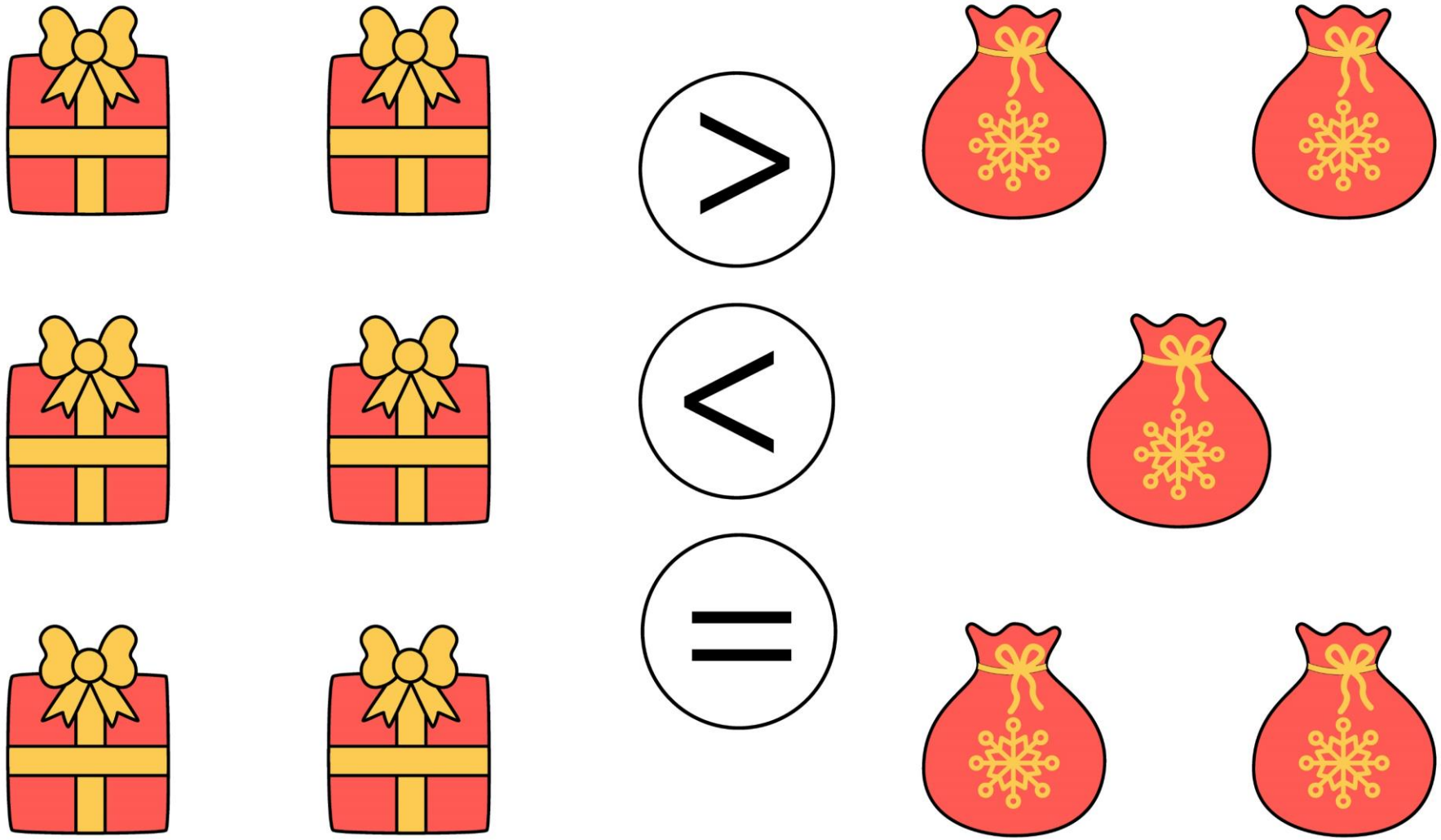

Actividades de Infantil y Primaria

Empareja:

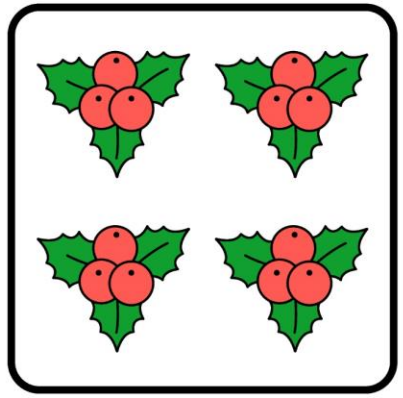

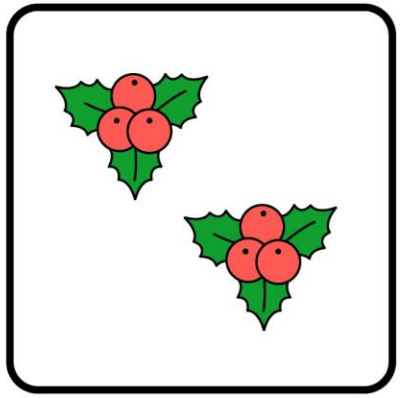

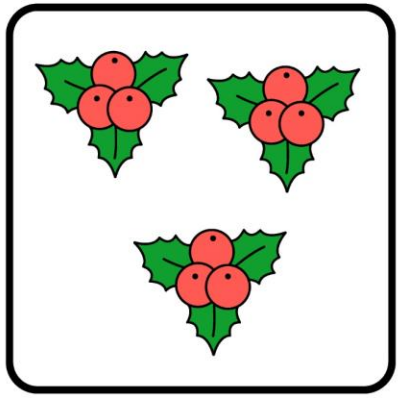

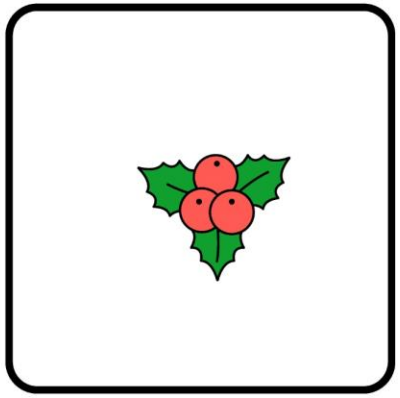

2 3 4 1

Actividades de Infantil y Primaria

Cuenta y rodea el número correcto:

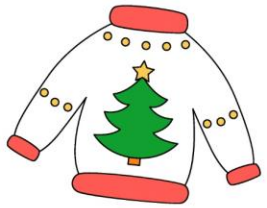

5
4
3
1

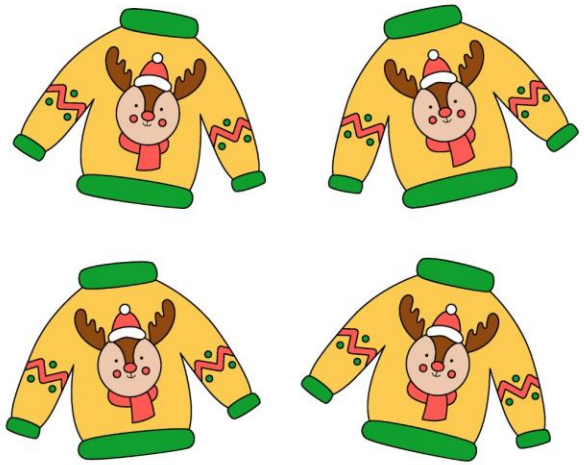

7
6
5
4

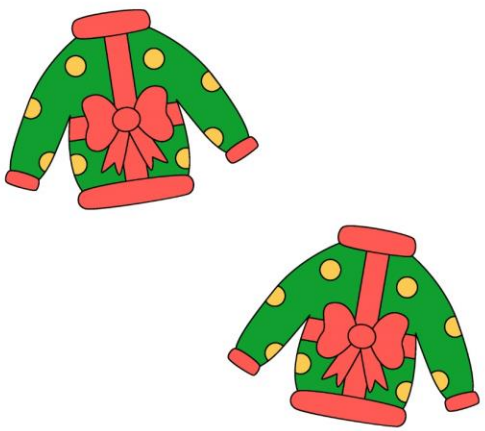

5
3
2
4

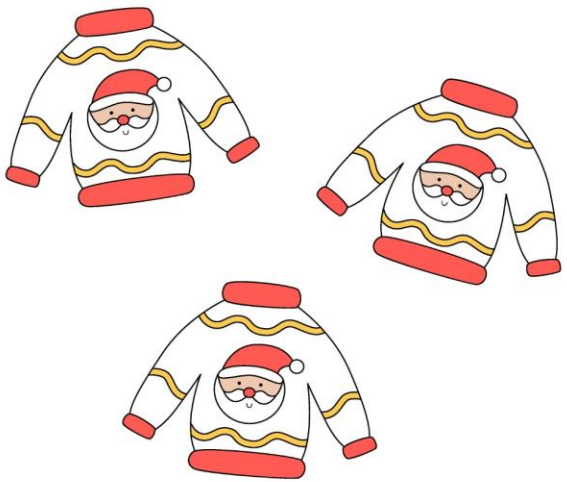

3
5
2
1

Actividades de Infantil y Primaria

Calcula:

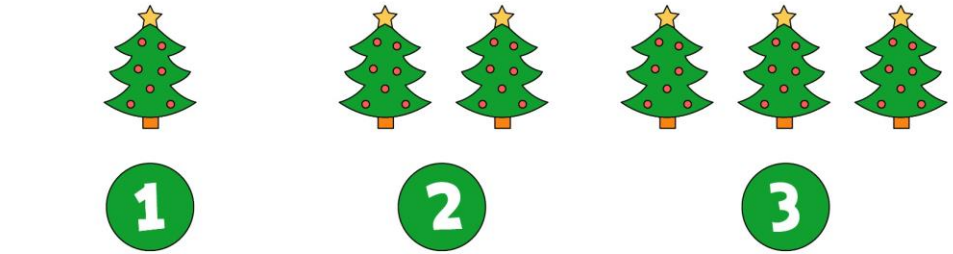

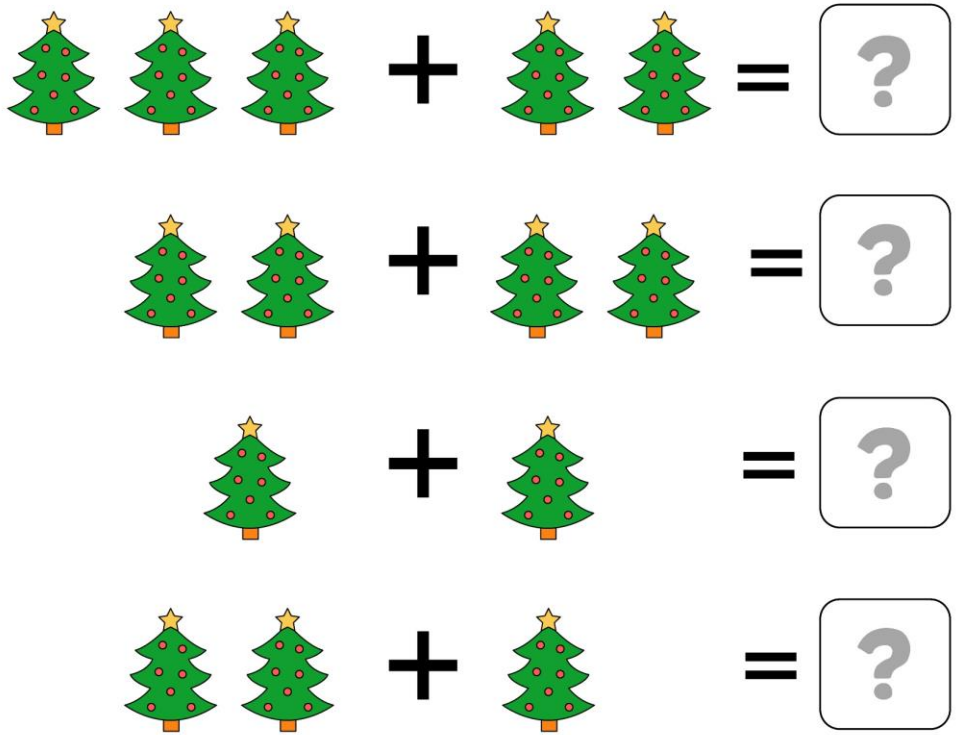

5 3 2 4

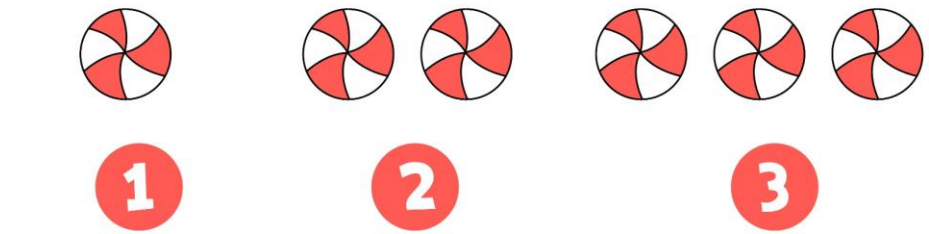

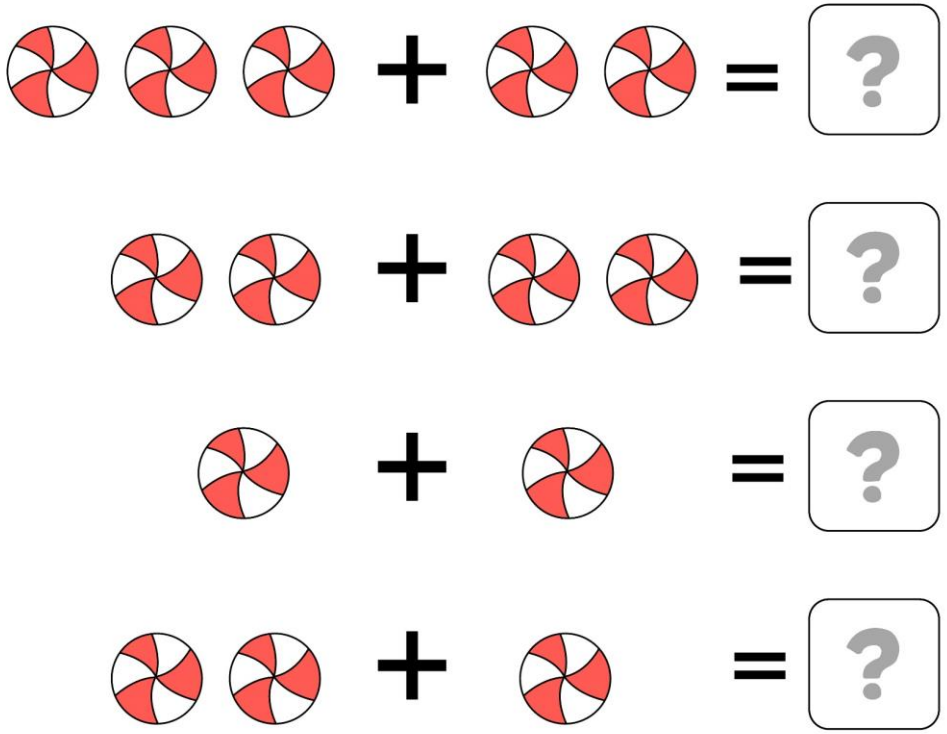

5 2 4 3

Actividades de Infantil y Primaria

Empareja:

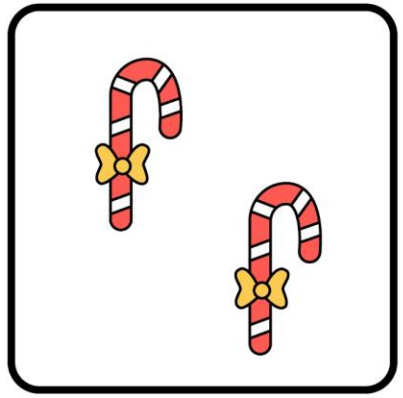

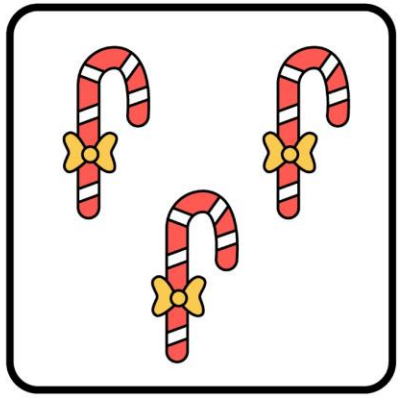

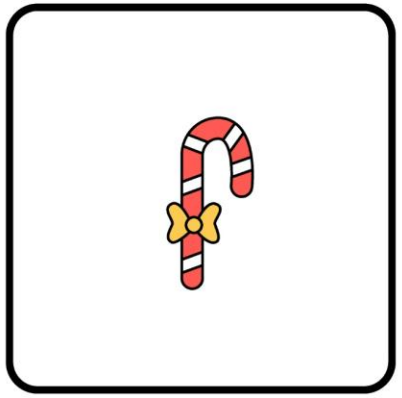

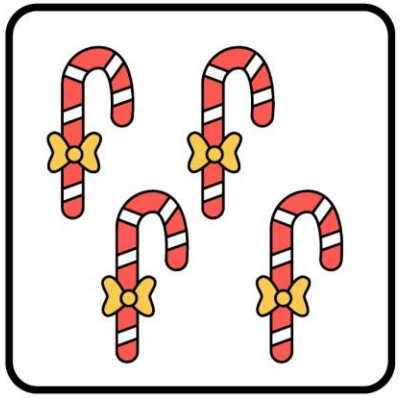

2 3 1 4

Actividades de Infantil y Primaria

Calcula:

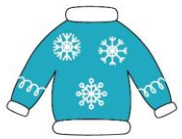 = 1 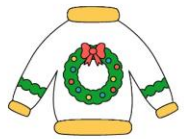 = 2 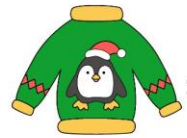 = 3

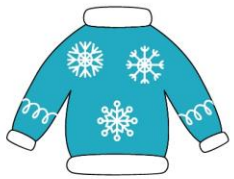 + 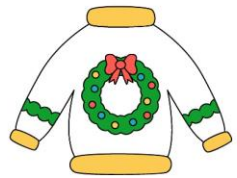 =

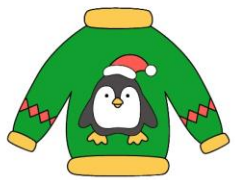 + 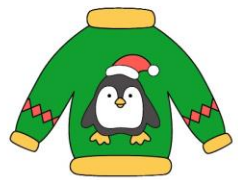 =

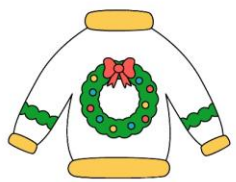 + 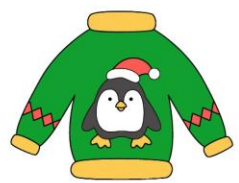 =

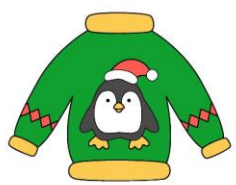 + 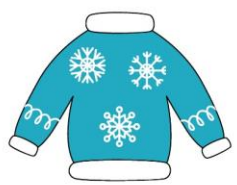 =

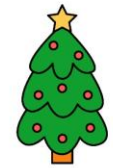 = 1 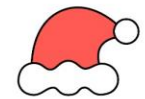 = 2 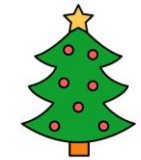 = 3 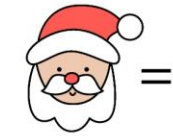 = 4

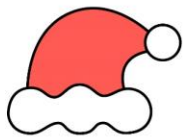 + 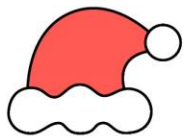 =

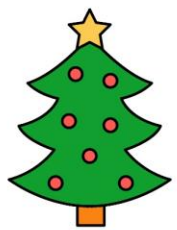 + 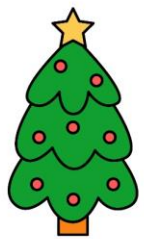 =

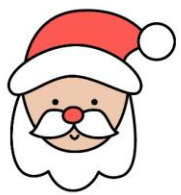 + 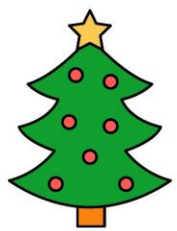 =

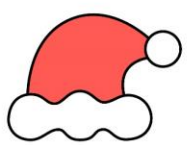 + 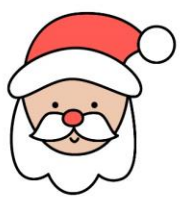 =

Actividades de Infantil y Primaria