¿Cuántos animalitos hay en cada recuadro?

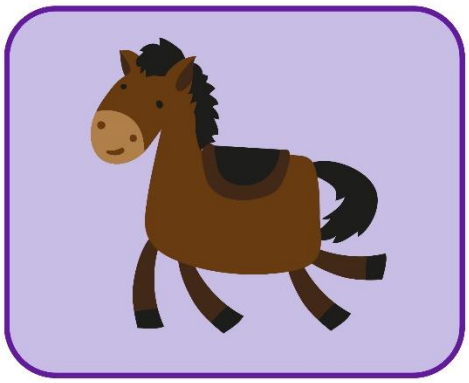

1

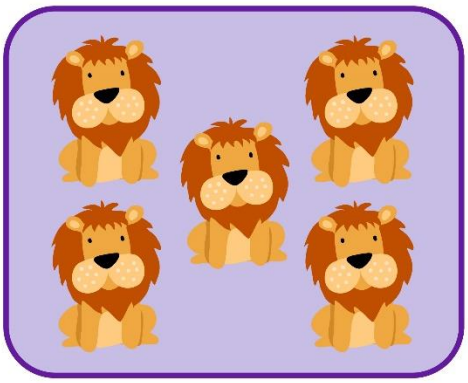

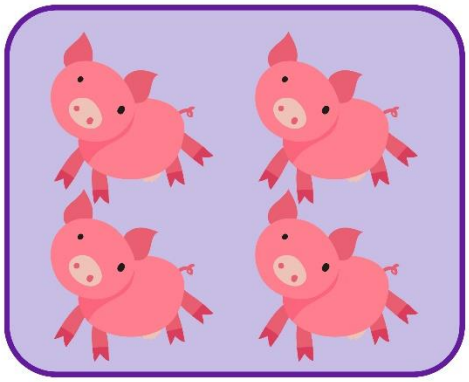

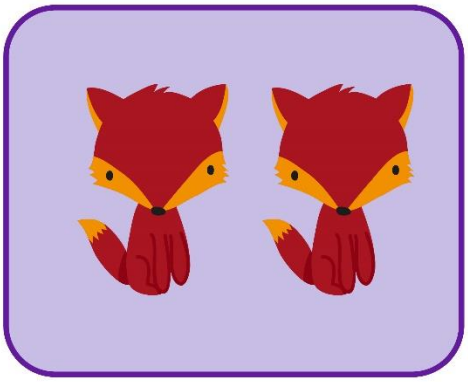

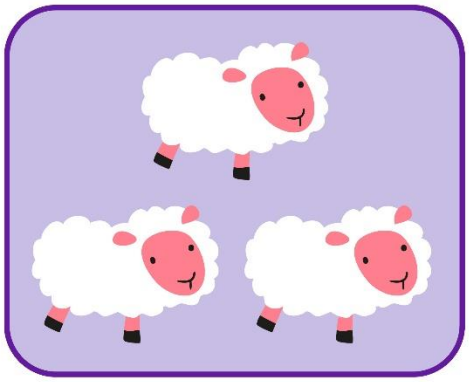

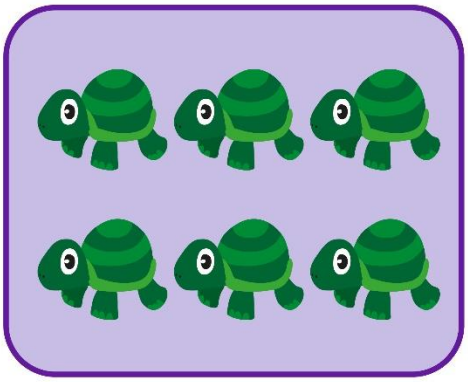

Actividades de Infantil y Primaria

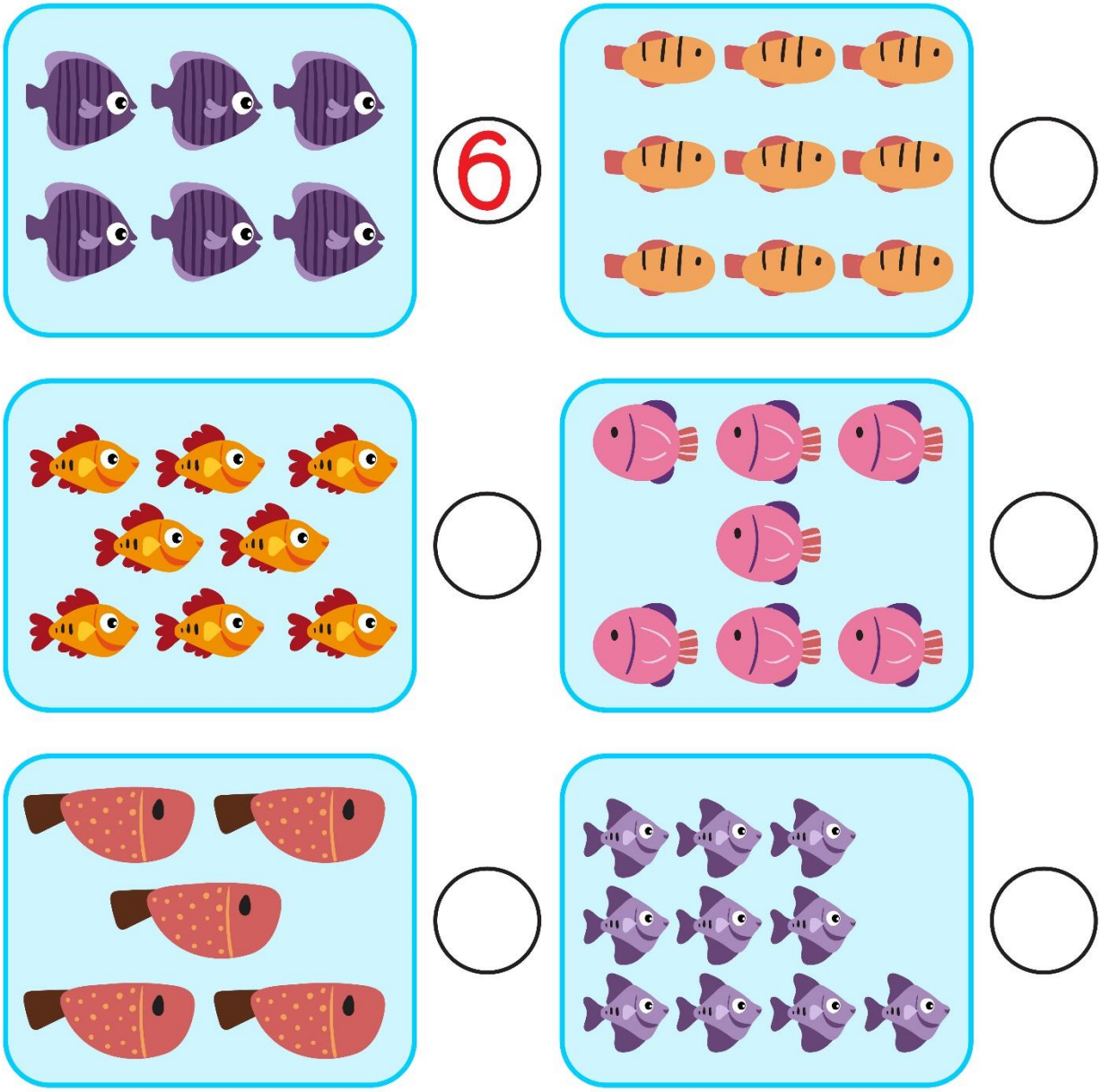

¿Cuántos animalitos hay en cada recuadro?

Actividades de Infantil y Primaria

¿Cuántos animalitos hay en cada recuadro?

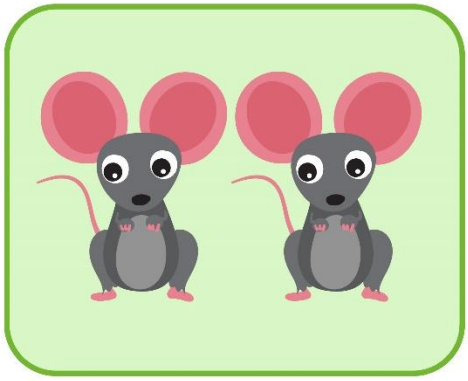

2

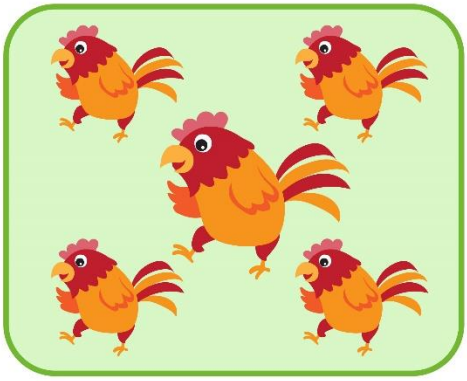

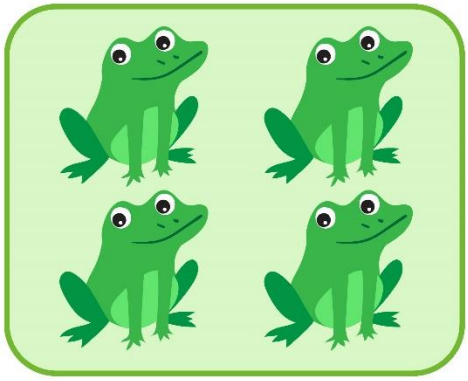

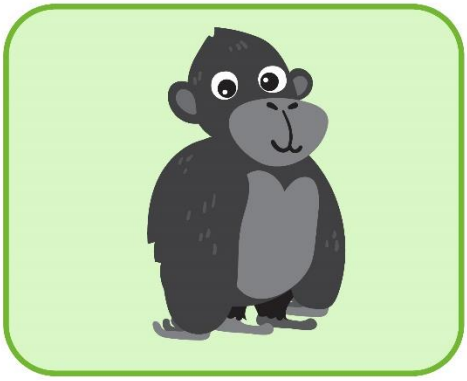

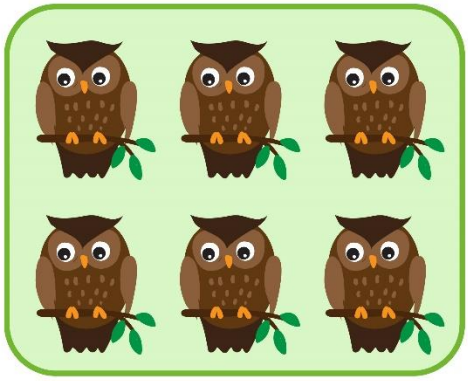

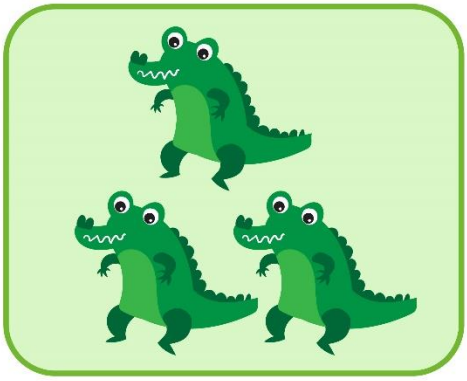

Actividades de Infantil y Primaria

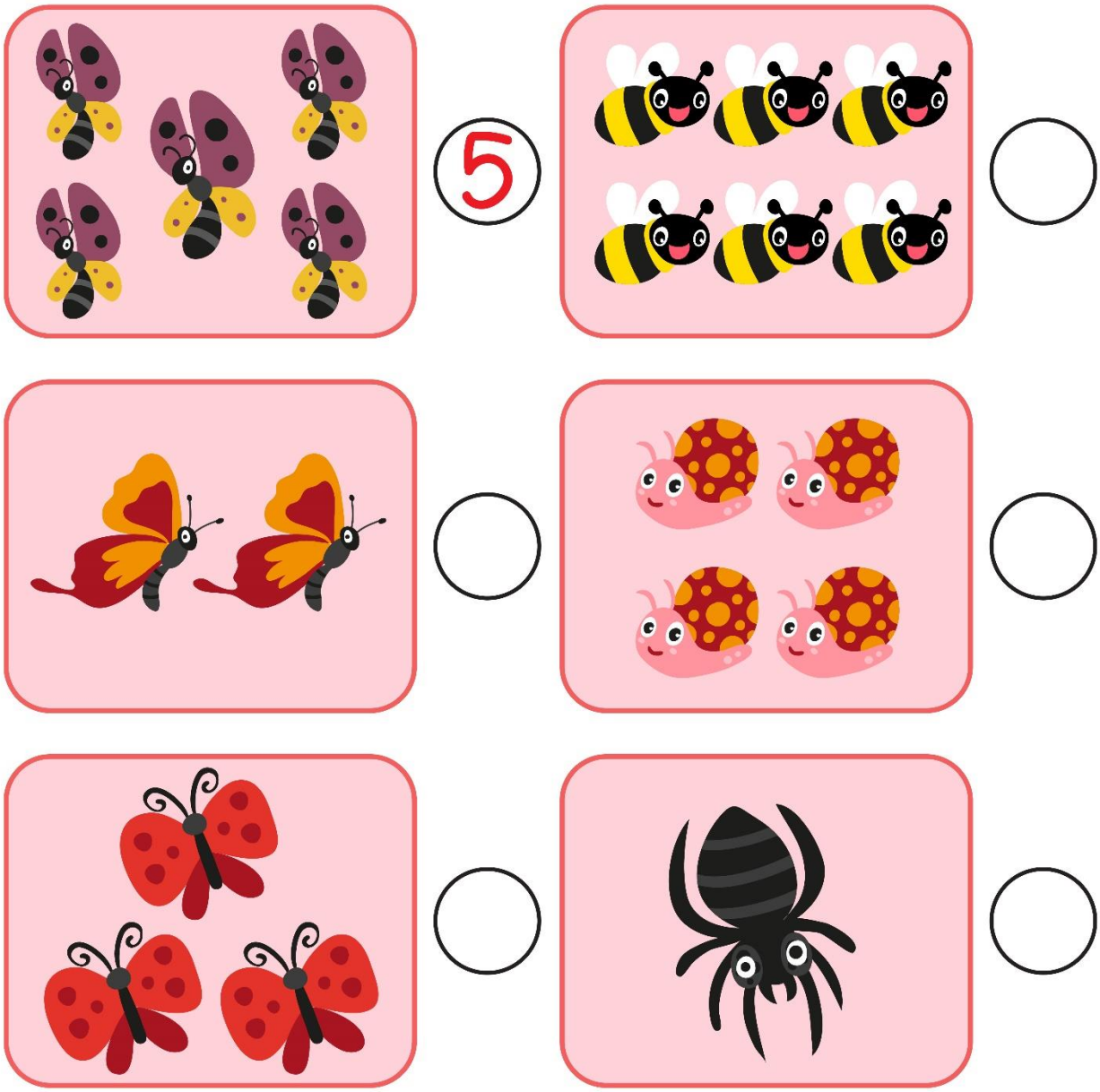

¿Cuántos animalitos hay en cada recuadro?

Actividades de Infantil y Primaria