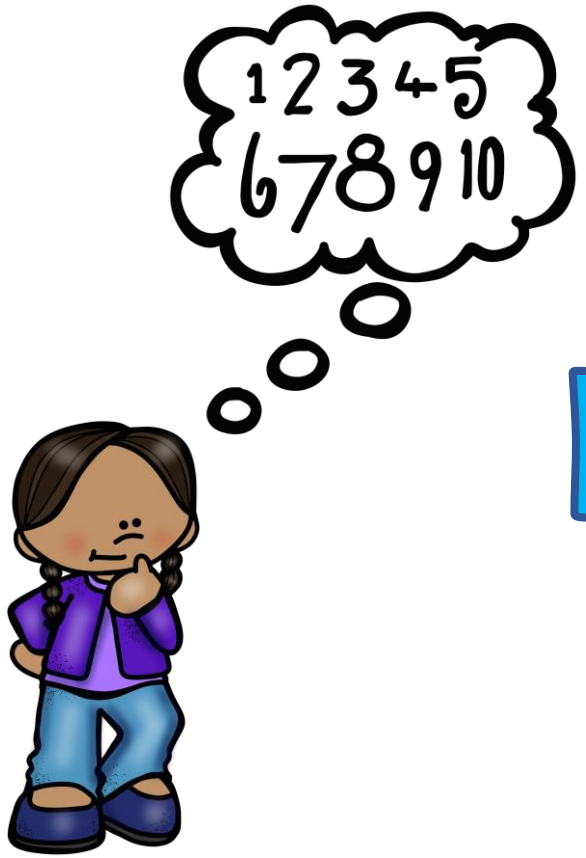

Actividades de Infantil y Primaria

FICHAS DE CONTEO

María Olivares para Actividades de Infantil y Primaria

¿Cuántos hay? Rodea el número correcto:

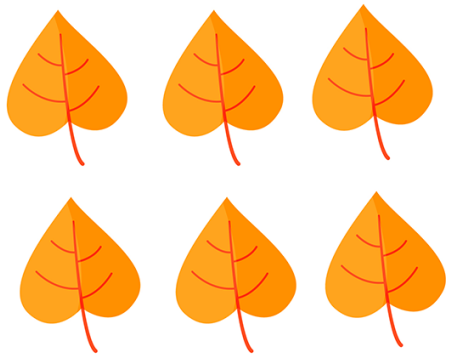

5
6
7
4

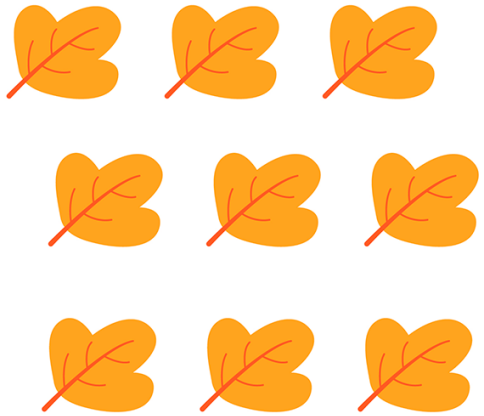

8
7
6
9

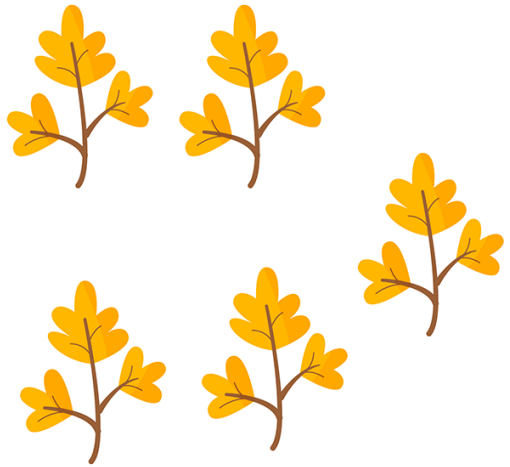

4
3
5
6

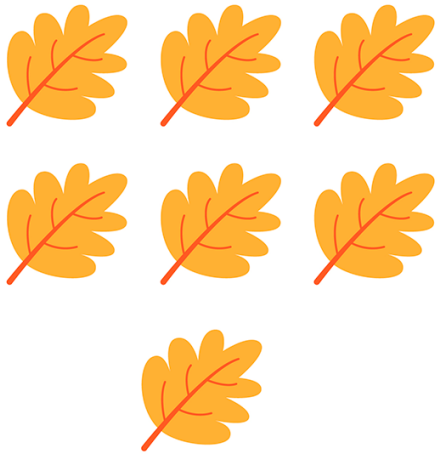

7
8
9
6

Actividades de Infantil y Primaria

¿Cuántos hay? Rodea el número correcto:

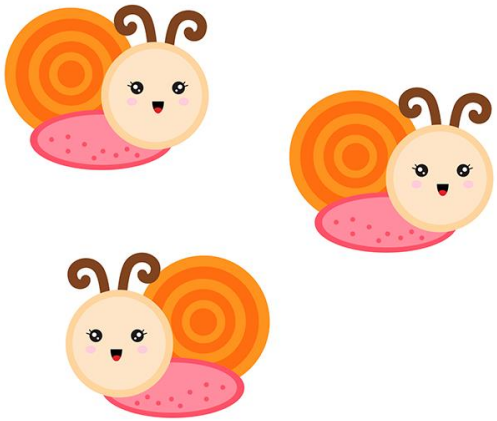

1
2
3
4

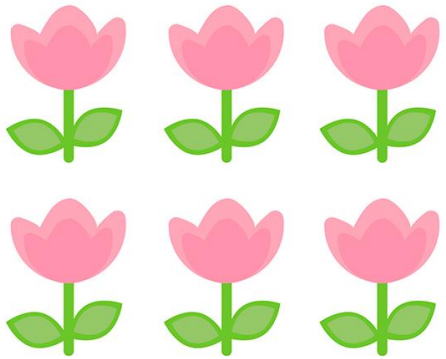

7
9
6
5

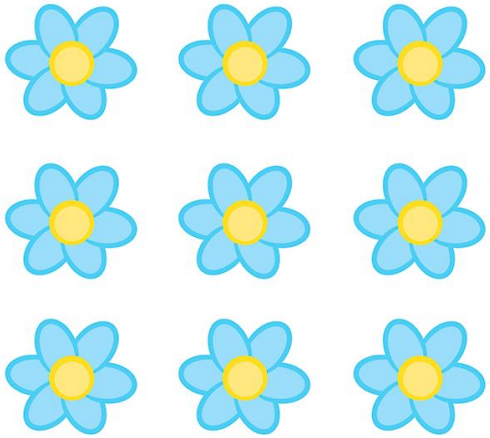

8
9
7
6

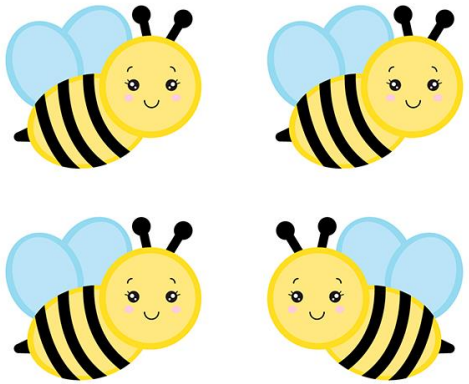

3
4
2
1

Actividades de Infantil y Primaria

¿Cuántos hay? Rodea el número correcto:

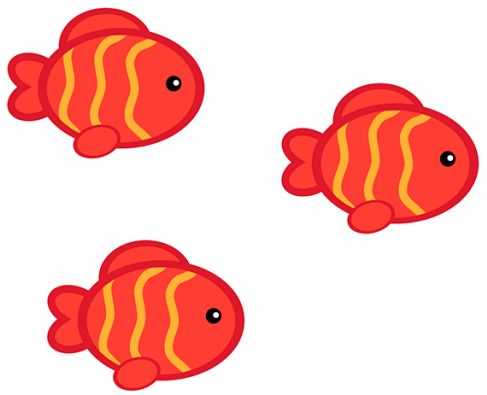

3

1

2

4

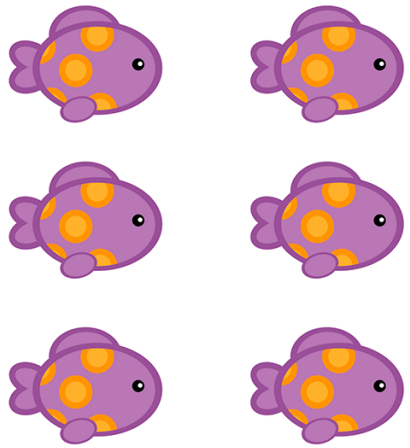

7

5

6

4

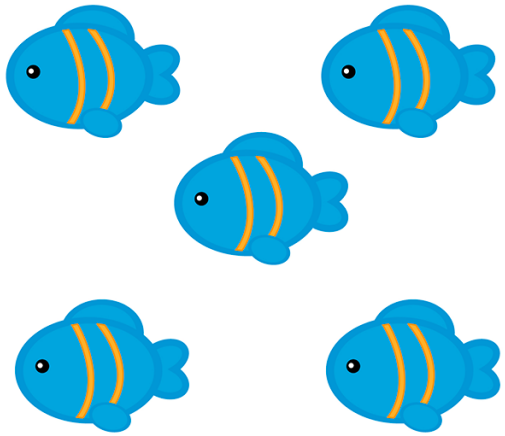

4

6

5

2

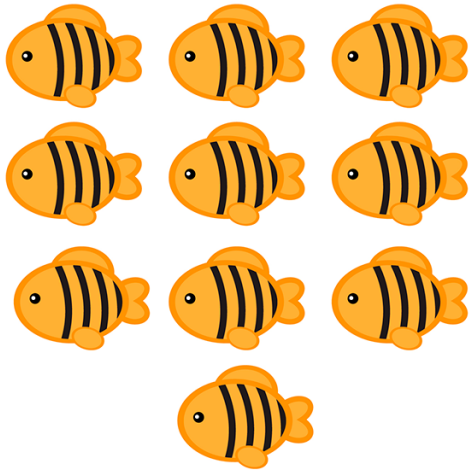

7

6

8

3

Actividades de Infantil y Primaria

¿Cuántos hay? Rodea el número correcto:

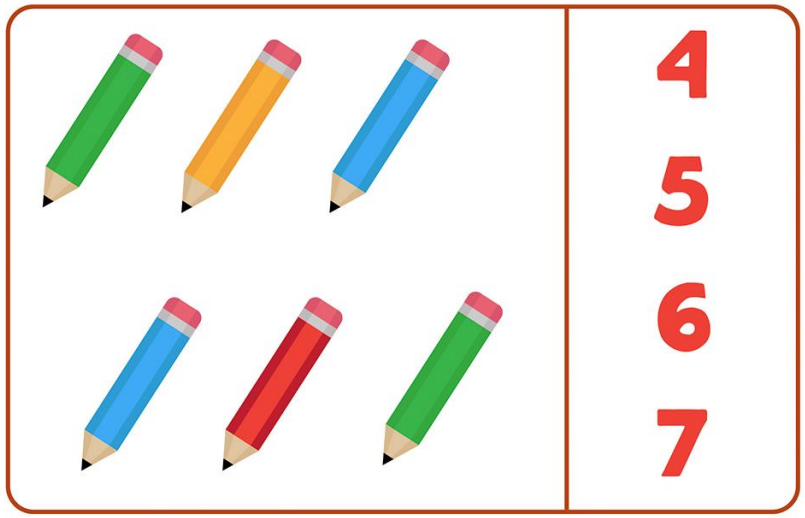

4
5
6
7

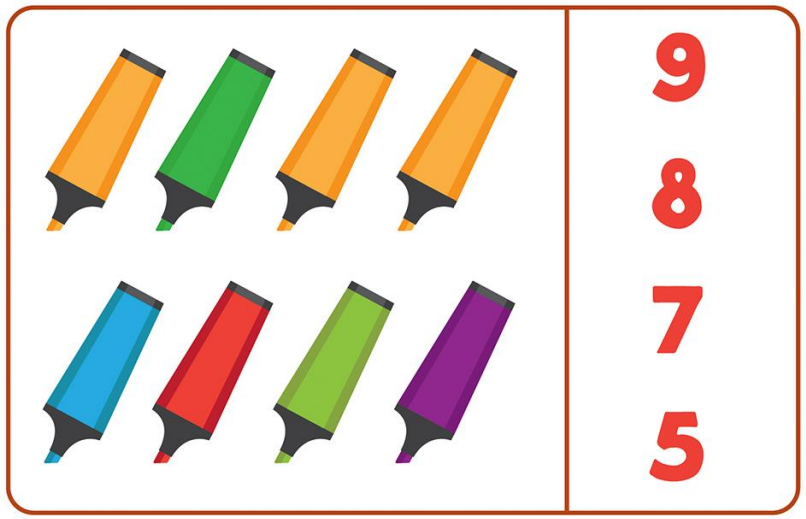

9
8
7
5

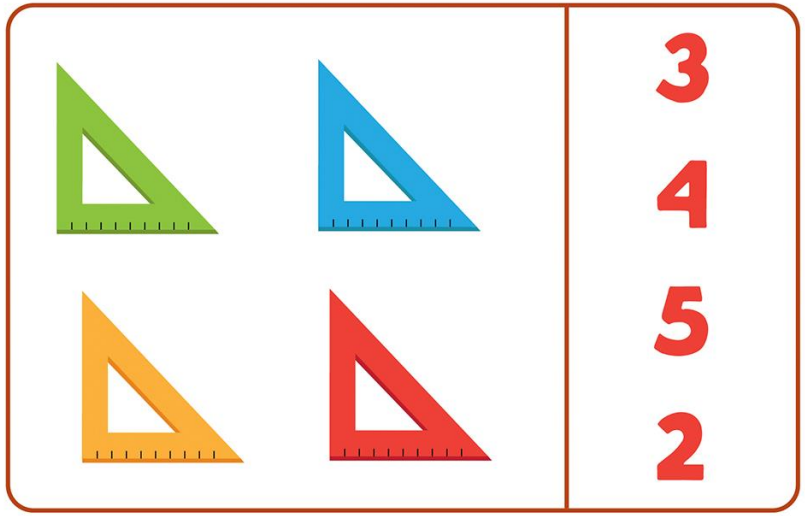

3
4
5
2

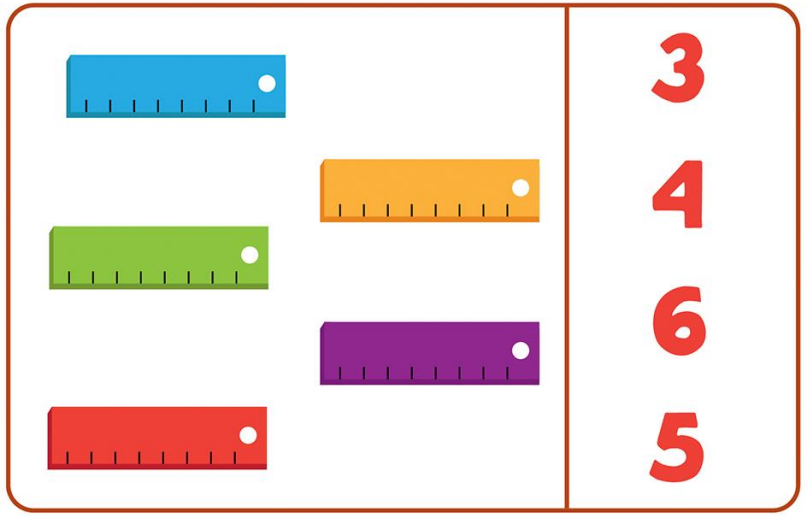

3
4
6
5

Actividades de Infantil y Primaria

¿Cuántos hay? Rodea el número correcto:

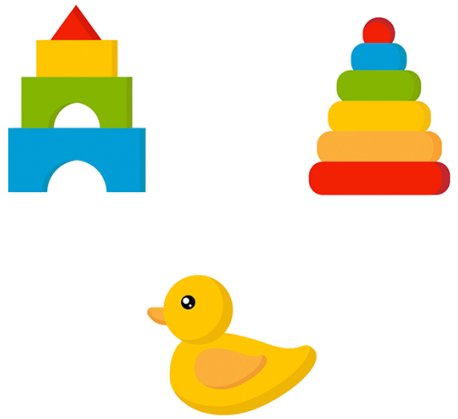

2
3
4
5

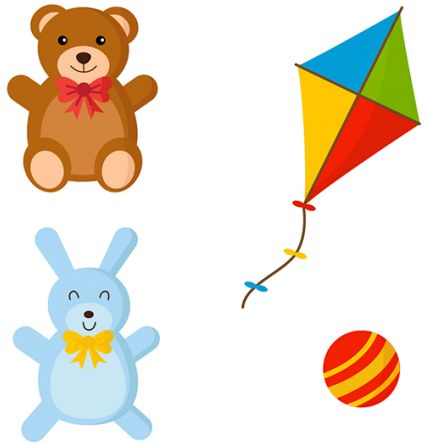

5
4
3
2

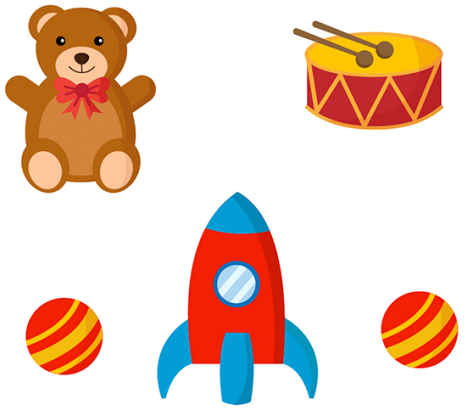

4
3
5
6

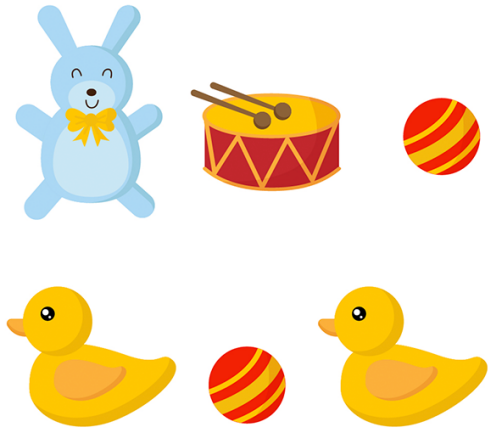

8
5
6
7

Actividades de Infantil y Primaria

¿Cuántos hay? Rodea el número correcto:

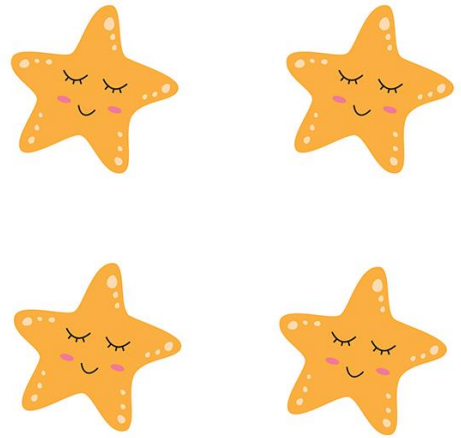

3
2
4
1

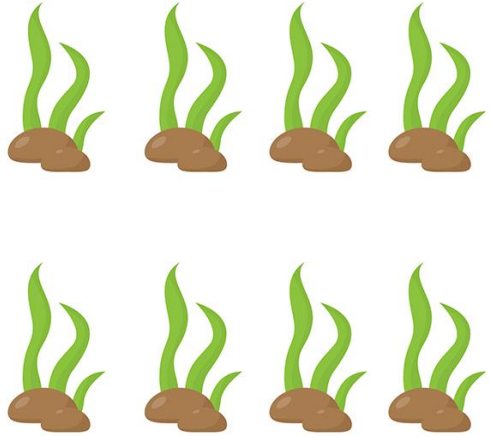

7
6
5
8

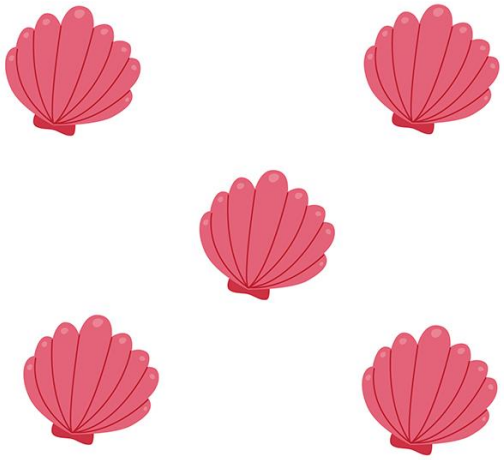

4
5
6
3

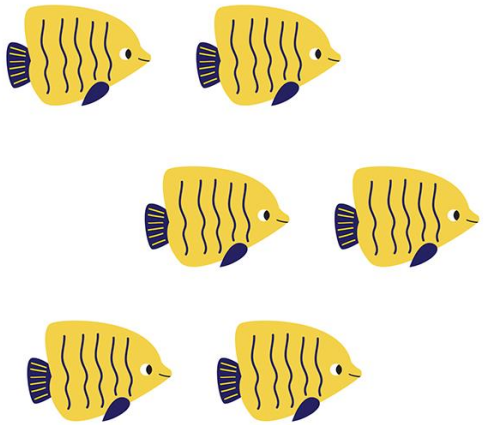

8
7
6
5

Actividades de Infantil y Primaria

¿Cuántos hay? Rodea el número correcto:

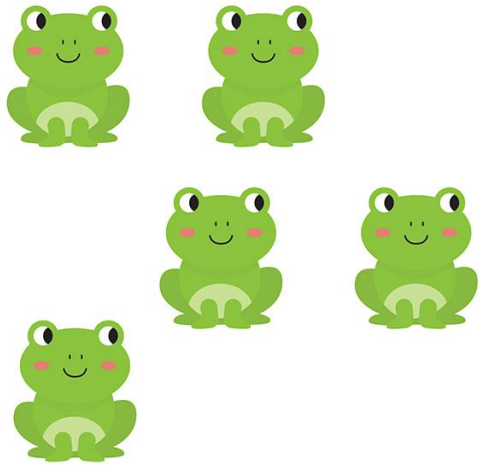

4

5

3

2

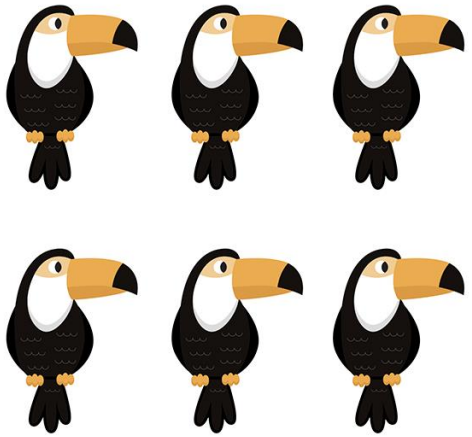

5

4

6

3

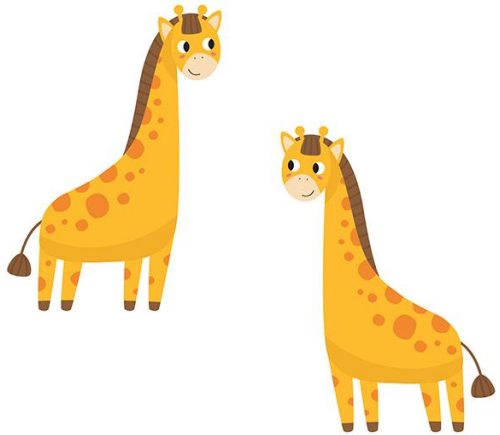

3

1

4

2

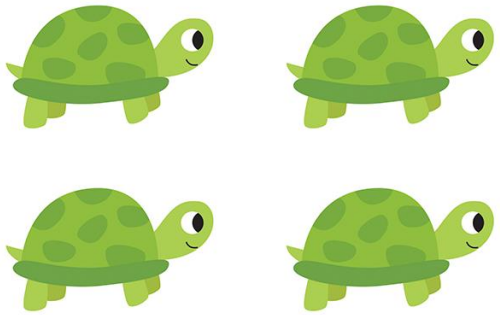

6

4

3

5

Actividades de Infantil y Primaria

¿Cuántos hay? Rodea el número correcto:

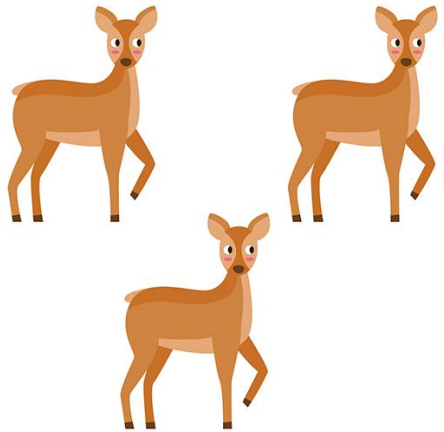

3
2
4
1

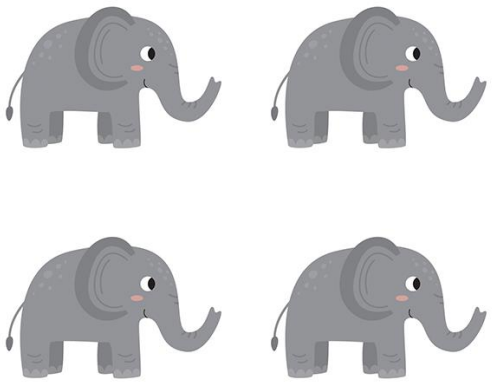

3
5
6
4

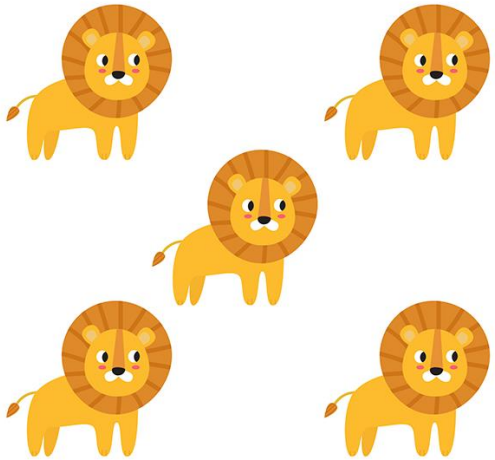

4
5
3
2

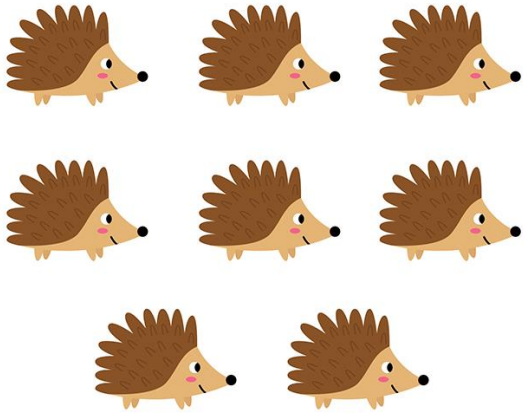

7
6
8
9

Actividades de Infantil y Primaria