Nombre : _____ Fecha: _____

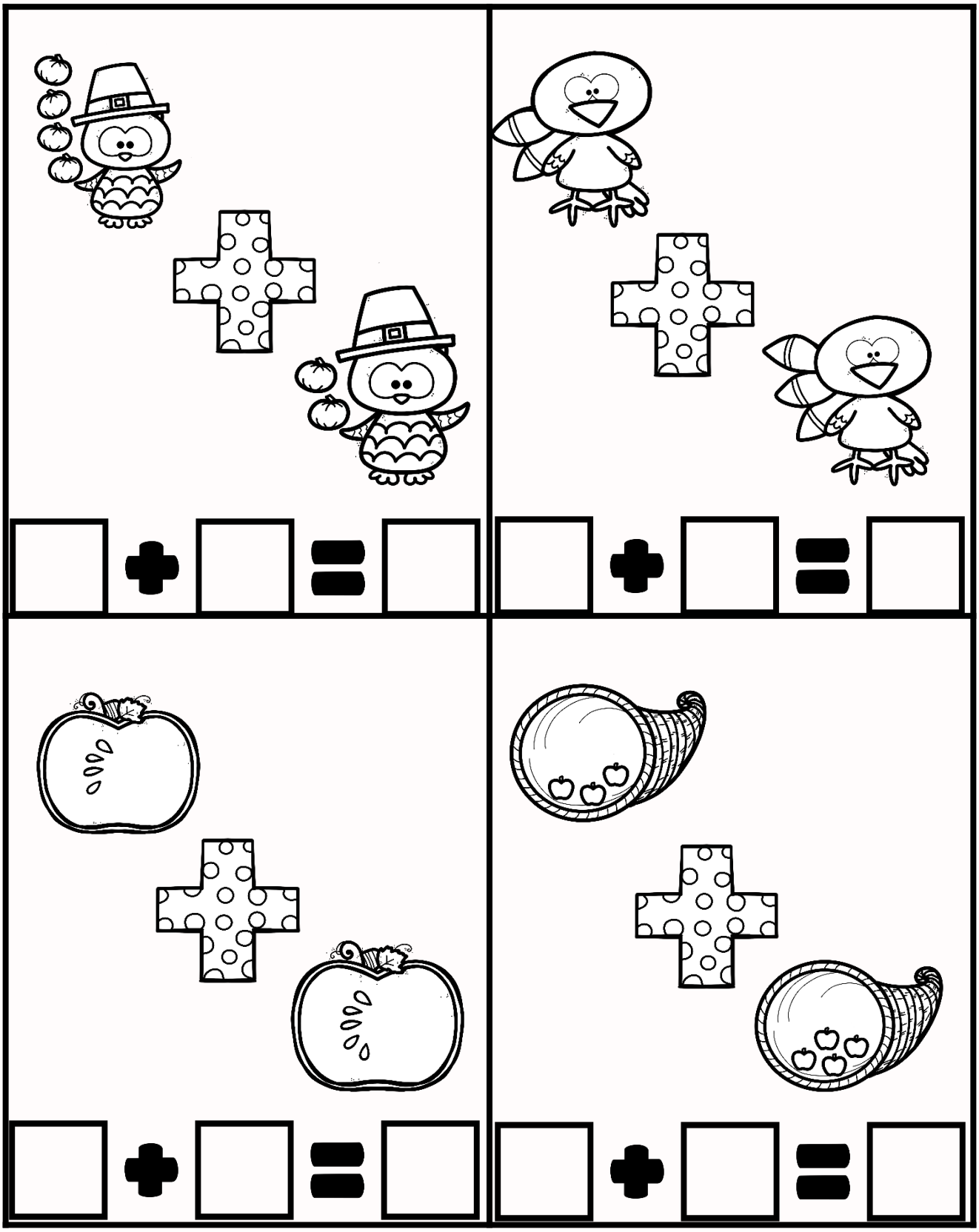

Nombre : _____ Fecha: _____

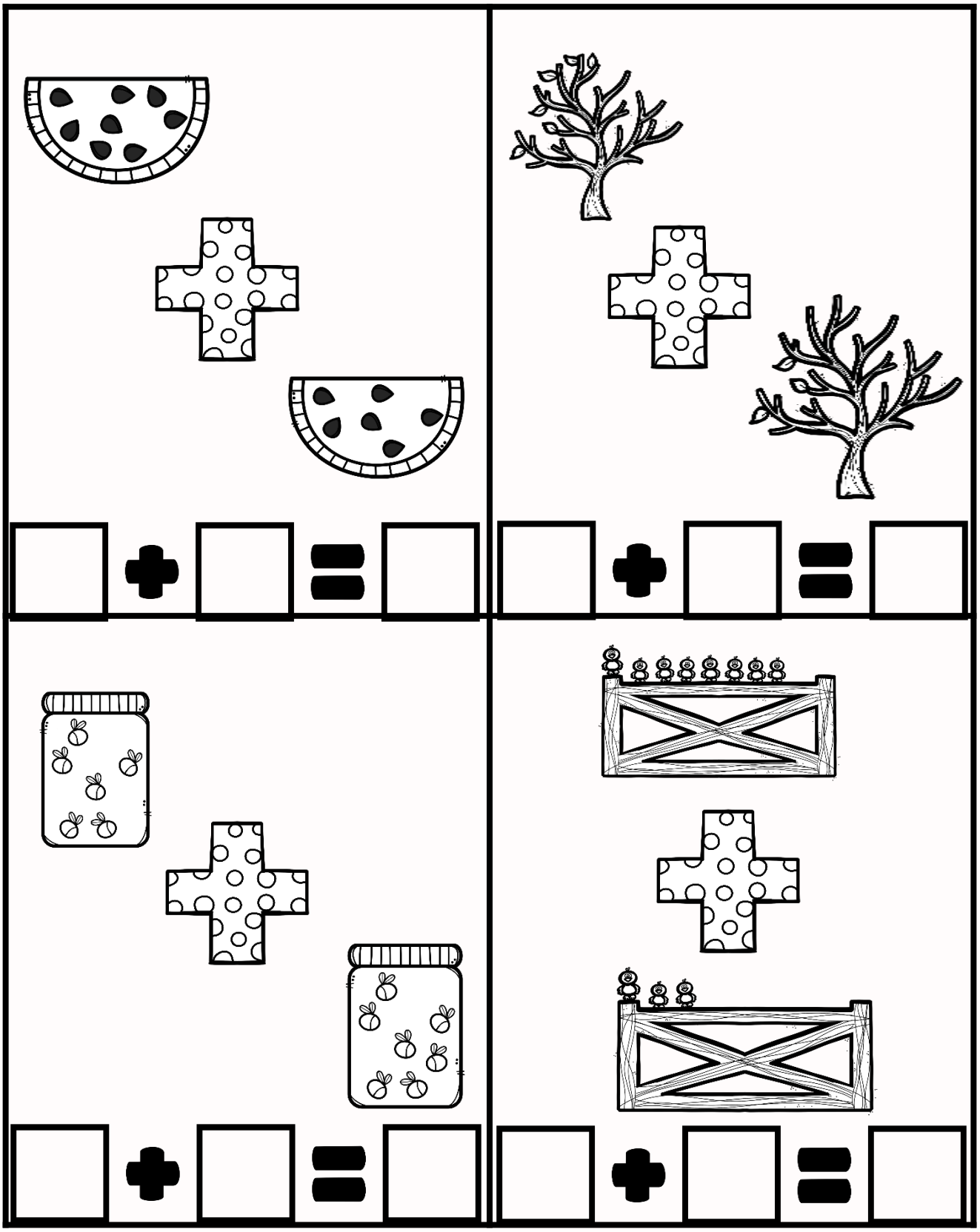

Nombre : _____ Fecha: _____

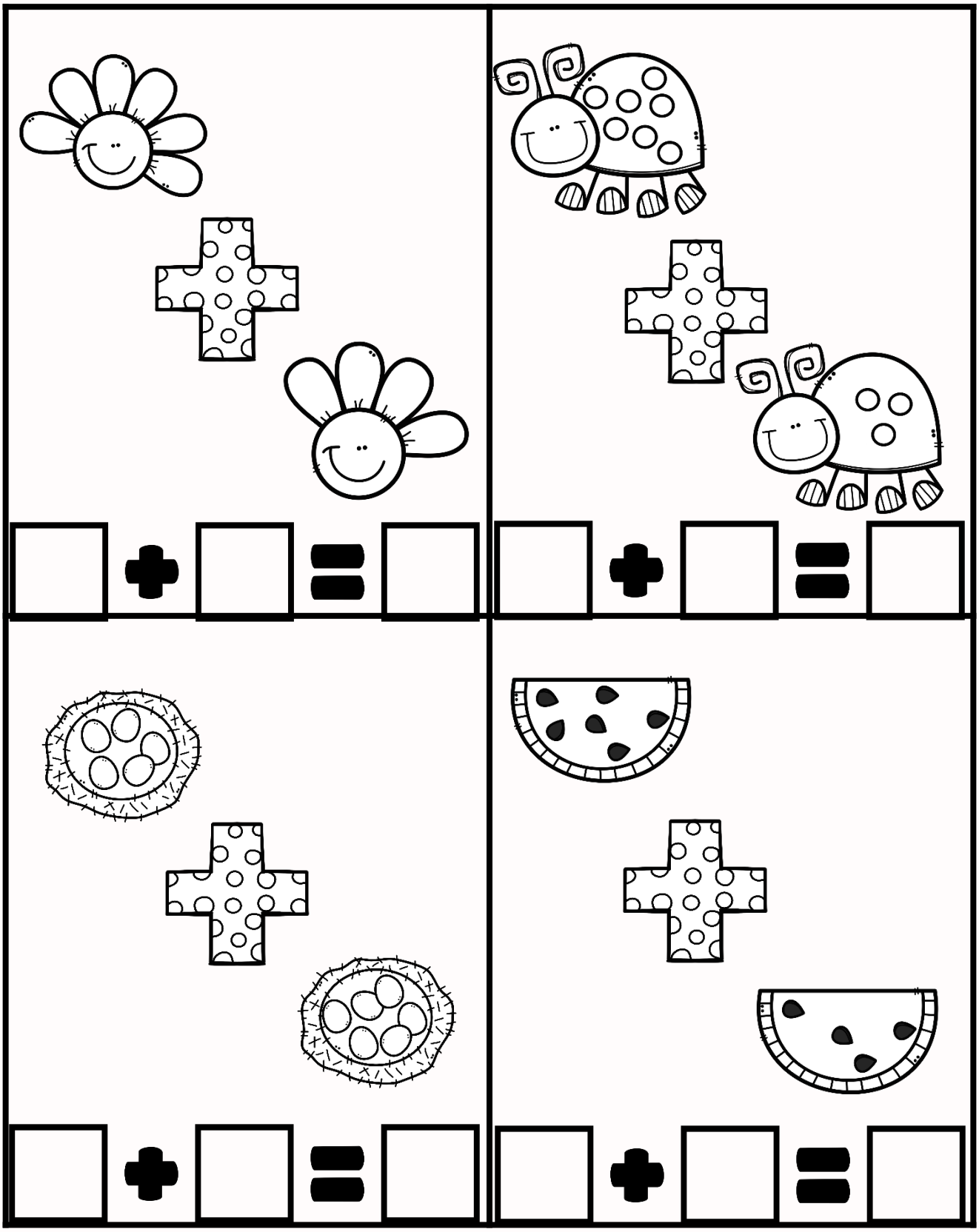

Nombre : _____ Fecha: _____

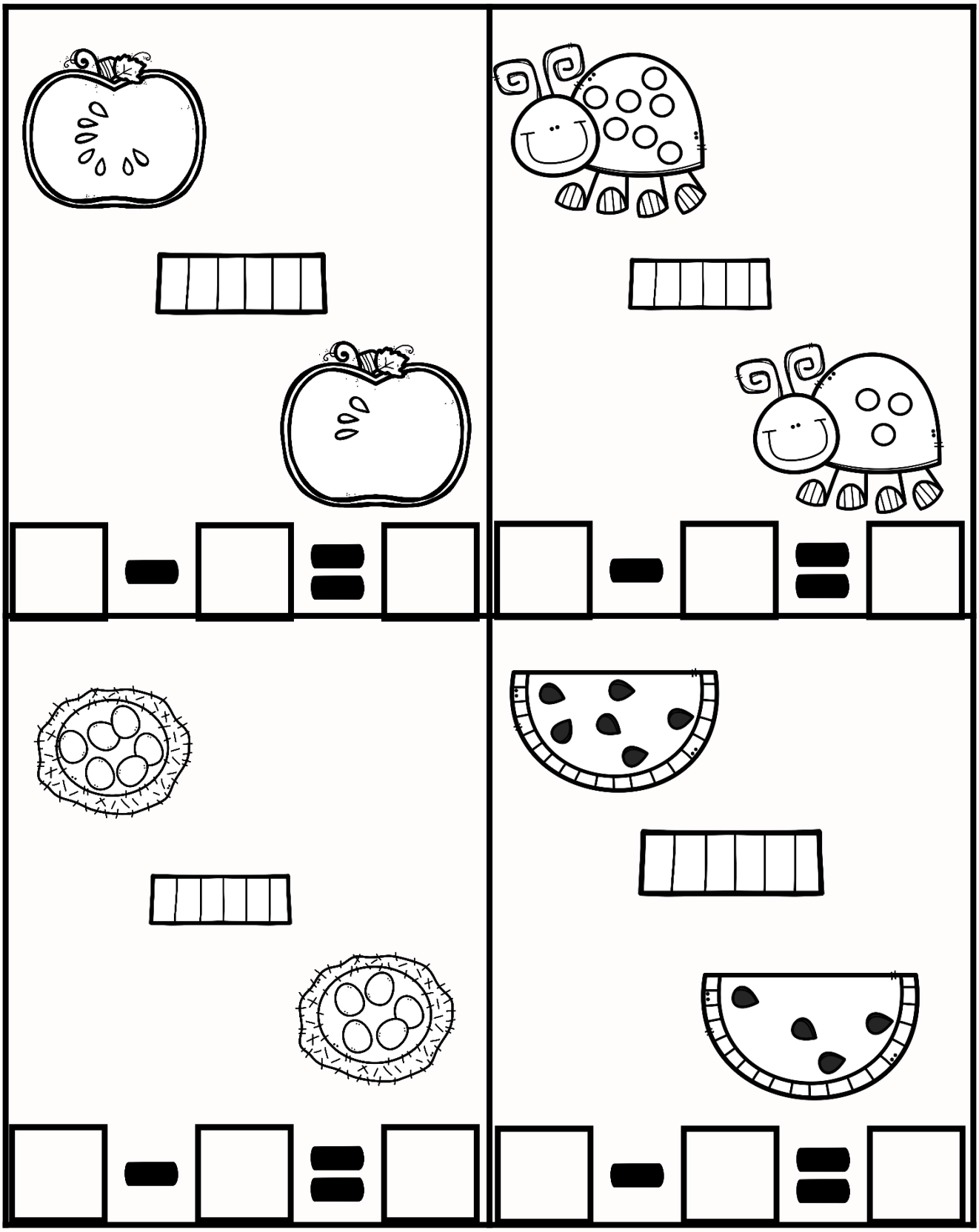

Nombre : _____ Fecha: _____

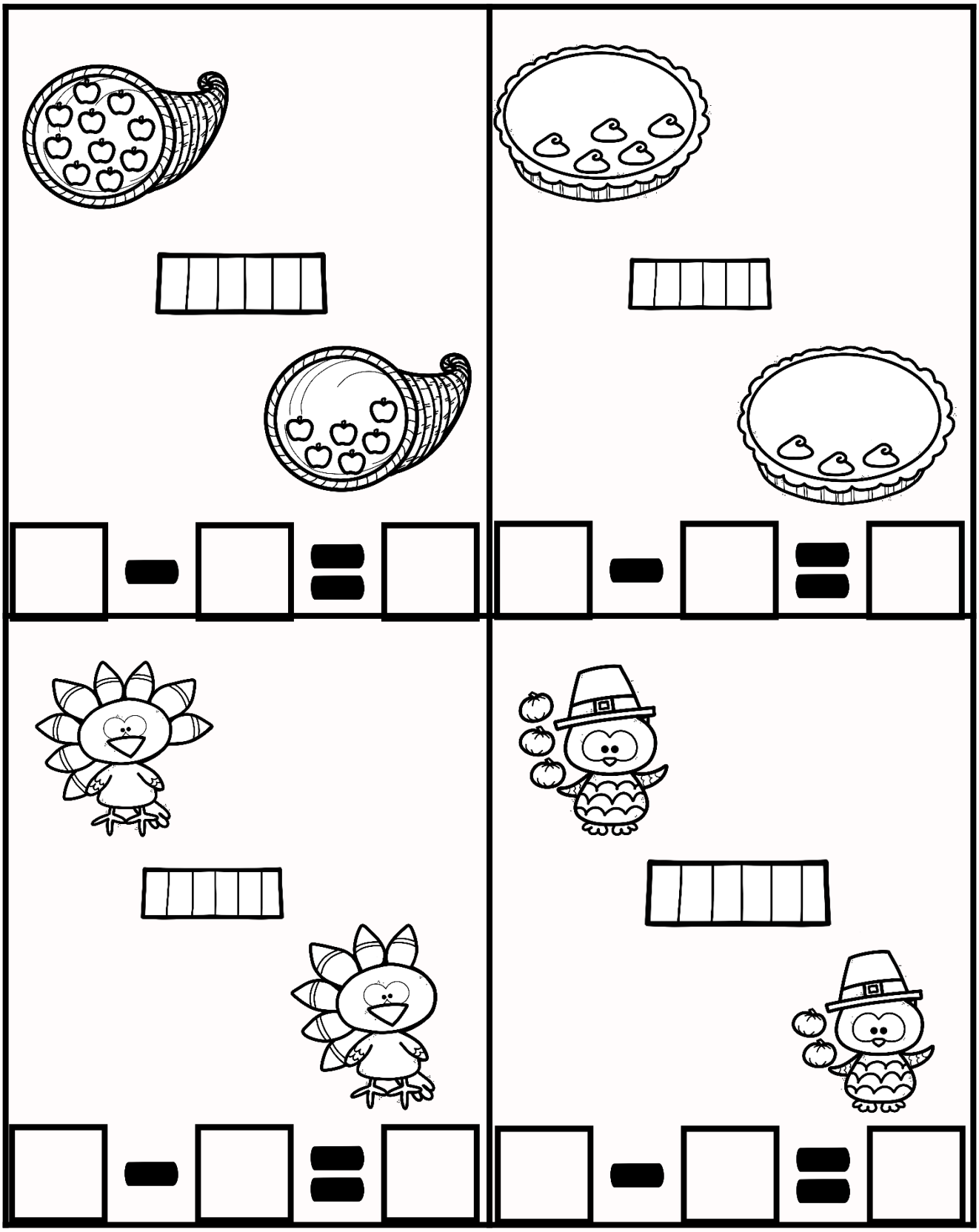

Actividades de Infantil y Primaria

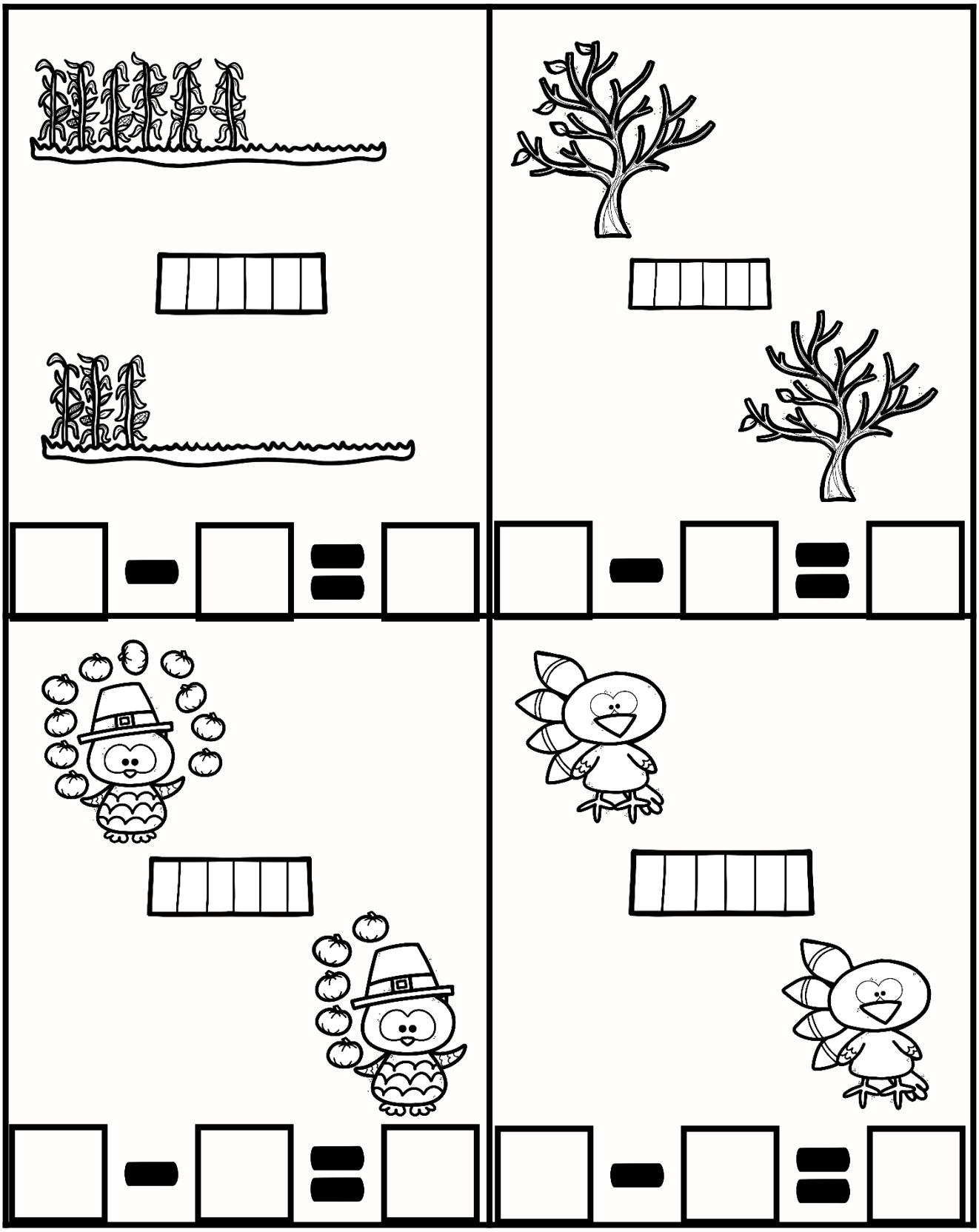

Nombre : _____ Fecha: _____