















| | | |
|---|---|--|
|  |  |  |
| 7 | 6 | 4 |

| | | |
|---|---|---|
|  |  |  |
| 10 | 8 | 9 |

| | | |
|---|---|--|
|  |  |  |
| 3 | 5 | 4 |

| | | |
|---|---|---|
|  |  |  |
| 6 | 5 | 7 |

3 + 8 = 11

A visual addition problem featuring flowers. On the left, there are 3 flowers (two blue, one purple). In the middle, a large green plus sign. On the right, there are 8 flowers (two pink, two light pink, two dark pink). Below the flowers are three purple boxes containing the numbers 3, 10, and 11.

7 + 1 = 8

A visual addition problem featuring Easter eggs. On the left, there are 7 eggs (two yellow, one blue, two pink). In the middle, a large green plus sign. On the right, there are 1 egg (purple). Below the eggs are three purple boxes containing the numbers 7, 6, and 8.

Actividades de Infantil y Primaria

8 + 1 = 9

A visual addition problem featuring clothes. On the left, there are 8 items (two yellow dresses, two red dresses, one plaid shirt). In the middle, a large green plus sign. On the right, there are 1 item (blue t-shirt with a rabbit). Below the clothes are three purple boxes containing the numbers 8, 9, and 6.

4 + 3 = 7




A visual addition problem featuring bees and kites. On the left, there are 4 bees. In the middle, a large green plus sign. On the right, there are 3 kites. Below the items are three purple boxes containing the numbers 8, 5, and 7.




6 + 3 = 4




8 + 9 = 4

6 + 9 = 4




2 + 3 = 4

| | | |
|---|---|--|
|  |  |  |
| 15 | 12 | 11 |

| | | |
|---|---|---|
|  |  |  |
| 14 | 10 | 12 |

| | | |
|---|---|--|
|  |  |  |
| 15 | 13 | 16 |

Actividades
de
Infantil y Primaria 

| | | |
|---|---|---|
|  |  |  |
| 12 | 13 | 14 |

2 + 5 = 4

This problem shows two rabbits (one blue, one pink) and five flowers (two pink, three purple) with a plus sign between them. Below are three yellow boxes containing the numbers 2, 5, and 4.

5 + 3 = 4




This problem shows three baskets of flowers and one large pink flower with a plus sign between them. Below are three yellow boxes containing the numbers 5, 3, and 4.




8 + 9 = 6

This problem shows two green birds and four purple birds with a plus sign between them. Below are three yellow boxes containing the numbers 8, 9, and 6.




2 + 3 = 4




This problem shows two colorful butterflies and one tree with flowers with a plus sign between them. Below are three yellow boxes containing the numbers 2, 3, and 4.

| | | |
|---|---|--|
|  |  |  |
| 6 | 5 | 8 |

| | | |
|---|---|---|
|  |  |  |
| 6 | 3 | 4 |

Actividades de Infantil y Primaria 

| | | |
|---|---|--|
|  |  |  |
| 10 | 11 | 12 |

| | | |
|---|---|---|
|  |  |  |
| 12 | 13 | 11 |