Nombre: _____

Fecha: _____

Cuenta y escribe el número que falta para obtener 7

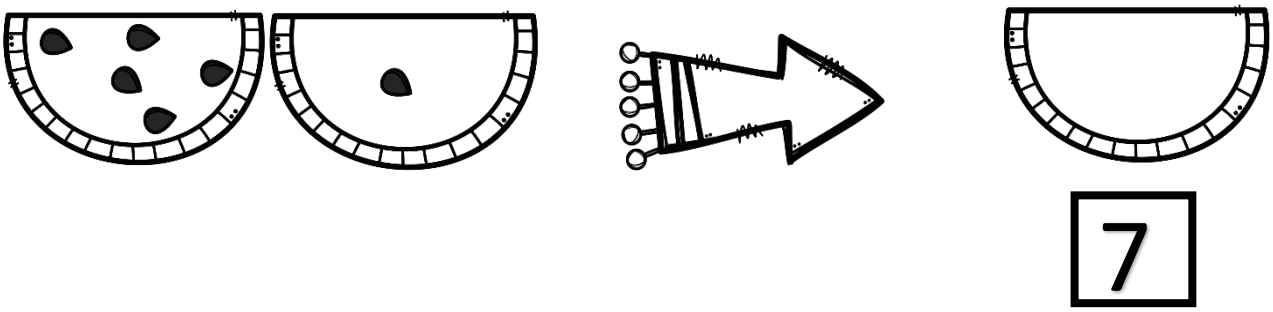

7

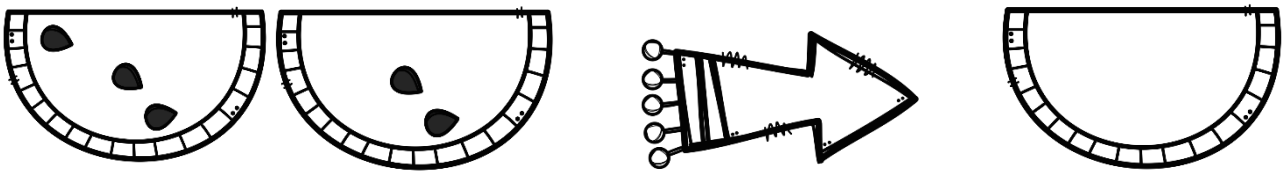

7

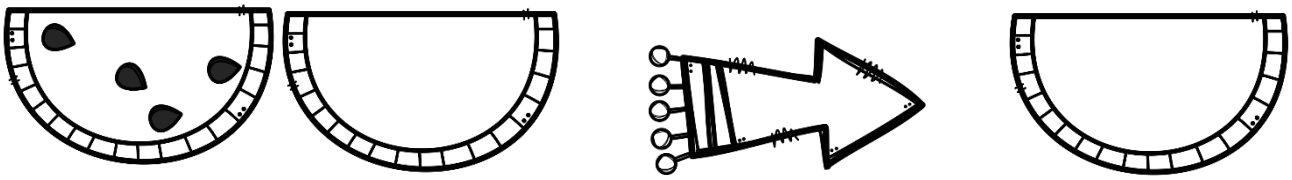

7

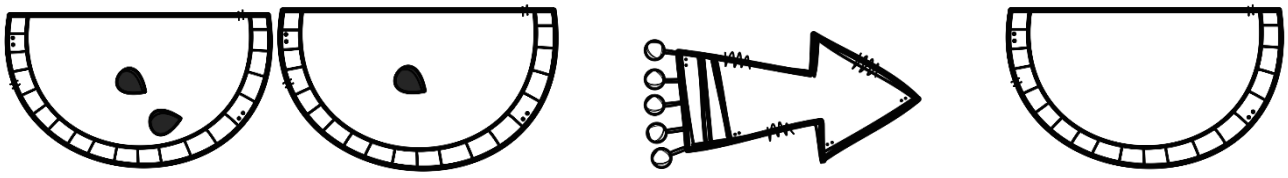

7

Actividades de Infantil y Primaria

Nombre: _____

Fecha: _____

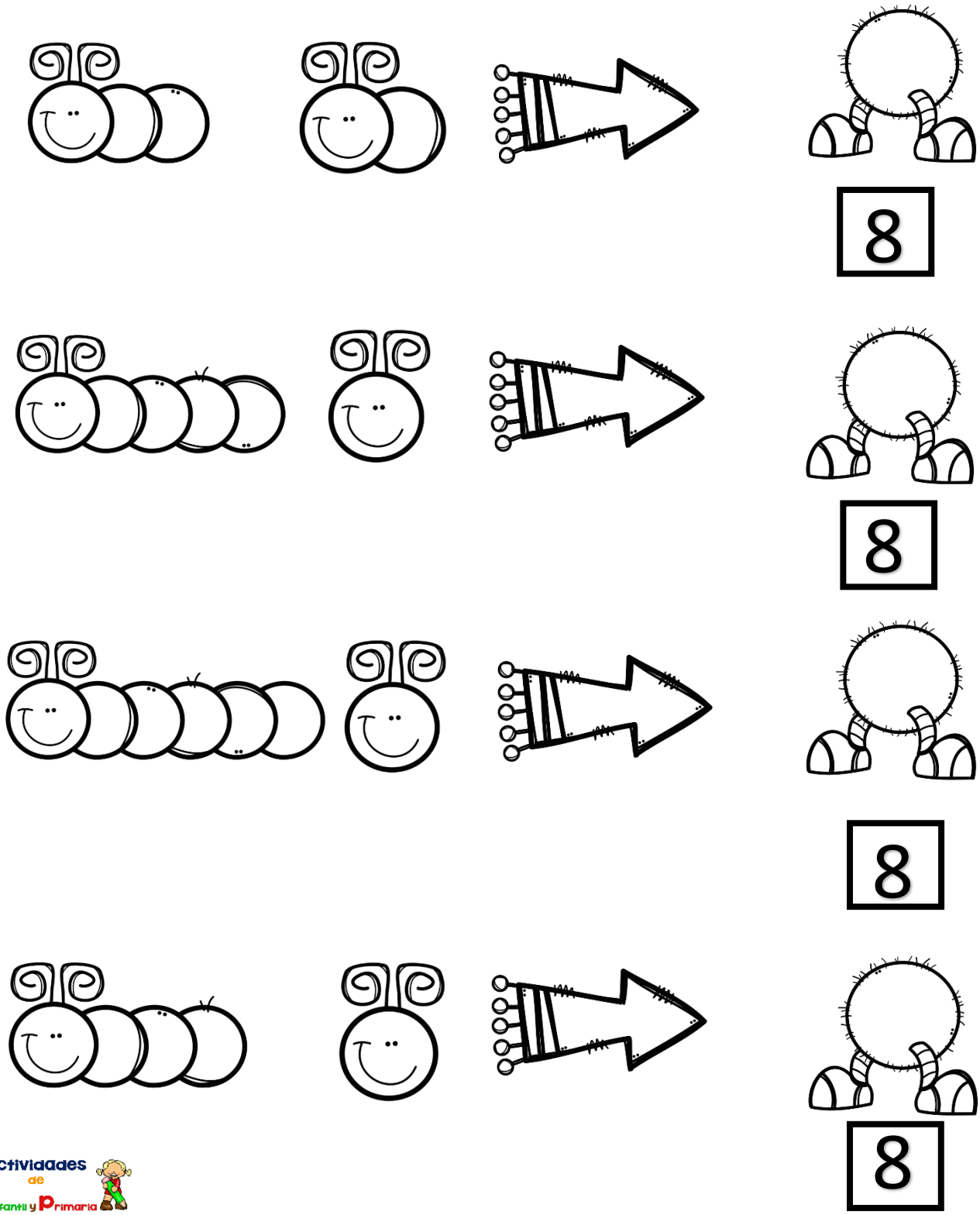

Cuenta y escribe el número que falta para obtener 8

Actividades de Infantil y Primaria

Nombre: _____

Fecha: _____

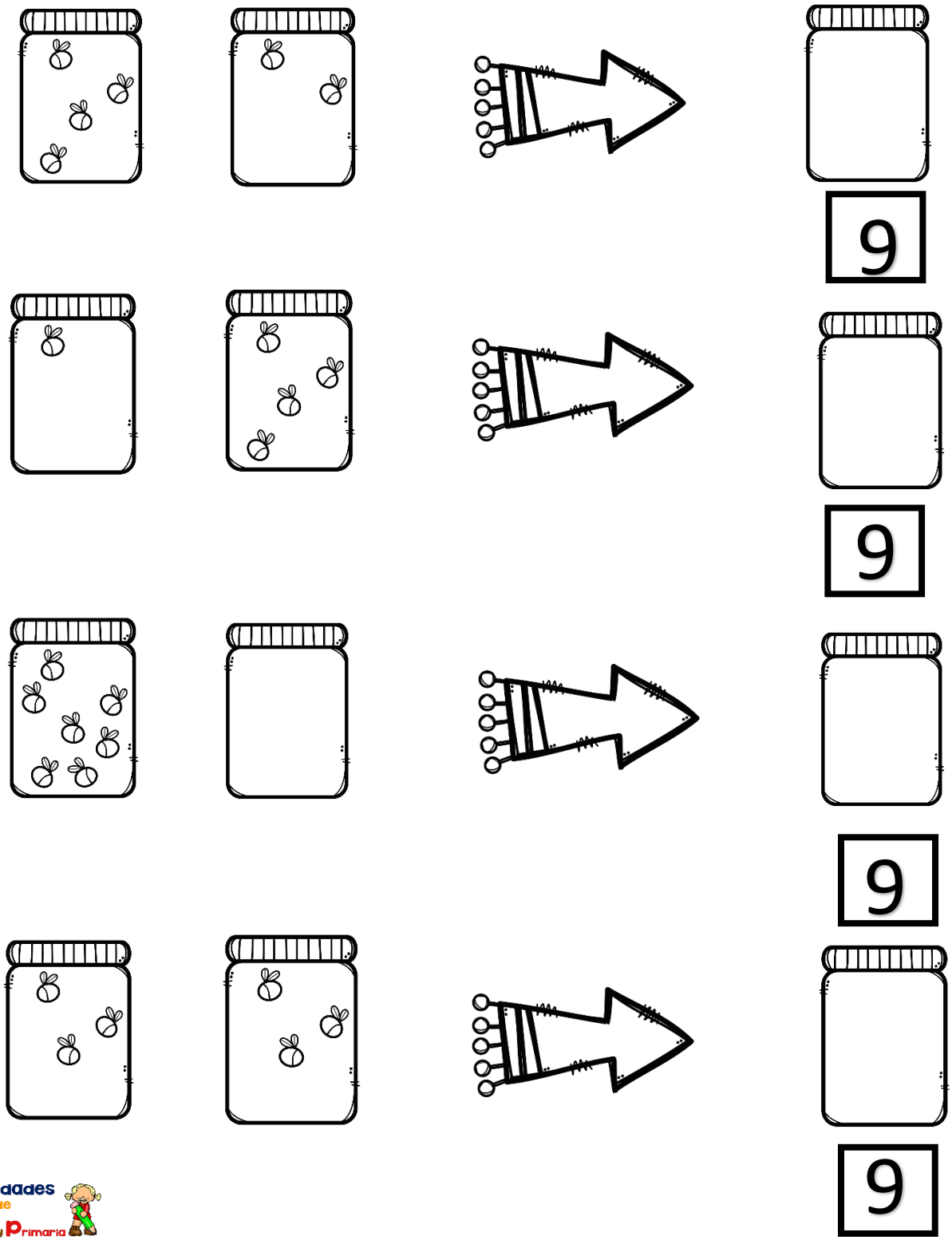

Cuenta y escribe el número que falta para obtener 9

Actividades de Infantil y Primaria

Nombre: _____

Fecha: _____

Cuenta y escribe el número que falta para obtener 10

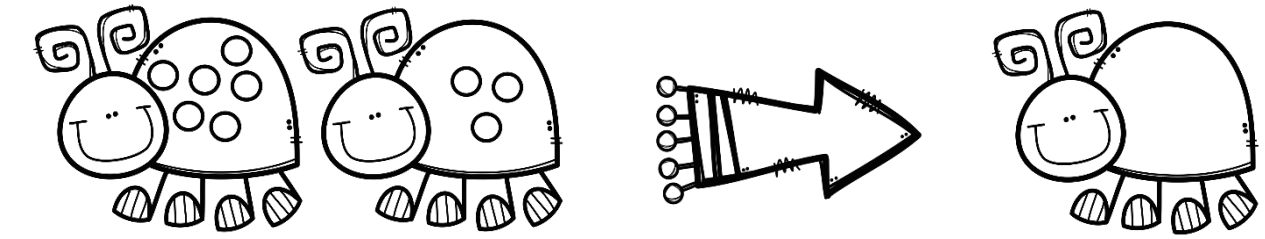

10

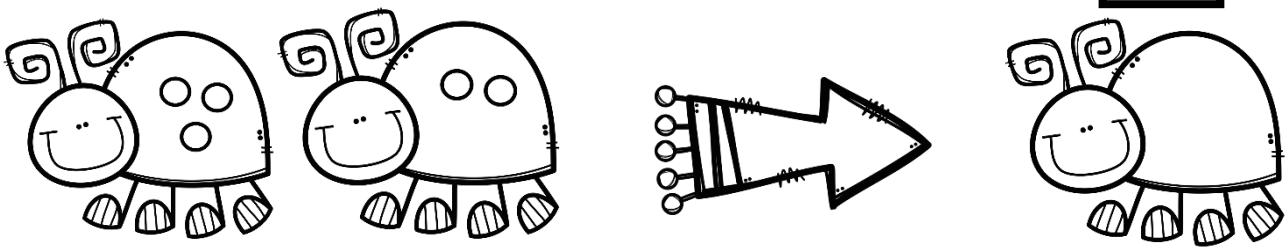

10

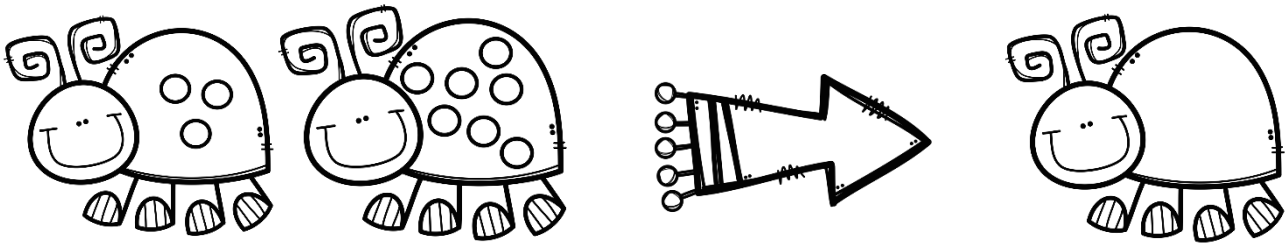

10

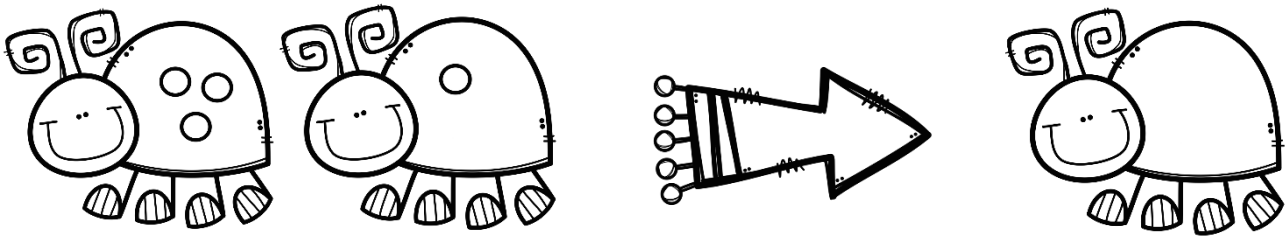

10

Actividades de Infantil y Primaria