Aprendemos a contar

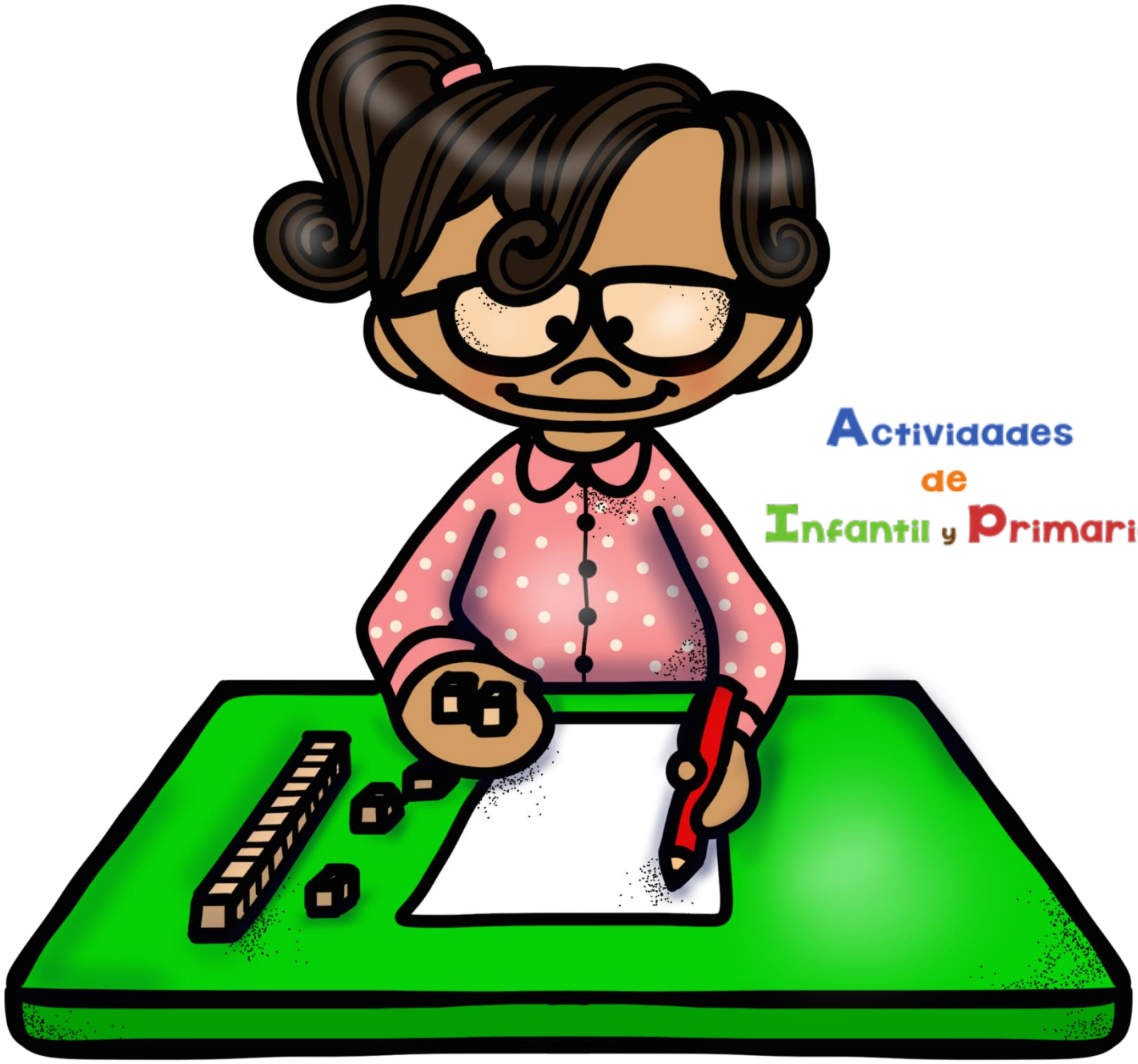

Actividades de Infantil y Primaria

http://www.actividadesdeinfantilyprimaria.com

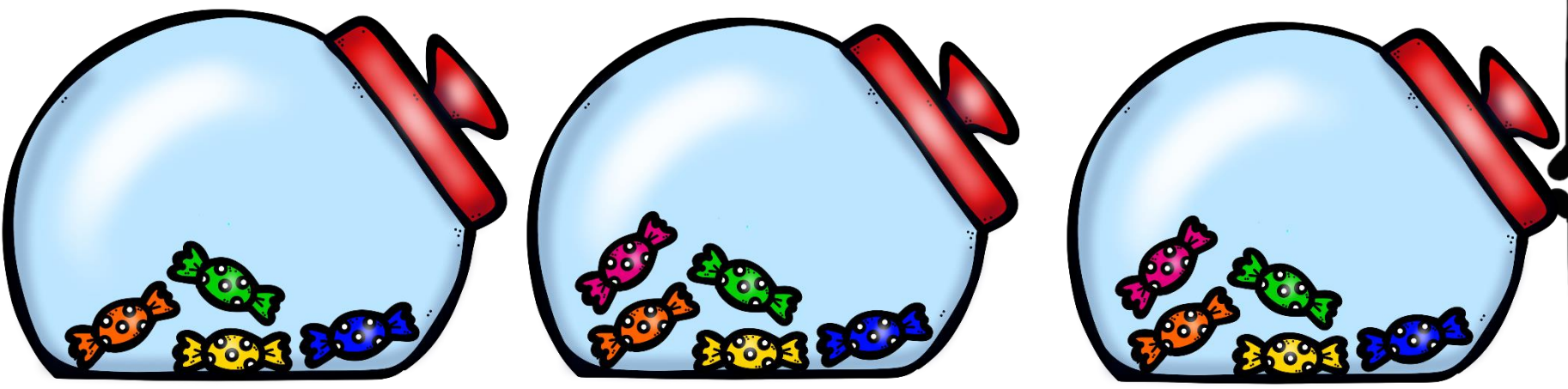

Nombre : _____ Fecha: _____

Actividades de Infantil y Primaria

Completa las series.

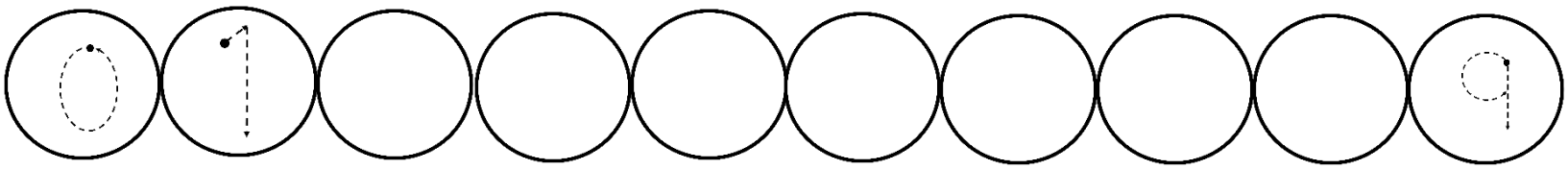

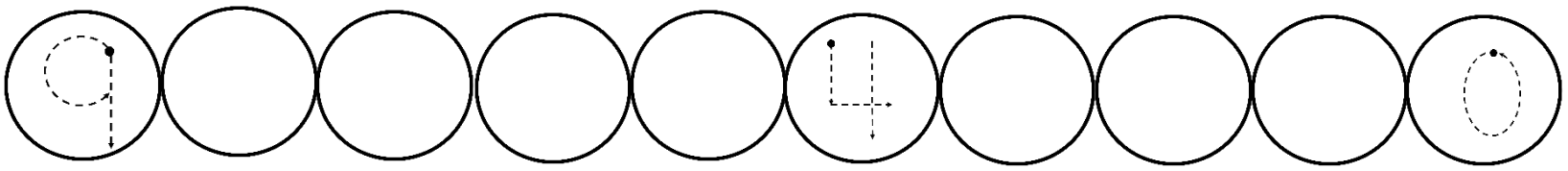

Cuenta y relaciona.

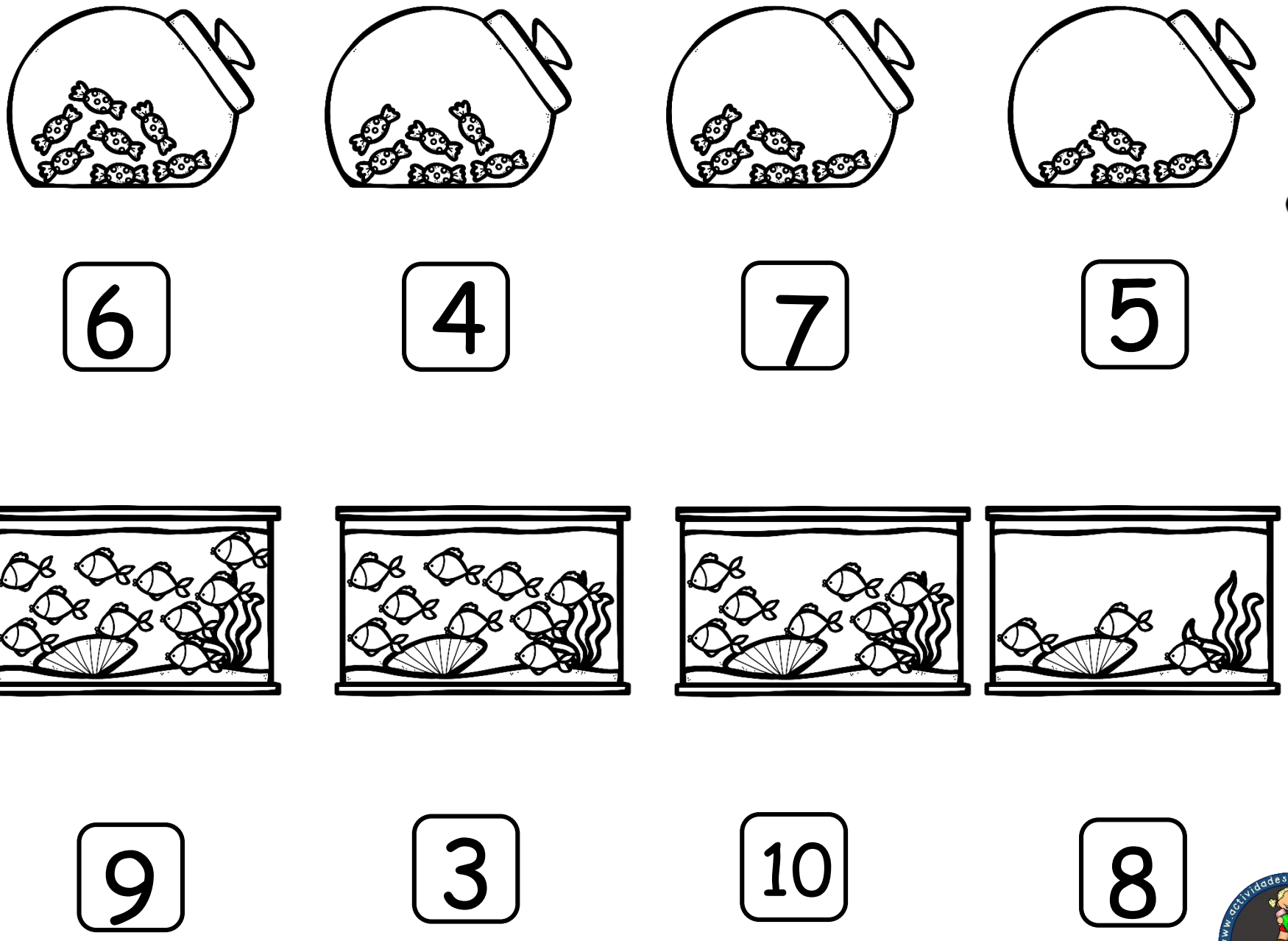

http://www.actividadesdeinfantilyprimaria.com
Actividades de Infantil y Primaria
@mplmerche

Nombre : _____ Fecha: _____

Actividades de Infantil y Primaria

Colorea y completa las sumas.

$3 + 2 = \square$

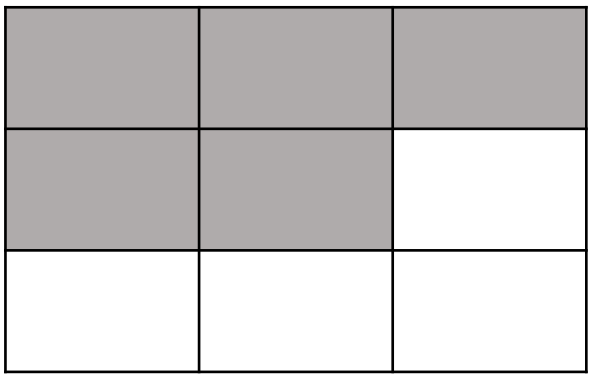

$7 + 2 = \square$

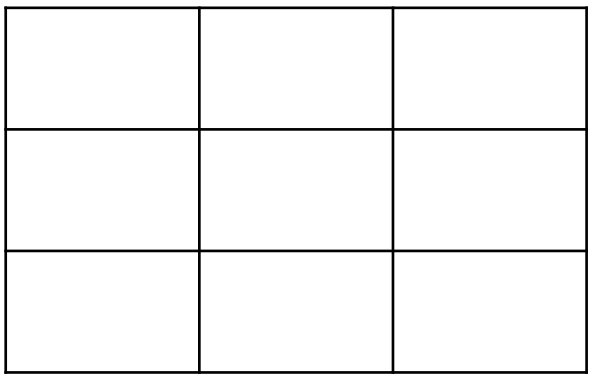

$4 + 3 = \square$

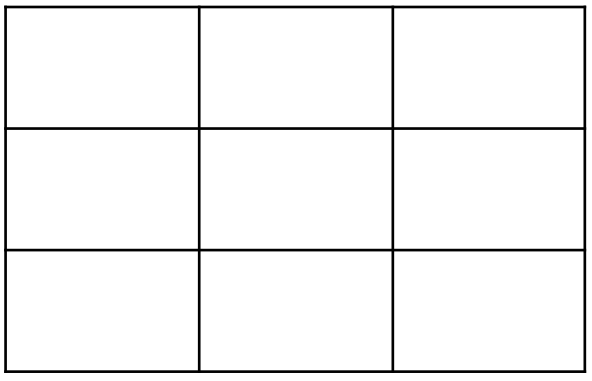

$5 + 1 = \square$

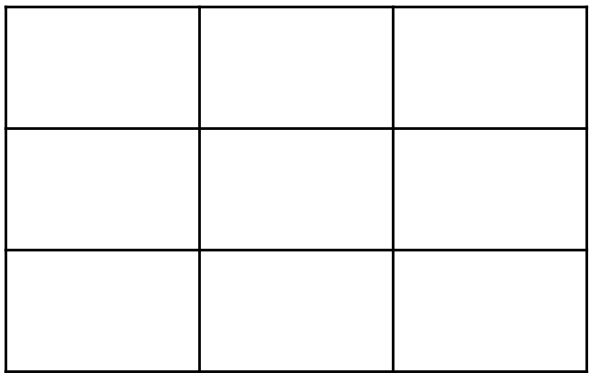

$6 + 2 = \square$

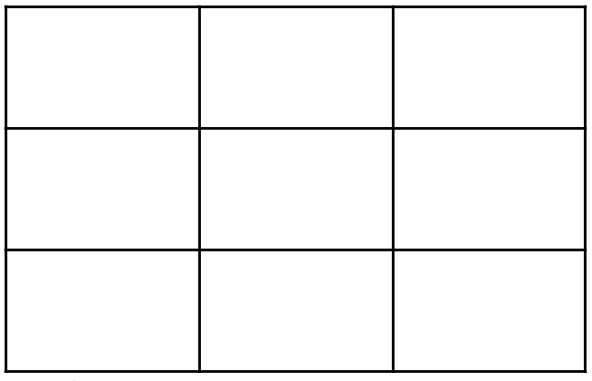

$3 + 3 = \square$

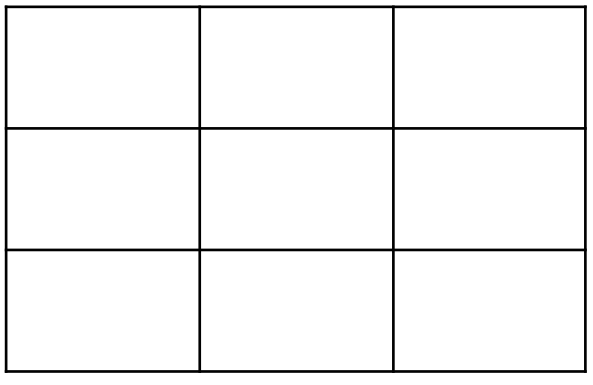

Actividades de Infantil y Primaria

http://www.actividadesdeinfantilyprimaria.com
Actividades de Infantil y Primaria
@mplmerche

Nombre :_____ Fecha:_____

Cuenta de dos en dos y completa las series.

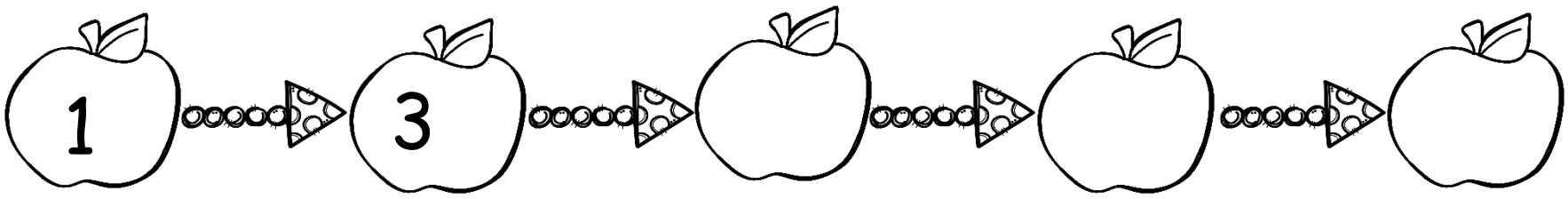

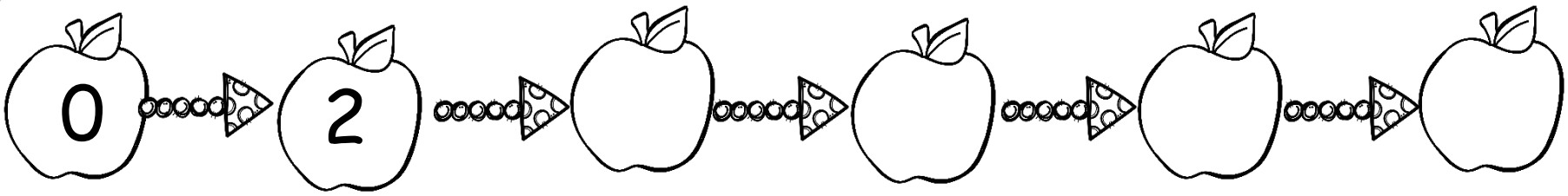

Cuenta y ordena de menor a mayor.

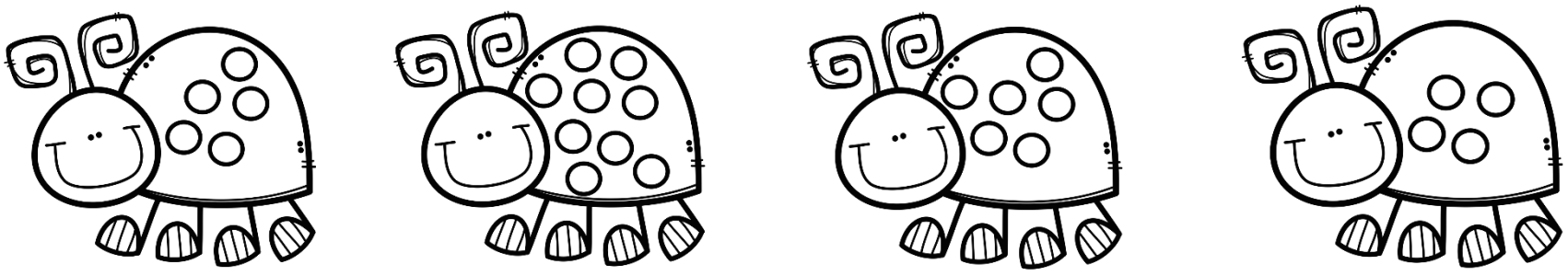

Cuenta y ordena de mayor a menor

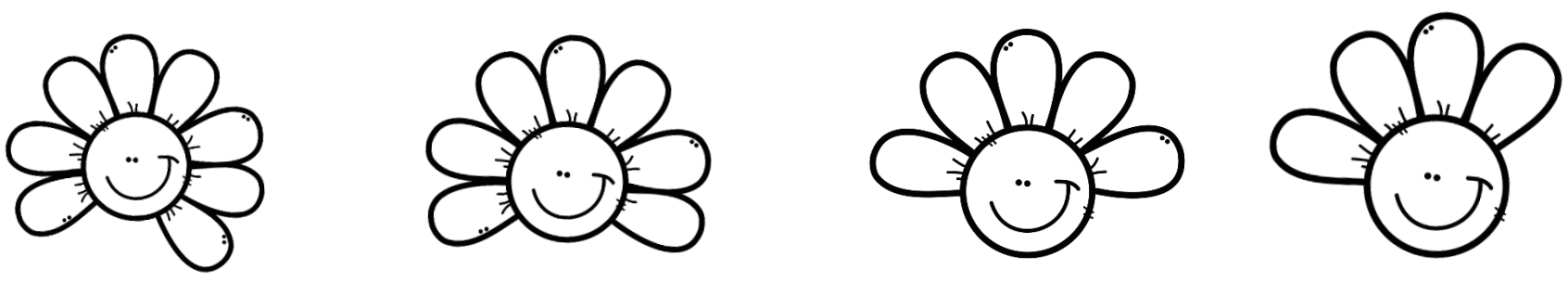

Nombre : _____ Fecha: _____

Cuenta y calcula

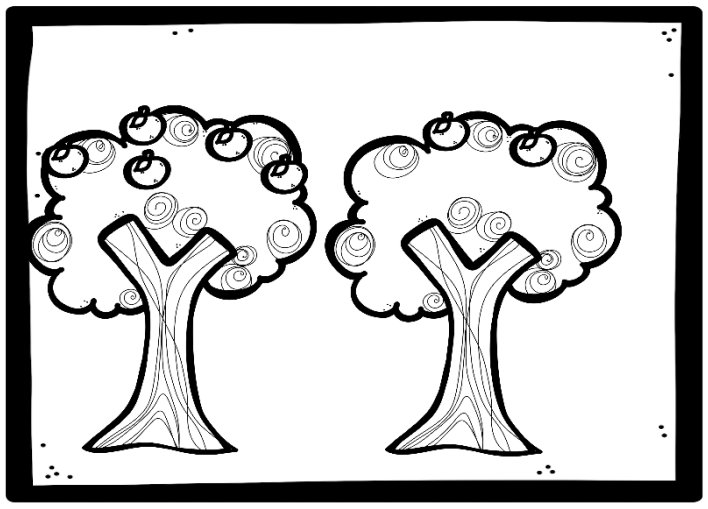

5 + ☐ = ☐

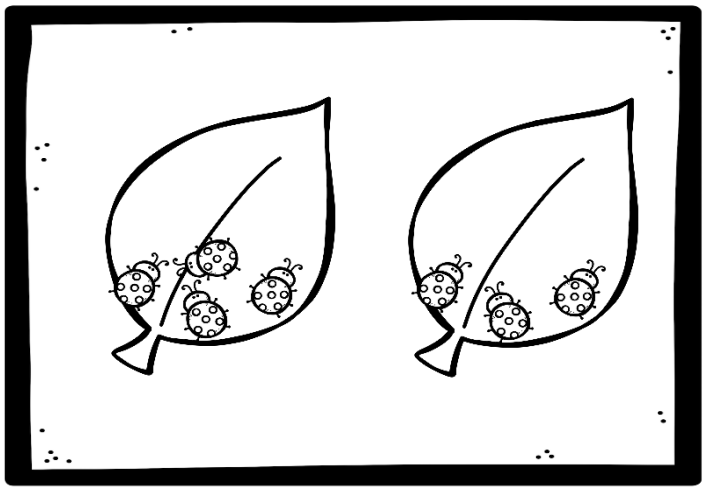

4 + ☐ = ☐

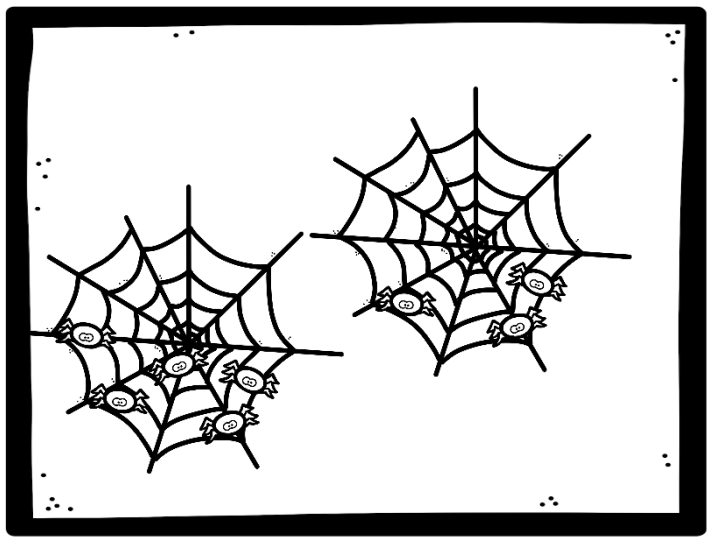

5 − ☐ = ☐

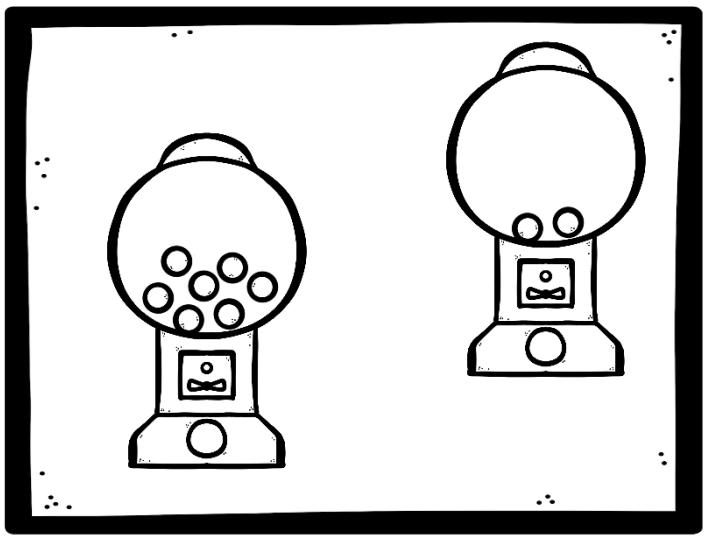

7 − ☐ = ☐

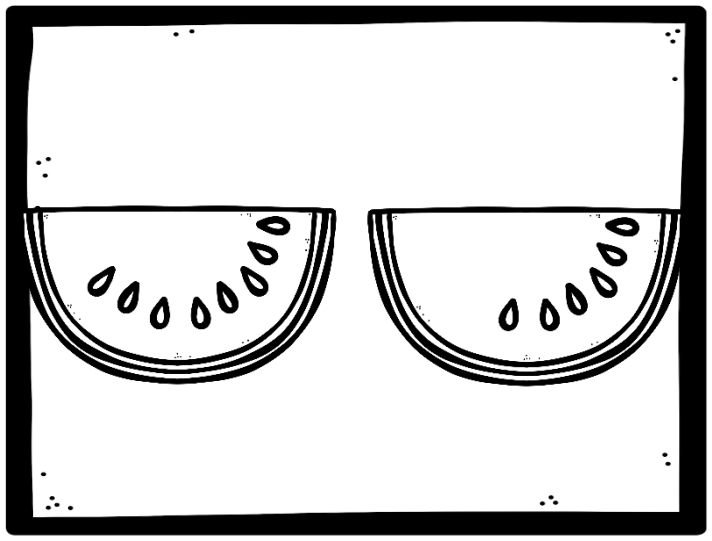

8 − ☐ = ☐

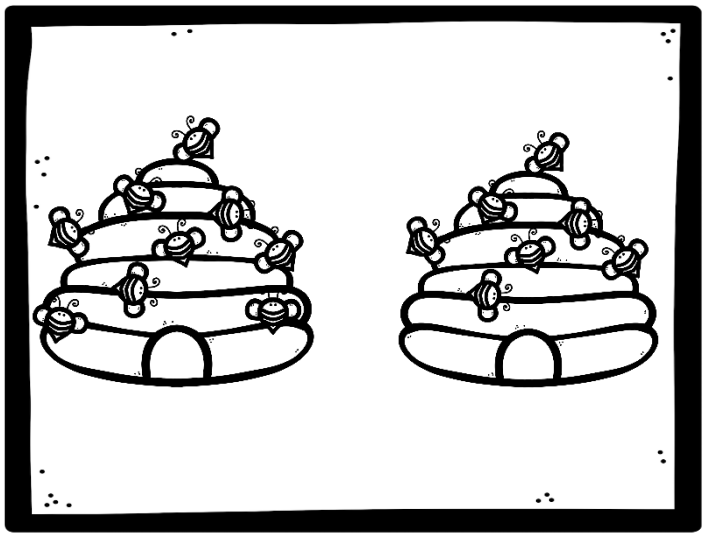

9 − ☐ = ☐

Nombre : _____ Fecha: _____

Marca con una cruz la respuesta correcta

4 + 3	9 + 1	7 + 2
7 2 6	8 5 10	9 4 6
5 + 3	2 + 2	5 + 4
2 5 8	4 3 1	8 7 9
2 + 2	1 + 1	2 + 1
3 4 7	2 4 3	3 8 6
6 + 5	8 + 7	7 + 6
11 14 10	15 12 9	13 8 15

http://www.actividadesdeinfantilyprimaria.com
Actividades de Infantil y Primaria
@mplmerche
Actividades de Infantil y Primaria

Nombre : _____ Fecha: _____

Marca con una cruz la respuesta correcta

4 - 2	8 - 1	7 - 2
7 2 6	8 7 10	9 4 5
5 - 3	2 - 2	7 - 4
2 5 8	0 3 1	8 3 9
9 - 2	6 - 3	8 - 2
3 4 7	2 4 3	3 8 6
4 - 2	8 - 5	3 - 2
3 2 5	9 7 3	1 4 3

http://www.actividadesdeinfantilyprimaria.com
Actividades de Infantil y Primaria
@mplmerche
Actividades de Infantil y Primaria